Lesson 1 – Complementary and Supplementary Angles

Essential Questions:

Term	Definition
	Two angles $\angle AOC$ and $\angle COB$, with a common side $\overrightarrow{OC}$, are _____ *angles* if C is in the interior of $\angle AOB$.
	When two lines intersect, any two non-adjacent angles formed by those lines are called _____ *angles,* or _____ _____ *angles*.
	Two lines are _____ if they intersect in one point, and any of the angles formed by the intersection of the lines is $90°$. Two segments or rays are _____ if the lines containing them are lines.

Complete the missing information in the table below. In the 'Statement' column, use the illustration to write an equation that demonstrates the angle relationship; use all forms of angle notation in your equations.

Angle Relationship	Abbreviation	Statement	Illustration
Adjacent Angles		The measurements of adjacent angles add.	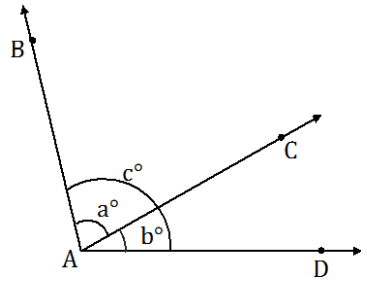
Vertical Angles		Vertical angles have equal measures.	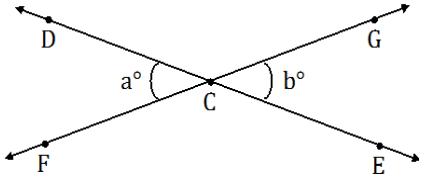

Angles on a Line		If the vertex of a ray lies on a line but the ray is not contained in that line, then the sum of measurements of the two angles formed is $180°$.	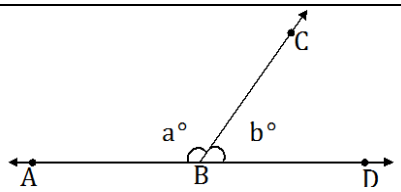
Angles at a Point		Suppose three or more rays with the same vertex separate the plane into angles with disjointed interiors. Then the sum of all the measurements of the angles is $360°$.	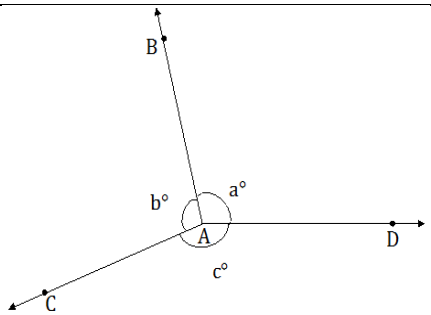

Angle Relationship	Definition	Diagram
Complementary Angles		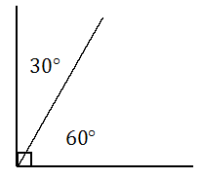 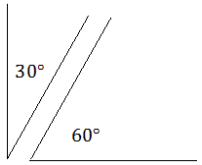
Supplementary Angles		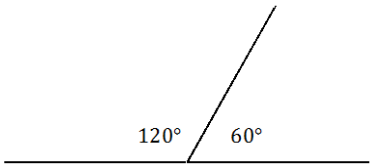 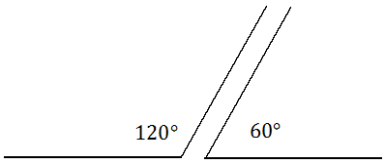

Exercise 1

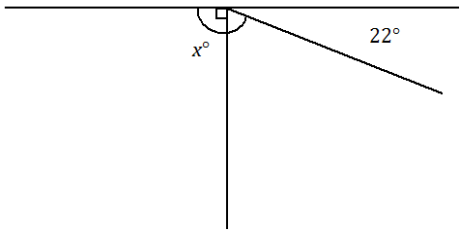

In a complete sentence, describe the relevant angle relationships in the diagram. Write an equation for the angle relationship shown in the figure and solve for x. Confirm your answers by measuring the angle with a protractor.

Example 1

The measures of two supplementary angles are in the ratio of $2:3$. Find the two angles.

Exercises 2–4

2. In a pair of complementary angles, the measurement of the larger angle is three times that of the smaller angle. Find the measurements of the two angles.

3. The measure of a supplement of an angle is $6°$ more than twice the measure of the angle. Find the two angles.

4. The measure of a complement of an angle is $32°$ more than three times the angle. Find the two angles.

Example 2

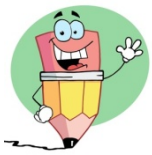

Two lines meet at a point that is also the vertex of an angle. Set up and solve an appropriate equation for x and y.	

Lesson 1 - Independent Practice

1.

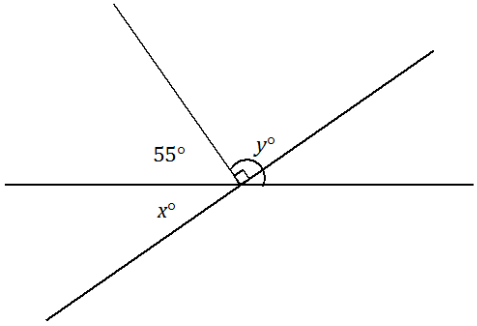

Two lines meet at the common vertex of two rays. Set up and solve the appropriate equations to determine x and y.

2.

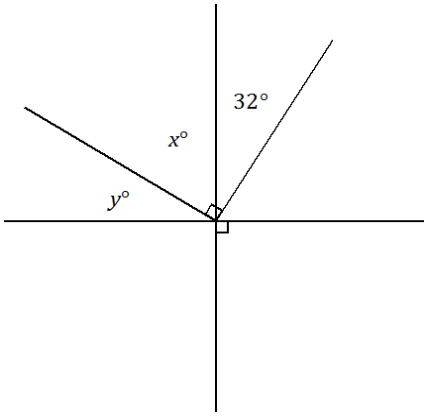

Two lines meet at the common vertex of two rays. Set up and solve the appropriate equations to determine x and y.

3.

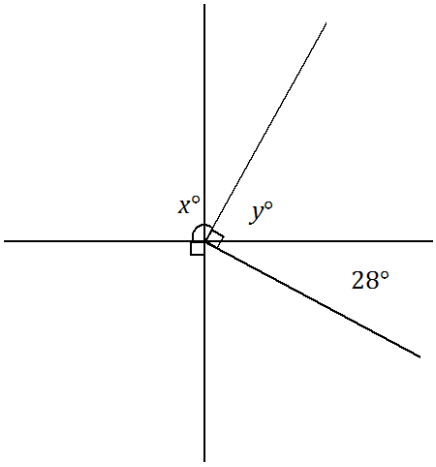

Two lines meet at the common vertex of two rays. Set up and solve an appropriate equation for x and y.

4.

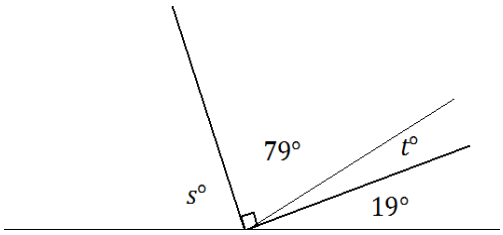

Set up and solve the appropriate equations for s and t.

5.

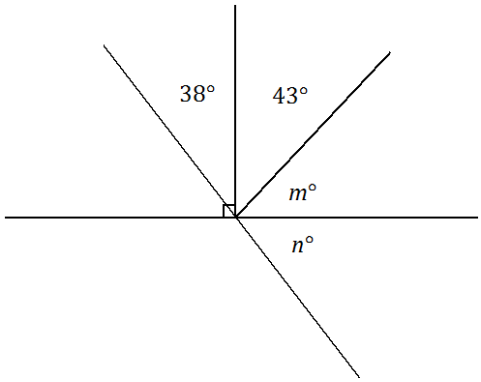

Two lines meet at the common vertex of two rays. Set up and solve the appropriate equations for m and n.

6. The supplement of the measurement of an angle is $16°$ less than three times the angle. Find the angle and its supplement.

7. The measurement of the complement of an angle exceeds the measure of the angle by 25%. Find the angle and its complement.

8. The ratio of the measurement of an angle to its complement is $1:2$. Find the angle and its complement.

9. The ratio of the measurement of an angle to its supplement is $3:5$. Find the angle and its supplement.

10. Let x represent the measurement of an acute angle in degrees. The ratio of the complement of x to the supplement of x is $2:5$. Guess and check to determine the value of x. Explain why your answer is correct.

Lesson 2 – Solving for Unknown Angles Using Equations

Essential Questions:

Classwork

Opening Exercise

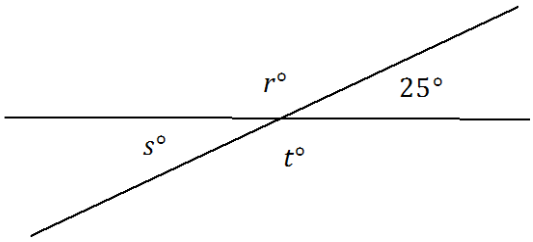

Two lines meet at a point. In a complete sentence, describe the relevant angle relationships in the diagram. Find the values of r, s, and t.

Example 1

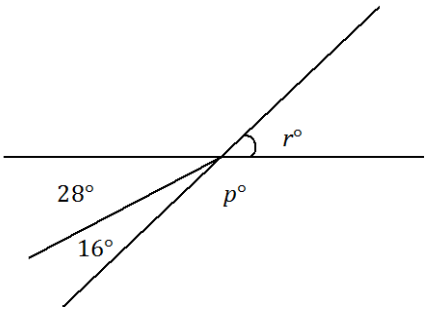

Two lines meet at the vertex of a ray. In a complete sentence, describe the relevant angle relationships in the diagram. Set up and solve an equation to find the value of p and r.

Exercise 1

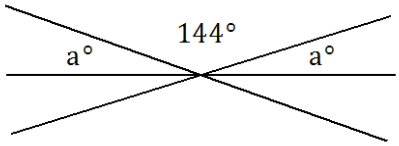

Three lines meet at a point. In a complete sentence, describe the relevant angle relationship in the diagram. Set up and solve an equation to find the value of a.

Example 2

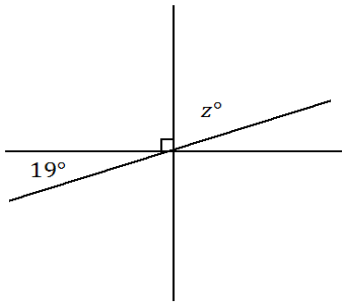

Three lines meet at a point. In a complete sentence, describe the relevant angle relationships in the diagram. Set up and solve an equation to find the value of z.

Exercise 2

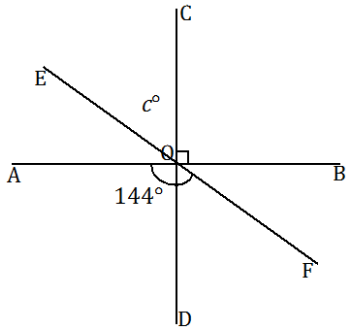

Three lines meet at a point; $\angle AOF = 144°$. In a complete sentence, describe the relevant angle relationships in the diagram. Set up and solve an equation to determine the value of c.

Example 3

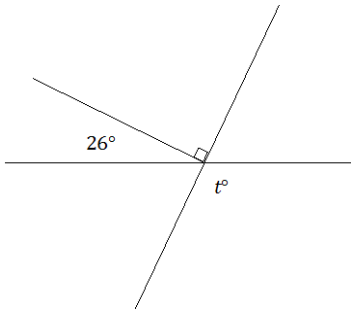

Two lines meet at the vertex of a ray. The ray is perpendicular to one of the lines as shown. In a complete sentence, describe the relevant angle relationships in the diagram. Set up and solve an equation to find the value of t.

Exercise 3

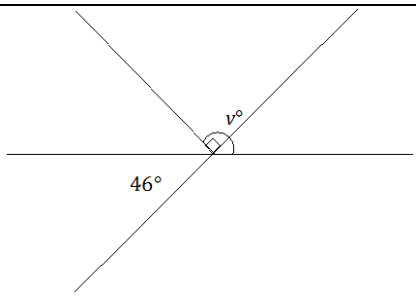

Two lines meet at the vertex of a ray. The ray is perpendicular to one of the lines as shown. In a complete sentence, describe the relevant angle relationships in the diagram. You may add labels to the diagram to help with your description of the angle relationship. Set up and solve an equation to find the value of v.

Example 4

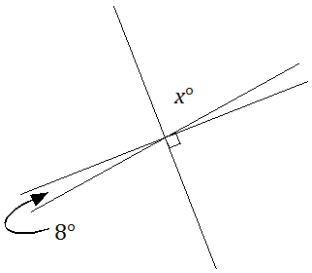

Three lines meet at a point. In a complete sentence, describe the relevant angle relationships in the diagram. Set up and solve an equation to find the value of x. Is your answer reasonable?

Exercise 4 – 5

4. Two lines meet at the common vertex of two rays. In a complete sentence, describe the relevant angle relationships in the diagram. Set up and solve an equation to find the value of x. Find the measurements of $\angle AOB$ and $\angle BOC$.	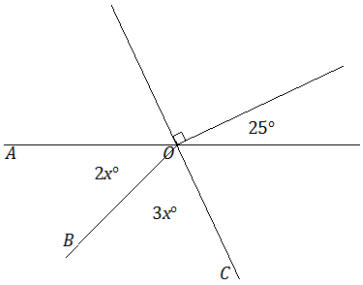
5a. In a complete sentence, describe the relevant angle relationships in the diagram. Set up and solve an equation to find the value of x. Find the measurements of $\angle AOB$ and $\angle BOC$.	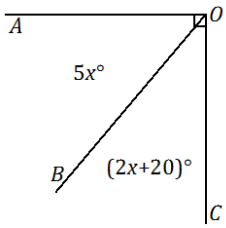
5b. Katrina was solving the problem above and wrote the equation $7x + 20 = 90$. Then she rewrote this as $7x + 20 = 70 + 20$. Why did she rewrite the equation in this way? How does this help her to find the value of x?	

Summary

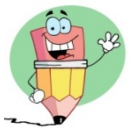

Lesson 2 - Independent Practice

1.

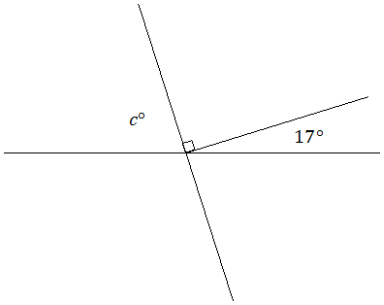

Two lines meet at the vertex of a ray. Set up and solve an equation to find the value of c.

2.

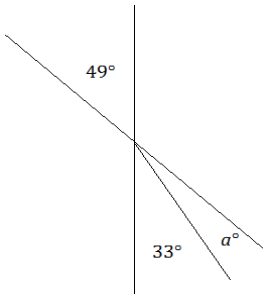

Two lines meet at the vertex of a ray. Set up and solve an equation to find the value of a. Explain why your answer is reasonable.

3.

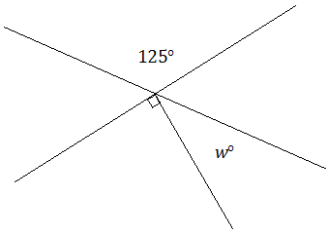

Two lines meet at the vertex of a ray. Set up and solve an equation to find the value of w.

4.

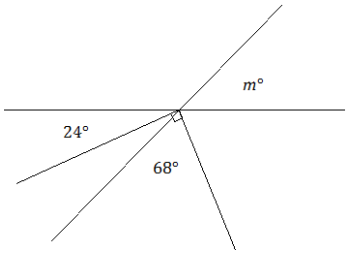

Two lines meet at the common vertex of two rays. Set up and solve an equation to find the value of m.

5.

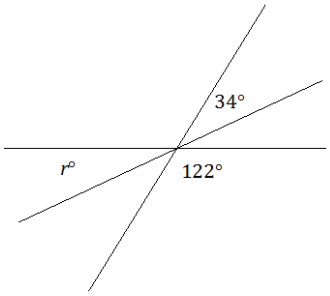

Three lines meet at a point. Set up and solve an equation to find the value of r.

6.

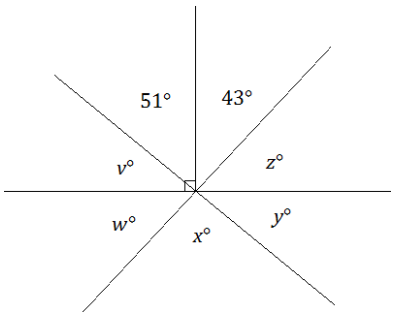

Three lines meet at the vertex of a ray. Set up and solve an equation to find the value of each variable in the diagram.

7.

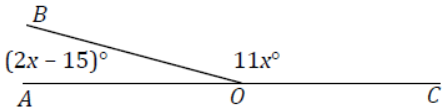

Set up and solve an equation to find the value of x. Find the measurement of $\angle AOB$ and of $\angle BOC$.

8.

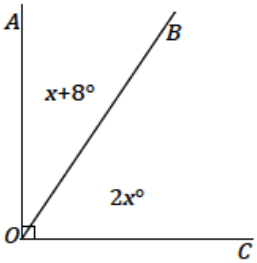

Set up and solve an equation to find the value of x. Find the measurement of $\angle AOB$ and of $\angle BOC$.

9.

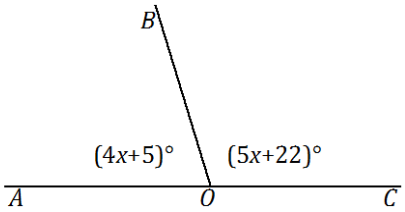

Set up and solve an equation to find the value of x. Find the measurement of $\angle AOB$ and of $\angle BOC$.

10.

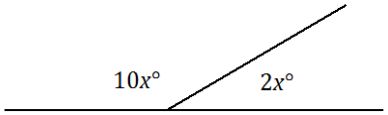

Write a verbal problem that models the following diagram. Then solve for the two angles.

Lesson 3 – Solving for Unknown Angles Using Equations

Essential Questions:

Classwork

Opening Exercise

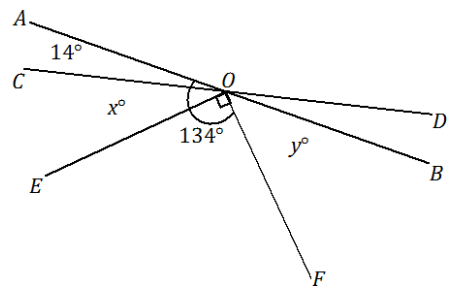

Two lines meet at the common vertex of two rays; the measurement of $\angle COF = 134°$. Set up and solve an equation to find the value of x and y.

Example 1

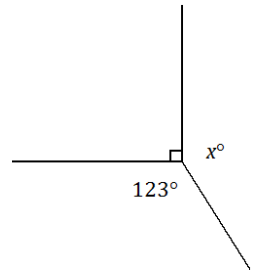

Set up and solve an equation to find the value of x.

Exercise 1

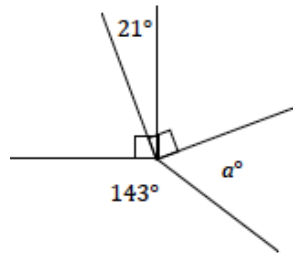

Five rays meet at a common vertex. In a complete sentence, describe the relevant angle relationships in the diagram. Set up and solve an equation to find the value of a.

Example 2

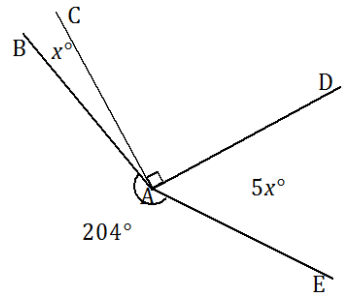

Four rays meet at a common vertex. In a complete sentence, describe the relevant angle relationships in the diagram. Set up and solve an equation to find the value of x. Find the measurements of angles $\angle BAC$ and $\angle DAE$.

Exercise 2

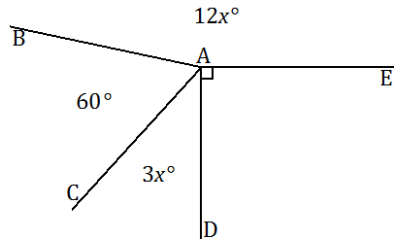

Four rays meet at a common vertex. In a complete sentence, describe the relevant angle relationships in the diagram. Set up and solve an equation to find the value of x. Find the measurement of $\angle CAD$.

Example 3

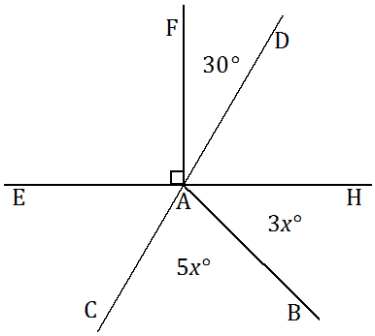

Two lines meet at the common vertex of two rays. In a complete sentence, describe the relevant angle relationships in the diagram. Set up and solve an equation to find the value of x. Find the measurements of angles $\angle BAC$ and $\angle BAH$.

Exercise 3

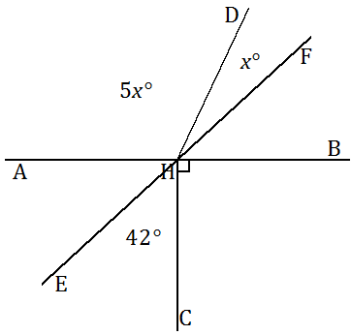

Two lines meet at the common vertex of two rays. In a complete sentence, describe the relevant angle relationships in the diagram. Set up and solve an equation to find the value of x. Find the measurements of angles $\angle DHF$ and $\angle AHD$.

Example 4

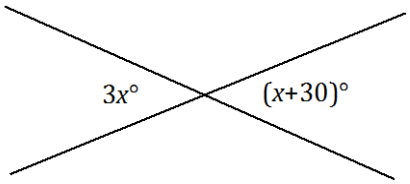

Two lines meet at a point. Set up and solve an equation to find the value of x. Find the measurement of one of the vertical angles.

Exercise 4

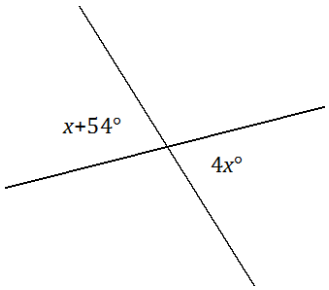

Set up and solve an equation to find the value of x. Find the measurement of one of the vertical angles.

Summary

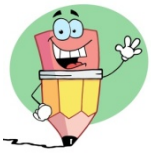

Lesson 3 - Independent Practice

1.

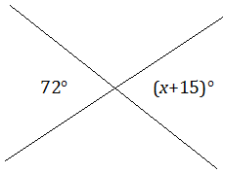

Two lines meet at a point. Set up and solve an equation to find the value of x.

2.

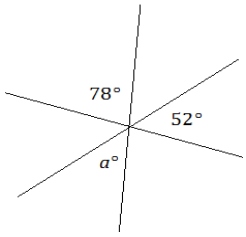

Three lines meet at a point. Set up and solve an equation to find the value of a. Is your answer reasonable? Explain how you know.

3.

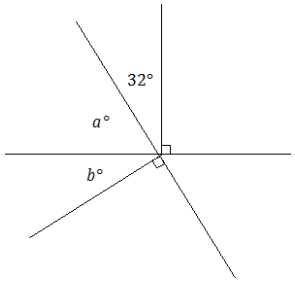

Two lines meet at the common vertex of two rays. Set up and solve an equation to find the values of a and b.

4.

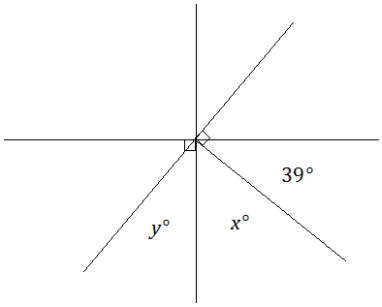

Two lines meet at the common vertex of two rays. Set up and solve an equation to find the values of x and y.

5.

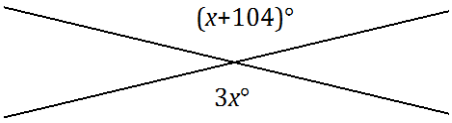

Two lines meet a point. Find the measurement of a vertical angle. Is your answer reasonable? Explain how you know.

6.

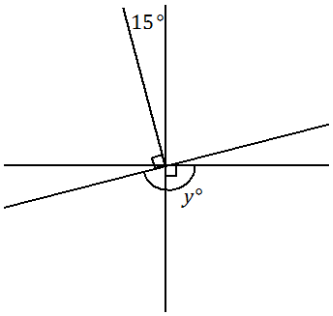

Three lines meet at the vertex of a ray. Set up and solve an equation to find the value of y.

7. Three angles are at a point. The second angle is $20°$ more than the first, and the third angle is $20°$ more than the second angle.
   a. Find the measurement of all three angles.

   b. Compare the expressions you used for the three angles and their combined expression. Explain how they are equal and how they reveal different information about this situation.

8. Four adjacent angles are on a line. The measurements of the four angles are four consecutive even numbers. Determine the measurements of all four angles.

9. Three angles are at a point. The ratio of the measurement of the second angle to the measurement of the first angle is $4:3$. The ratio of the measurement of the third angle to the measurement of the second angle is $5:4$. Determine the measurements of all three angles.

10.

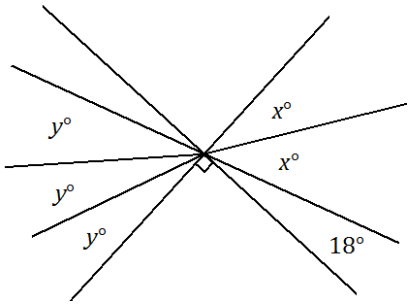

Solve for x and y in the following diagram.

Lesson 4 – Solving for Unknown Angles Using Equations

Essential Questions:

Classwork

Opening Exercise

Four times the measurement of an angle is the complement of the angle. Find the measurement of the angle and its complement.

Example 1

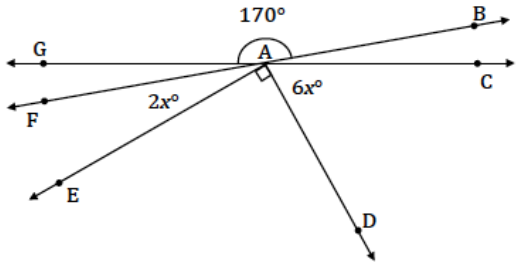

Find the measurement of $\angle FAE$ and $\angle CAD$.

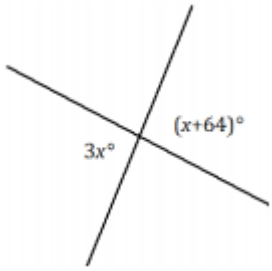

Two lines meet at a point. List the relevant angle relationship in the diagram. Set up and solve an equation to find the value of x. Find the measurement of one of the vertical angles.

Exercise 1

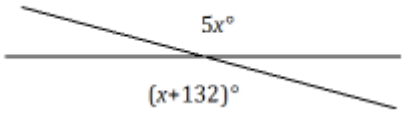

Set up and solve an equation to find the value of x. List the relevant angle relationship in the diagram. Find the measurement of one of the vertical angles.

Example 2

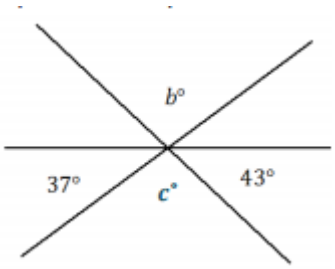

Three lines meet at a point. List the relevant angle relationships in the diagram. Set up and solve an equation to find the value of b.

Exercise 2

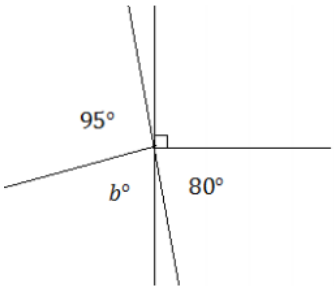

Two lines meet at the common vertex of two rays. List the relevant angle relationships in the diagram. Set up and solve an equation to find the value of b.

Example 3

The measurement of an angle is $\frac{2}{3}$ the measurement of its supplement. Find the measurement of the angle.	

Exercise 3

The measurement of an angle is $\frac{1}{4}$ the measurement of its complement. Find the measurement of the angle.	

Example 4

Three lines meet at the common vertex of a ray. List the relevant angle relationships in the diagram. Set up and solve an equation to find the value of z.	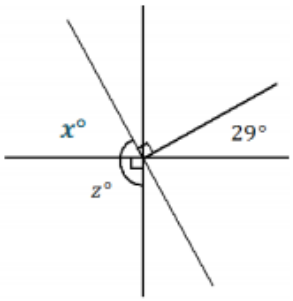

Exercise 4

Two lines meet at the common vertex of two rays. Set up and solve an equation to find the value of x. Find the measurement of $\angle GAF$ and of $\angle BAC$.	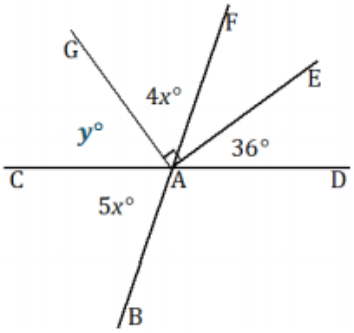

Summary

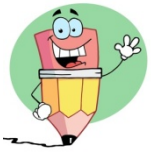

Lesson 4 - Independent Practice

1.

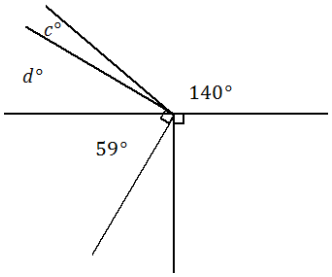

Four rays have a common vertex on a line. Set up and solve an equation to find the value of c.

2.

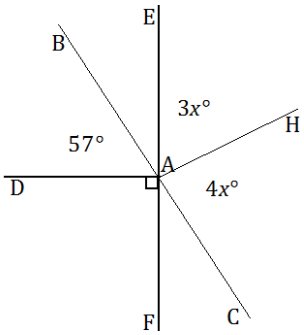

Lines $\overleftrightarrow{BC}$ and $\overleftrightarrow{EF}$ meet at A. Set up and solve an equation to find the value of x. Find the measurements of $\angle EAH$ and $\angle HAC$.

3.

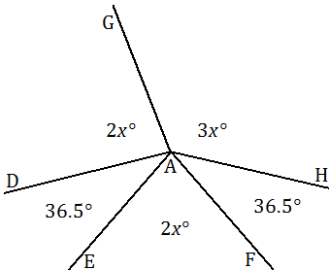

Five rays meet at a point. Set up and solve an equation to find the values of x. Find the measurements of $\angle DAG$ and $\angle GAH$.

4.

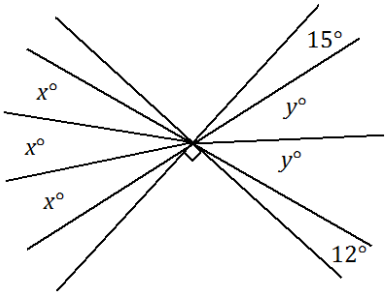

Two perpendicular lines meet at the common vertex of seven rays. Set up and solve an equation to find the values of x and y.

5.

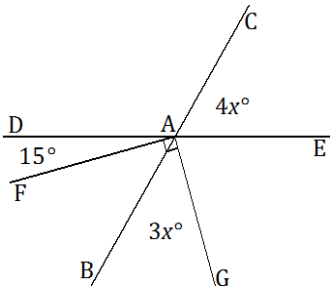

Two lines meet at the common vertex of two perpendicular rays. Set up and solve an equation to find the value of x. Find the measurements of $\angle CAE$ and $\angle BAG$.

6. Five angles are at a point. The measurement of each angle is one of five consecutive, positive whole numbers.
   a. Determine the measurements of all five angles.

   b. Compare the expressions you used for the three angles and their combined expression. Explain how they are equivalent and how they reveal different information about this situation.

7. Let $x°$ be the measurement of an angle. The ratio of the measurement of the complement of the angle to the measurement of the supplement of the angle is $\frac{1}{3}$. Use a tape diagram to find the measurement of this angle.

8.

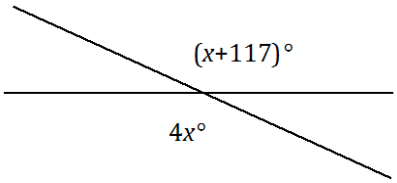

Two lines meet at a point. Set up and solve an equation to find the value of x. Find the measurement of one of the vertical angles.

9. The difference between three times the measurement of the complement of an angle and the measurement of the supplement of that angle is $20°$. What is the measurement of the angle?

Lesson 5 – Identical Triangles

Essential Questions:

Opening

When studying triangles, it is essential to be able to communicate about the parts of a triangle without any confusion. The following terms are used to identify particular angles or sides:

- between
- adjacent to
- opposite to
- included [side/angle]

Exercises 1–7:

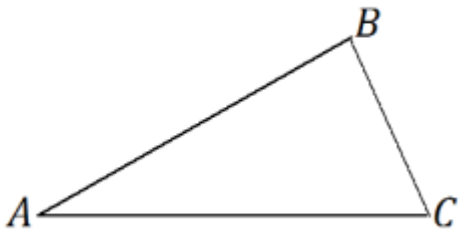

Use the figure ΔABC to fill in the following blanks.

1. <A is _____ sides AB and AC.

2. <B is _____ side AB and to side BC.

3. Side AB is _____ <C.

4. Side _____ is the included side of <B and <C.

5. _____ is opposite to side AC

6. Side AB is between _____ and _____.

7. What is the included angle of AB and BC? _____

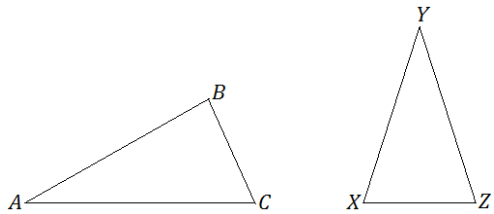

Figure 1

Now that we know what to call the parts within a triangle, we consider how to discuss two triangles. We need to compare the parts of the triangles in a way that is easy to understand. To establish some alignment between the triangles, the vertices of the two triangles are paired up. This is called a correspondence. Specifically, a correspondence between two triangles is a pairing of each vertex of one triangle with one (and only one) vertex of the other triangle. A correspondence provides a systematic way to compare parts of two triangles.

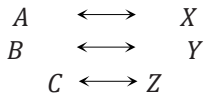

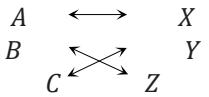

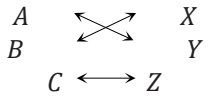

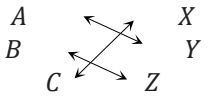

In Figure 1, we can choose to assign a correspondence so that A matches to X, B matches to Y, and C matches to Z. We notate this correspondence with double-arrows: $A \leftrightarrow X$, $B \leftrightarrow Y$, and $C \leftrightarrow Z$. This is just one of six possible correspondences between the two triangles. Four of the six correspondences are listed below; find the remaining two correspondences.

A simpler way to indicate the triangle correspondences is to let the order of the vertices define the correspondence; i.e., the first corresponds to the first, the second to the second, and the third to the third. The correspondences above can be written in this manner. Write the remaining two correspondences in this way.

$\triangle ABC \leftrightarrow \triangle XYZ$ $\quad$ $\triangle ABC \leftrightarrow \triangle XZY$

$\triangle ABC \leftrightarrow \triangle YXZ$ $\quad$ $\triangle ABC \leftrightarrow \triangle YZX$

With a correspondence in place, comparisons can be made about corresponding sides and corresponding angles. The following are corresponding vertices, angles, and sides for the triangle correspondence $\triangle ABC \leftrightarrow \triangle YXZ$. Complete the missing correspondences:

Vertices:	$A \leftrightarrow Y$	$B \leftrightarrow$	$C \leftrightarrow$
Angles:	$\angle A \leftrightarrow \angle Y$	$\angle B \leftrightarrow$	$\angle C \leftrightarrow$
Sides:	$AB \leftrightarrow YX$	$BC \leftrightarrow$	$CA \leftrightarrow$

Example 1

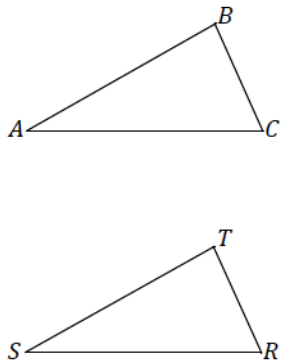

Triangle Correspondence	$\triangle ABC \leftrightarrow \triangle STR$
Correspondence of Vertices	
Correspondence of Angles	
Correspondence of Sides	

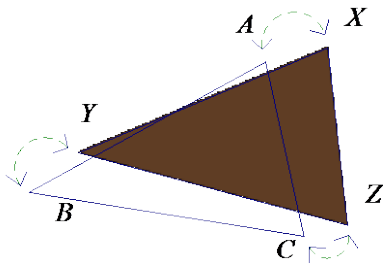

Figure

Examine Figure 2. By simply looking, it is impossible to tell the two triangles apart unless they are labeled. They look exactly the same (just as identical twins look the same). One triangle could be picked up and placed on top of the other.

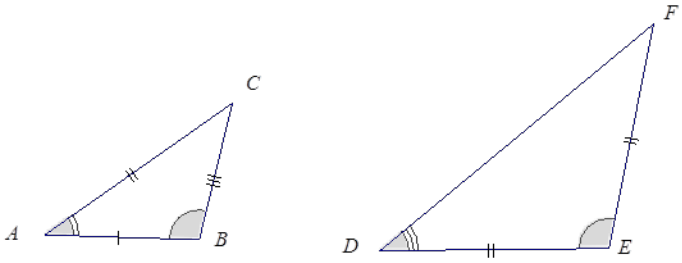

Two triangles are identical if there is a triangle correspondence so that corresponding sides and angles of each triangle is equal in measurement. In Figure 2, there is a correspondence that will match up equal sides and equal angles, $\triangle ABC \leftrightarrow \triangle XYZ$; we can conclude that $\triangle ABC$ is identical to $\triangle XYZ$. This is not to say that we cannot find a correspondence in Figure 2 so that unequal sides and unequal angles are matched up, but there certainly is one correspondence that will match up angles with equal measurements and sides of equal lengths, making the triangles identical.

In discussing identical triangles, it is useful to have a way to indicate those sides and angles that are equal. We mark sides with tick marks and angles with arcs if we want to draw attention to them. If two angles or two sides have the same number of marks, it means they are equal.

In this figure, $AC = DE = EF$, and $\angle B = \angle E$.

Example 2

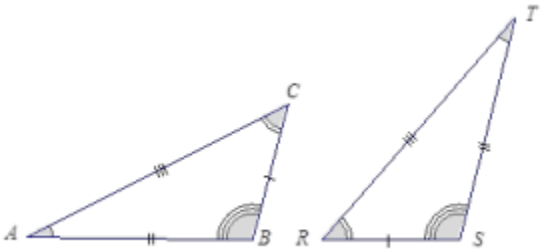

Two identical triangles are shown below. Give a triangle correspondence that matches equal sides and equal angles.

Exercise 8

Sketch two triangles that have a correspondence. Describe the correspondence in symbols or words. Have a partner check your work.	

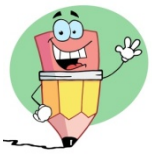

Summary

Lesson 5 - Independent Practice

Given the following triangle correspondences, use double arrows to show the correspondence between vertices, angles, and sides.

1.

Triangle Correspondence	$\triangle ABC \leftrightarrow \triangle RTS$
Correspondence of Vertices	
Correspondence of Angles	
Correspondence of Sides	

2.

Triangle Correspondence	$\triangle ABC \leftrightarrow \triangle FGE$
Correspondence of Vertices	
Correspondence of Angles	
Correspondence of Sides	

3.

Triangle Correspondence	$\triangle QRP \leftrightarrow \triangle WYX$
Correspondence of Vertices	
Correspondence of Angles	
Correspondence of Sides	

Directions for Problems 4-6: Name the angle pairs and side pairs to find a triangle correspondence that matches sides of equal length and angles of equal angles measurements

4.

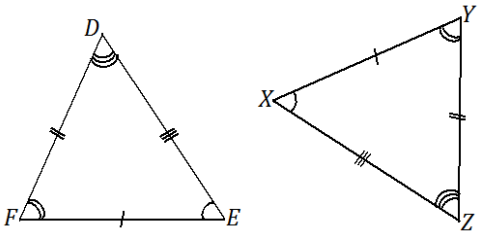

5.

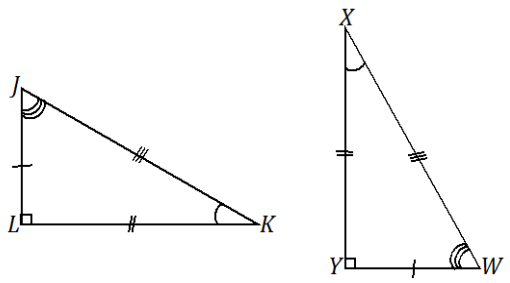

6.

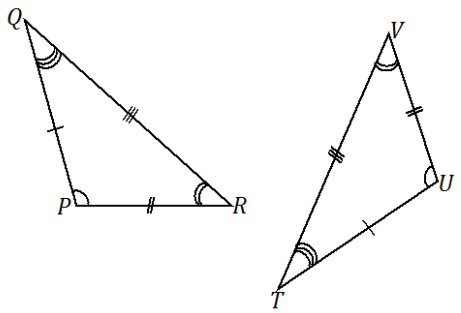

7.

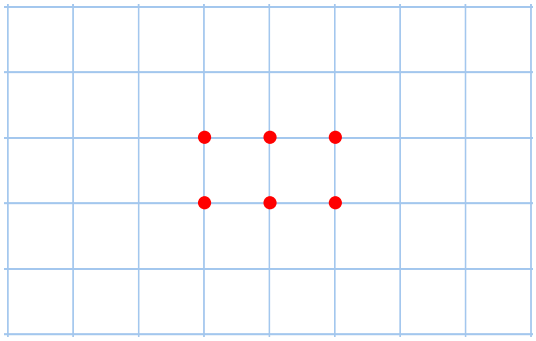

Consider the following points in the coordinate plane.

a. How many different (non-identical) triangles can be drawn using any three of these six points as vertices?

b. How can we be sure that there are no more possible triangles?

8.

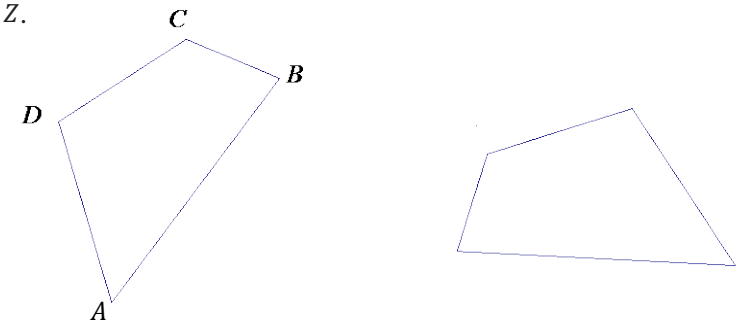

Quadrilateral $ABCD$ is identical with Quadrilateral $WXYZ$ with a correspondence $A \leftrightarrow W$, $B \leftrightarrow X$, $C \leftrightarrow Y$, and $D \leftrightarrow Z$.

a. In the figure below, label points W, X, Y, and Z on the second quadrilateral.

b. Set up a correspondence between the side lengths of the two quadrilaterals that matches sides of equal length.

c. Set up a correspondence between the angles of the two quadrilaterals that matches angles of equal measure.

Lesson 6 – Drawing Geometric Shapes

Essential Questions:

Exploratory Challenge

Use a ruler, protractor, and compass to complete the following problems. 1. Use your ruler to draw three segments of the following lengths: 4 cm, 7.2 cm, and 12.8 cm. Label each segment with its measurement.	
Draw complementary angles so that one angle is 35°. Label each angle with its measurement. Are the angles required to be adjacent?	
Draw vertical angles so that one angle is 125°. Label each angle formed with its measurement.	

Draw three distinct segments of lengths 2 cm, 4 cm, and 6 cm. Use your compass to draw three circles, each with a radius of one of the drawn segments. Label each radius with its measurement.	
Draw three adjacent angles, b, c, so that a = 25°, a = 90°, and a = 50°. Label each angle with its measurement.	
Draw a rectangle ABCD so that AB= CD = 8cm and BC = AD= 3 cm.	

Draw a segment AB that is 5 cm in length. Draw a second segment that is longer than AB and label one endpoint C. Use your compass to find a point on your second segment, which will be labeled D, so that CD = AB.	
Draw a segment AB with a length of your choice. Use your compass to construct two circles. • A circle with center A and radius AB • A circle with a center B and radius BA. Describe the construction in a sentence.	
Draw a horizontal segment AB, we cm in length. 1. Label a point O on AB that is 4 cm from B. 2. Point O will be the vertex of an angle <COB 3. Draw ray OC so that the ray is above the AB and <COB = 30°. 4. Draw a point P on AB that 4 cm from A. 5. Label p will be the vertex of an angle <QPO 6. Draw ray PQ so that the ray is above AB and <QPO = 30°.	

Draw a segment AB of length 4 cm. Draw the same circle from A and from B (i.e., do not adjust your compass in between) with a radius of a length that allows the two circles to intersect in two distinct locations. Label the points where the two circles intersect C and D. Join A and C with a segment; join B and C with a segment. Join A and D with a segment; join B and D with a segment. What kind of triangles are △ ABC and △ ABD? Justify your response	
Determine all possible measurements in the following triangle and use your tools to create a copy of it.	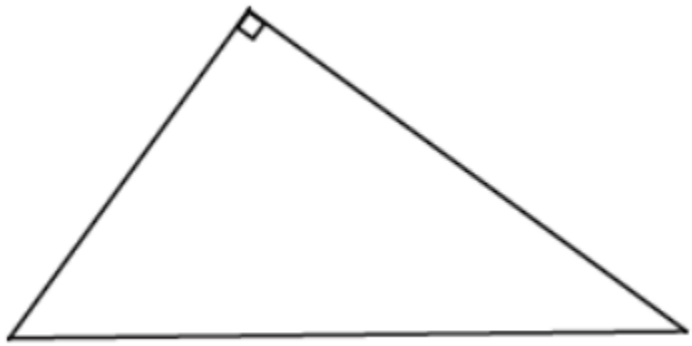

Summary

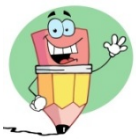

Lesson 6 - Independent Practice

Use a ruler, protractor, and compass to complete the following problems.

1. Draw a segment AB that is 5 cm in length, perpendicular to segment CD, 2 cm in length.

2. Draw supplementary angles so that one angle is 26°. Label each angle with its measurement.

3. Draw a △ ABC so that <b has a measurement 100°.

4. Draw a segment AB that is 3 cm in length. Draw a circle with center A and radius AB. Draw a second circle with diameter AB.

5. Draw and isosceles △ ABC. Begin by drawing <A with a measurement of 80°. Use the rays of <A as the equal legs of the triangle. Choose a length of your choice for the legs and use your compass to mark off each leg. Label each marked point with B and C. Label all angle measures.

6. Draw an isosceles △ DEF. Begin by drawing a horizontal segment DE that is 6 cm in length. Use your protractor to draw <D and <E so that the measurements of both angles are 30°. If the non horizontal rays of <D and <E do not already cross, extend each ray until the two rays interest. Label the point of the intersection F. Label all side and angle measurements.

7. Draw a segment AB that is 7 cm in length. Draw a circle with center A and a circle with center B so that the circles are not the same side, but do intersect in two distinct locations. Label one of the these intersections C. Join A and C and B to C to form △ ABC.

8. Draw an isosceles trapezoid WXYZ with two equal base angles, <W and <X, that each measure 100°. Use your compass to create the two equal sides of the trapezoid. Leave arc marks as evidence of the use of your compass. Label all angle measurements. Explain how you constructed the trapezoid.

Lesson 7 – Drawing Parallelogram

Essential Questions:

Example 1: Use what you know about drawing parallel lines with a setsquare to draw rectangle ABCD with dimensions of your choice. State the steps you used to draw your rectangle, and compare those steps to those of a partner's.	
Example 2: Use what your know about drawing parallel lines with a setsquare to draw rectangle ABCD with AB = 3 cm and BC = 5 cm. Write a plan for the steps you will take to draw ABCD.	
Example 3: Use a setsquare, ruler, and protractor to draw parallelogram PQRS so that measurement of <P = 50°, PQ == 5cm, the measurement of <Q = 130°, and the altitude to PQ is 4 cm.	

Exercise 1: Use a set, ruler, and protractor to draw parallelogram DEFG so that the measurements of <D = 40°, DE = 3 cm, the measurement of <E =140°, and the altitude to DE is 5 cm.	
Example 4: Use a setsquare, ruler, protractor to draw a rhombus ABCD so that the measurements of <A =80°, the measurements of <B = 100°, and each side of the rhombus measures 7 cm.	

Summary

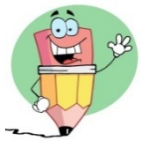

Lesson 7 - Independent Practice

1. Draw a rectangle ABCD with AB = 5 cm and BC = 7 cm.

2. Use a setsquare, ruler, and protractor to draw parallelogram PQRS so that the measurement of <P = 65 , PQ= 8cm, <Q = 115°, and the altitude to PQ is 3 cm.

3. Use a setsquare, ruler and protractor to draw a rhombus ABCD so that the measurement of <A = 60°, and each side of the rhombus measures 5 cm.

The following table contains partial information for parallelogram ABCD. Using no tools, make a sketch of the parallelogram. Then use a ruler, protractor, and setsquare to draw an accurate picture.

	$\angle A$	AB	Altitude to AB	BC	Altitude to BC
4.	45°	5 cm		4 cm	
5.	50°	3 cm		3 cm	
6.	60°	4 cm	4 cm		

7. Use what you know about drawing parallel lines with a setsquare to draw trapezoid ABCD with parallel sides AB and CD. The length of AB = 3 cm, and the length of CD = 5 cm; the height between the parallel sides is 4 cm. Write a plan for the steps you will take to draw ABCD.

8. Use the appropriate tools to draw rectangle FIND with FI = 5 cm, and IN = 10 cm.

9. Challenge: Determine the area of the largest rectangle that will fit inside an equilateral triangle with side length 5 cm.

Lesson 8 – Drawing Triangle

Essential Questions:

Exercise 1 - 2

1. Use your protractor and ruler to draw right triangle DEF. Label all sides and angle measurements. a. Predict how many of the right triangles drawn in class are identical to the triangle you have drawn. b. How many of the right triangles drawn in class are identical to the triangle you drew? Were you correct in your prediction?	
2. Given the following three sides of $\triangle$ ABC, use your compass to copy the triangle. The longest side has been copied for you already. Label the new triangle A'B'C', and indicate all side and angle measurements. For a reminder of how to begin, refer to Lesson 6, Exploratory Challenge, Question 10.	A_____B B_____C A_____C A_____C

Exploratory Challenge

A triangle is to be drawn provided the following conditions: the measurement of two angles is 30° and 60°, and the length of a side is 10 cm. Note that where each of these measurements is positioned is not fixed.

a. How is the premise of this problem different from Exercise 2?	
b. Given these measurements, do you think it will be possible to draw more than one triangle so that the triangles drawn will be different from each other? Or do you think attempting to draw more than one triangle with these measurements will just keep producing the same triangle, just turned around or flipped about?	
c. Based on the provided measurements, draw $\triangle ABC$ so that $\angle A = 30^\circ$, $\angle B = 60^\circ$, and $AB = 10$ cm. Describe how the 10 cm side is positioned.	

d. Now, use the same measurements, draw $\triangle$ A′ B′ C′ so that <A′ = 30°, <B = 60°, and AC = 10 cm.	
e. Last, again, using the same measurements, draw $\triangle$ A″ B″ C″ so that <A″ = 30°, <B″, = 60°, and B″C″ = 10 cm.	
f. Are the three drawn triangles identical? Justify your response using measurements.	

g. Draw △ A'''B''' C''' so that <A''' = 30°, <B'', = 60°, and B''C'' = 10 cm. Is it identical to any of the three triangles already drawn?	
h. Draw another triangle that meets the criteria of this challenge. Is it possible to draw any other triangles that would be different from the three drawn above?	

Summary

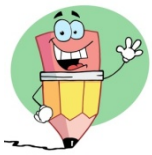

Lesson 8 - Independent Practice

1. Draw three different acute triangles XYZ, $X'Y'Z'$, and $X''Y''Z''$ so that one angle in each triangle is 45°. Label all sides and angle measurements. Why are your triangles not identical?

2. Draw three different equilateral triangles ABC, A'B'C', and A''B''C''. A side length of △ ABC is 3 cm. A side length of △ A'B'C' is 5 cm. A side length of △ A''B''C'' is 7 cm. Label all sides and angle measurements. Why are your triangles not identical?

3. Draw as many isosceles triangles that satisfy the following conditions: one angle measures 110°, and one side measures 6 cm. Label all angle and side measurements. How many triangles can be drawn under these conditions?

4. Draw three non-identical triangles so that two angles measure 50° and 60° and one side measures 5 cm.
   a. Why are the triangles not identical?
   b. Based on the diagrams you drew for part (a) and for Problem 2, what can you generalize about the criterion of three given angles in a triangle? Does this criterion determine a unique triangle?

Lesson 9 – Conditions for a Unique Triangle-Three side and Two Sides are the Included Angle

Essential Questions:

Exploratory Challenge

1.

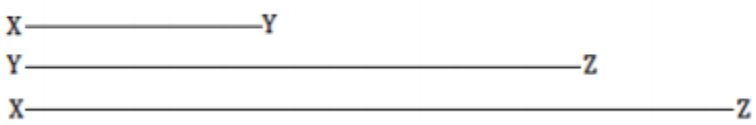

A triangle XYZ exists with side lengths of the segments below. Draw △ X"Y"Z" with the same side lengths as △ XYZ. Use your compass to determine the sides of △ X'Y'Z'. Use your ruler to measure side lengths. Leave all construction marks as evidence of your work, and label all side and angle measurements.

Under what condition is △ X'Y'Z' drawn? Compare the triangle you drew to two of your peers' triangles.

Are the triangles identical? Did the condition determine a unique triangle?

Use your construction to explain why. Do the results differ from your predictions?

2.

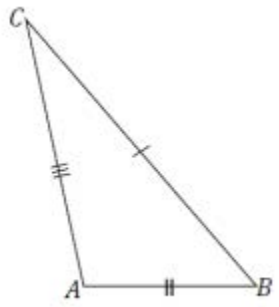

△ABC is located below. Copy the sides of the triangle to create △ A'B'C'. Use your compass to determine the sides of △ A'B'C'. Use your ruler to measure side lengths. Leave all construction marks as evidence of your work, and label all side and angle measurements. Under what condition is △ A'B'C drawn? Compare the triangle you drew to two of your peers' triangles. Are the triangles identical? Did the condition determine a unique triangle? Use your construction to explain why.

3.

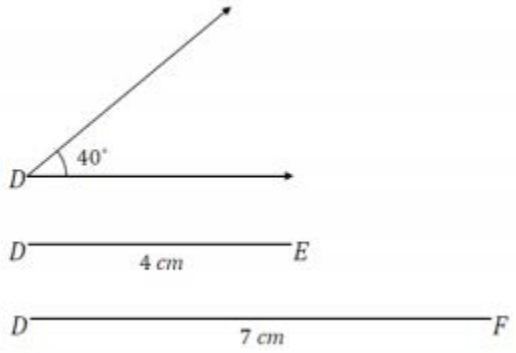

A triangle DEF has an angle of 40° adjacent to side lengths of 4 cm and 7 cm. Construct △ D'E'F' with side lengths D'E' = 4 cm, D'F' = 7 cm, and included angle $\angle D'$ = 40°. Use your compass to draw the sides of △ D'E'F'. Use your ruler to measure side lengths. Leave all construction marks as evidence of your work, and label all side and angle measurements.

   Under what condition is △ D'E'F' drawn? Compare the triangle you drew to two of your peers' triangles. Did the condition determine a unique triangle? Use your construction to explain why.

4. △ XYZ has side lengths XY = 2.5 cm, XZ = 4 cm, and ∠X = 120°. Draw △ X'Y'Z' under the same conditions. Use your compass and protractor to draw the sides of △ X'Y'Z' Use your ruler to measure side lengths. Leave all construction marks as evidence of your work, and label all side and angle measurements. Under what condition is △ X'Y'Z' drawn? Compare the triangle you drew to two of your peers' triangles. Are the triangles identical? Did the condition determine a unique triangle? Use your construction to explain why.	

Summary

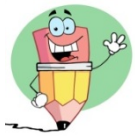

Lesson 9 - Independent Practice

1. A triangle with side lengths 3 cm, 4 cm, and 5 cm exists. Use your compass and ruler to draw a triangle with the same side lengths. Leave all construction marks as evidence of your work, and label all side and angle measurements.

Under what condition is the triangle drawn? Compare the triangle you drew to two of your peers' triangles. Are the triangles identical? Did the condition determine a unique triangle? Use your construction to explain why.

2. Draw triangles under the conditions described below.
   a. A triangle has side lengths 5 cm and 6 cm. Draw two non-identical triangles that satisfy these conditions. Explain why your triangles are not identical.

   b. A triangle has a side length of 7 cm opposite a 45° angle. Draw two non-identical triangles that satisfy these conditions. Explain why your triangles are not identical.

3. Diagonal BD is drawn in square ABCD. Describe what condition(s) can be used to justify that $\triangle$ ABD is identical to $\triangle$ CBD. What can you say about the measures of $\angle$ABD and $\angle$CBD Support your answers with a diagram and explanation of the correspondence(s) that exists.

4. Diagonals BD and AC are drawn in square ABCD. Show that $\triangle$ ABC is identical to $\triangle$ BAD, and then use this information to show that the diagonals are equal in length.

5. Diagonal QS is drawn in rhombus PQRS. Describe the condition(s) that can be used to justify that $\triangle$ PQS is identical to $\triangle$ RQS. Can you conclude that the measures of $\angle$ PQS and $\angle$ RQS are the same? Support your answer with a diagram and explanation of the correspondence(s) that exists.

6. Diagonals QS and PR are drawn in rhombus PQRS and meet at point T. Describe the condition(s) that can be used to justify that △ PQTis identical to △ RQT. Can you conclude that the line segments PR and QS are perpendicular to each other? Support your answers with a diagram and explanation of the correspondence(s) that exists.

Lesson 10 – Conditions for a Unique Triangle- Two Angles and A Given Side

Essential Questions:

Exploratory Challenge

1. A triangle XYZ has angle measures ∠X = 30° and ∠Y = 50°, and included side XY = 6 cm. Draw △ X'Y'Z' under the same condition as △ XYZ. Leave all construction marks as evidence of your work, and label all side and angle measurements. Under what condition is △ X'Y'Z' drawn? Compare the triangle you drew to two of your peers' triangles. Are the triangles identical? Did the condition determine a unique triangle? Use your construction to explain why.	
2. A triangle RST has angle measures ∠S = 90° and ∠T = 45° and included side ST = 7 cm. Draw △ R'S'T' under the same condition. Leave all construction marks as evidence of your work, and label all side and angle measurements. Under what condition is △ R'S'T' drawn? Compare the triangle you drew to two of your peers' triangles. Are the triangles identical? Did the condition determine a unique triangle? Use your construction to explain why.	

3. A triangle JKL has angle measures ∠J = 60° and ∠L = 25° and included side KL = 5 cm. Draw △ J'K'L' under the same condition. Leave all construction marks as evidence of your work, and label all side and angle measurements. Under what condition is △ J'K'L' drawn? Compare the triangle you drew to two of your peers' triangles. Are the triangles identical? Did the condition determine a unique triangle? Use your construction to explain why.	
4. A triangle ABC has angle measures ∠C = 35° and ∠B = 105° and included side AC = 7 cm. Draw △ A'B'C' under the same condition. Leave all construction marks as evidence of your work, and label all side and angle measurements. Under what condition is △ ABC drawn? Compare the triangle you drew to two of your peers' triangles. Are the triangles identical? Did the condition determine a unique triangle? Use your construction to explain why.	

Summary

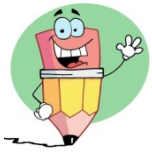

Lesson 10 - Independent Practice

1. In △ FGH, ∠F = 42° and ∠H= 70°. Side FH = 6 cm. Draw △ F'G'H' under the same condition as △ FGH. Leave all construction marks as evidence of your work, and label all side and angle measurements. What can you conclude about △ FGH and △ F'G'H'? Justify your response.

2. In △ WXY, ∠Y = 57° and ∠W= 103°. Side YX = 6.5 cm. Draw △ W'X'Y' under the same condition as △ WXY. Leave all construction marks as evidence of your work, and label all side and angle measurements. What can you conclude about △ WXY and △ W'X'Y'? Justify your response.

3. Points A, Z, and E are collinear, and $\angle B = \angle D$. What can be concluded about $\triangle$ ABZ and $\triangle$ EDZ? Justify your answer.

4. Draw $\triangle$ ABC so that $\angle$ A has a measurement of 60°, $\angle$ B has a measurement of 60°, and AB has a length of 8 cm. What are the lengths of the other sides?

5. Draw $\triangle$ ABC so that $\angle$ A has a measurement of 30°, $\angle$ B has a measurement of 60°, and BC has a length of 5 cm. What is the length of the longest side?

Lesson 11 – Conditions on Measurements that Determine a Triangle

Essential Questions:

Exploratory Challenge 1	
a. Can any three side lengths form a triangle? Why or why not?	
b. Draw a triangle according to these instructions: • Draw segment AB of length 10 cm in your notebook. • Draw segment BC of length 3 cm on one piece of patty paper. • Draw segment AC of length 5 cm on the other piece of patty paper. • Line up the appropriate endpoint on each piece of patty paper with the matching endpoint on segment AB. • Use your pencil point to hold each patty paper in place, and adjust the paper to form △ ABC.	
c. What do you notice?	
d. What must be true about the sum of the lengths of AC and BC if the two segments were to just meet? Use your patty paper to verify your answer.	

e. Based on your conclusion for part (d), what if BC = 3 cm as you originally had, but AC = 10 cm in length. Could you form △ ABC?	
f. What must be true about the sum of the lengths of AC and BC if the two segments were to meet and form a triangle?	

Exercise 1

Two sides of △ DEF have lengths of 5 cm and 8 cm. What are all the possible whole-number lengths for the remaining side?	

Exploratory Challenge 2

a. Which of the following conditions determine a triangle? Follow the instructions to try and draw △ ABC. Segment AB has been drawn for you as a starting point in each case.

i.

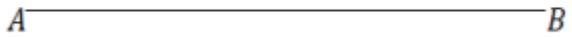

Choose measurements of ∠ A and ∠ B for △ ABC so that the sum of measurements is greater than 180°. Label your diagram.

Your chosen angle measurements:

∠ A= ∠ B=

Were you able to form a triangle? Why or why not?

ii.

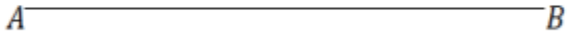

Choose measurements of ∠ A and ∠ B for △ ABC so that the measurement of ∠ A is supplementary to the measurement of ∠ B. Label your diagram.

Your chosen angle measurements:

∠ A= ∠B =

Were you able to form a triangle? Why or why not?

iii. Choose measurements of ∠ A and ∠ B for △ ABC so that the sum of measurements is less than 180°. Label your diagram. Your chosen angle measurements: ∠ A= ∠ B = Were you able to form a triangle? Why or why not?	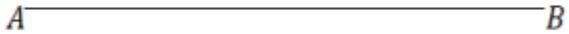
b. Which condition must be true regarding angle measurements in order to determine a triangle?	
c. Measure and label the formed triangle in part (a) with all three side lengths and the angle measurement for ∠ C. Now, use a protractor, ruler, and compass to draw △ A'B'C' with the same angle measurements but side lengths that are half as long.	
d. Do the three angle measurements of a triangle determine a unique triangle? Why or why not?	

Summary

Exercise 2

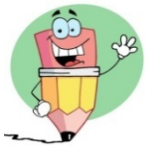

Which of the following sets of angle measurements determines a triangle?

a. 30°, 120°	
b. 125°, 55°	
c. 105°, 80°	
d. 90°, 89°	
e. 91°, 89°	
Choose one example from above that does determine a triangle and one that does not. For each, explain why it does or does not determine a triangle using words and a diagram.	

Lesson 11 - Independent Practice

1. Decide whether each set of three given lengths determines a triangle. For any set of lengths that does determine a triangle, use a ruler and compass to draw the triangle. Label all side lengths. For sets of lengths that do not determine a triangle, write "Does not determine a triangle," and justify your response.

   a. 3 cm, 4 cm, 5 cm

   b. 1 cm, 4 cm, 5 cm

   c. 1 cm, 5 cm, 5 cm

   d. 8 cm, 3 cm, 4 cm

   e. 8 cm, 8 cm, 4 cm

   f. 4 cm, 4 cm, 4 cm

2. For each angle measurement below, provide one angle measurement that will determine a triangle and one that will not determine a triangle. Provide a brief justification for the angle measurements that will not form a triangle. Assume that the angles are being drawn to a horizontal segment AB; describe the position of the non-horizontal rays of angles ∠ A and ∠ B.

$\angle A$	$\angle B$: A Measurement that Determines a Triangle	$\angle B$: A Measurement that *Does Not* Determine a Triangle	Justification for No Triangle
40°			
100°			
90°			
135°			

3. For the given side lengths, provide the minimum and maximum whole-number side lengths that determine a triangle.

Given Side Lengths	Minimum Whole Number Third Side Length	Maximum Whole Number Third Side Length
5 cm, 6 cm		
3 cm, 7 cm		
4 cm, 10 cm		
1 cm, 12 cm		

Lesson 12 – Unique Triangles-Two Sides and a Non-Included Angle

Essential Questions:

Exploratory Challenge

1. Use your tools to draw △ ABC in the space below, provided AB = 5 cm, BC = 3 cm, and ∠A = 30°. Continue with the rest of the problem as you work on your drawing.

   a. What is the relationship between the given parts of △ ABC?

   b. Which parts of the triangle can be drawn without difficulty? What makes this drawing challenging?

c. A ruler and compass are instrumental in determining where C is located.

- Even though the length of segment AC is unknown, extend the ray AC in anticipation of the intersection with segment BC.
- Draw segment BC with length 3 cm away from the drawing of the triangle.
- Adjust your compass to the length of BC.
- Draw a circle with center B and a radius equal to BC, or 3 cm.

d. How many intersections does the circle make with segment AC? What does each intersection signify?

e. Complete the drawing of △ ABC.

f. Did the results of your drawing differ from your prediction?

2. Now attempt to draw △ DEF in the space below, provided DE = 5 cm, EF = 3 cm, and ∠F= 90°. Continue with the rest of the problem as you work on your drawing.

   a. How are these conditions different from those in Exercise 1, and do you think the criteria will determine a unique triangle?
   b. What is the relationship between the given parts of △ DEF?
   c. Describe how you will determine the position of DE.
   d. How many intersections does the circle make FE.
   e. Complete the drawing of △ DEF. How is the outcome △ DEF different from that of △ ABC?
   f. Did your results differ from your prediction?

3. Now attempt to draw $\triangle$ JKL, provided KL =8 cm, KJ = 4 cm, and <J =120°. Use what you drew in exercises 1 and 2 to complete the full drawing.	
4. Review the conditions provided for each of the three triangles in the Exploratory Challenge, and discuss the uniqueness of the resulting drawing in each case.	

Summary

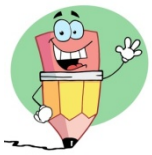

Lesson 12 - Independent Practice

1. In each of the triangles below, two sides and a non-included acute angle are marked. Use a compass to draw a nonidentical triangle that has the same measurements as the marked angle and marked sides (look at Exercise 1, part (e) of the Exploratory Challenge as a reference). Draw the new triangle on top of the old triangle. What is true about the marked angles in each triangle that results in two non-identical triangles under this condition?

a.

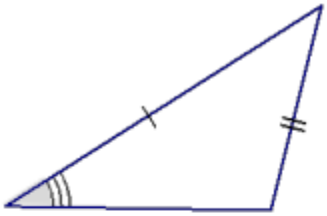

b.

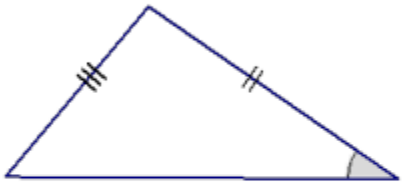

c.

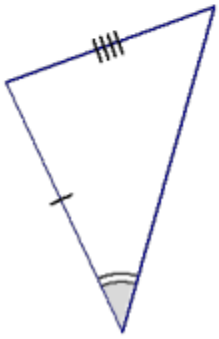

2.

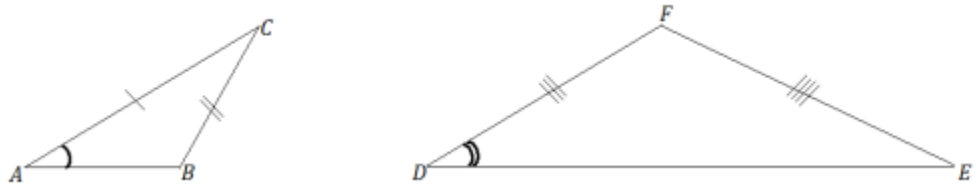

Sometimes two sides and a non-included angle of a triangle determine a unique triangle, even if the angle is acute. In the following two triangles, copy the marked information (i.e., two sides and a non-included acute angle), and discover which determines a unique triangle. Measure and label the marked parts. In each triangle, how does the length of the marked side adjacent to the marked angle compare with the length of the side opposite the marked angle? Based on your drawings, specifically state when the two sides and acute nonincluded angle condition determines a unique triangle.

3. A sub-condition of the two sides and non-included angle is provided in each row of the following table. Decide whether the information determines a unique triangle. Answer with a yes, no, or maybe (for a case that may or may not determine a unique triangle).

	Condition	Determines a Unique Triangle?
1	Two sides and a non-included 90° angle.	
2	Two sides and an acute, non-included angle.	
3	Two sides and a non-included 140° angle.	
4	Two sides and a non-included 20° angle, where the side adjacent to the angle is shorter than the side opposite the angle.	
5	Two sides and a non-included angle.	
6	Two sides and a non-included 70° angle, where the side adjacent to the angle is longer than the side opposite the angle.	

4. Choose one condition from the table in Problem 3 that does not determine a unique triangle, and explain why.

5. Choose one condition from the table in Problem 3 that does determine a unique triangle, and explain why.

Lesson 13 – Checking for Identical Triangles

Essential Questions:

Opening Exercise

a. List all the conditions that determine unique triangles.	
b. How are the terms identical and unique related?	

Each of the following problems gives two triangles. State whether the triangles are identical, not identical, or not necessarily identical. If the triangles are identical, give the triangle conditions that explain why, and write a triangle correspondence that matches the sides and angles. If the triangles are not identical, explain why. If it is not possible to definitively determine whether the triangles are identical, write "the triangles are not necessarily identical," and explain your reasoning.

Example 1

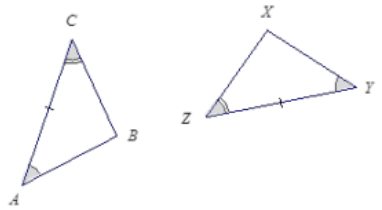

Exercises 1 -3

1. 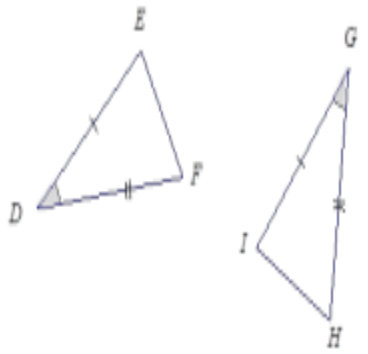	
2. 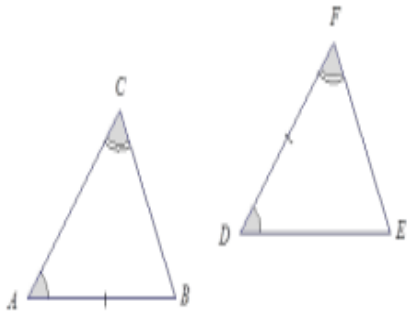	
3. 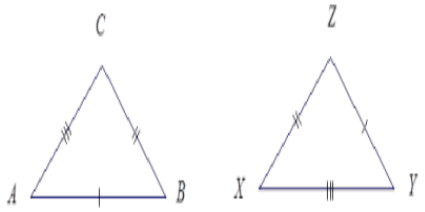	

In Example 2 and Exercises 4–6, three pieces of information are given for △ ABC and △ XYZ. Draw, freehand, the two triangles (do not worry about scale), and mark the given information. If the triangles are identical, give a triangle correspondence that matches equal angles and equal sides. Explain your reasoning.

Example 2	
AB= XZ, AC = XY, <A = <X	

Exercises 4 - 6

4. <A = <Z, <B= <Y, AB = YZ	
5. <A = <Z, <B = <Y, BC = XY	
6. <A = <Z, <B =<Y, BC = XZ	

Summary

Lesson 13 - Independent Practice

In each of the following four problems, two triangles are given. State whether the triangles are identical, not identical, or not necessarily identical. If possible, give the triangle conditions that explain why the triangles are identical, and write a triangle correspondence that matches the sides and angles. If the triangles are not identical, explain why. If it is not possible to definitively determine whether the triangles are identical, write "the triangles are not necessarily identical," and explain your reasoning.

1.

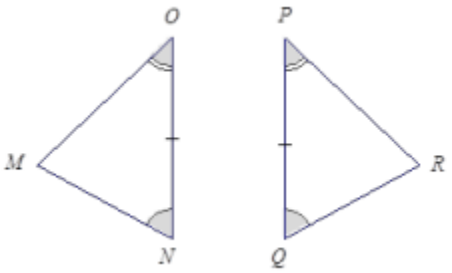

2.

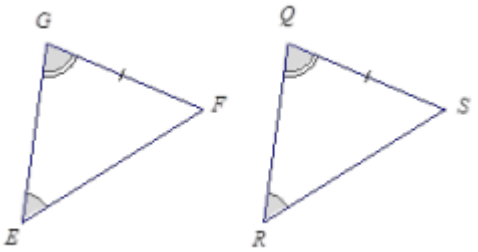

3.

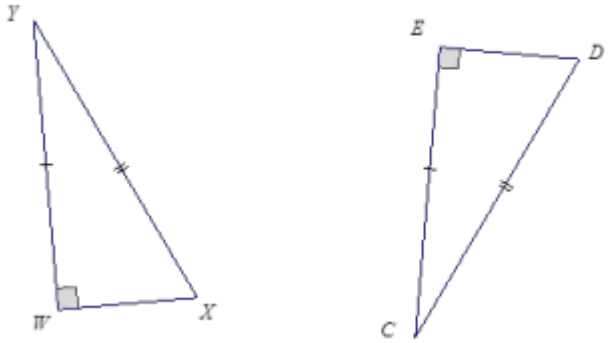

4.

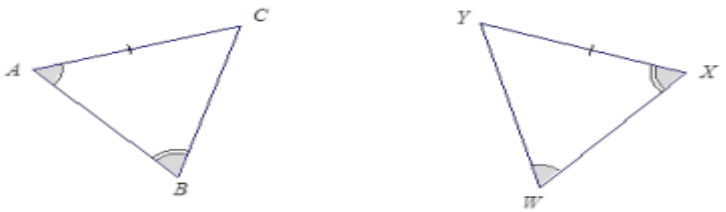

For Problems 5–8, three pieces of information are given for $\triangle AAAAAA$ and $\triangle YYYYYY$. Draw, freehand, the two triangles (do not worry about scale), and mark the given information. If the triangles are identical, give a triangle correspondence that matches equal angles and equal sides. Explain your reasoning.

5. AB = YZ, BC = ZX, AC = YX

6. AB = ZY, BC = ZX, <C = <Y

7. AB = XZ, <A = <Z, <C = <Y

8. AB = XY, AC = YZ, <C = <Z

Lesson 14 – Checking for Identical Triangle

Essential Questions:

Classwork

In each of the following problems, determine whether the triangles are identical, not identical, or not necessarily identical; justify your reasoning. If the relationship between the two triangles yields information that establishes a condition, describe the information. If the triangles are identical, write a triangle correspondence that matches the sides and angles.

Example 1

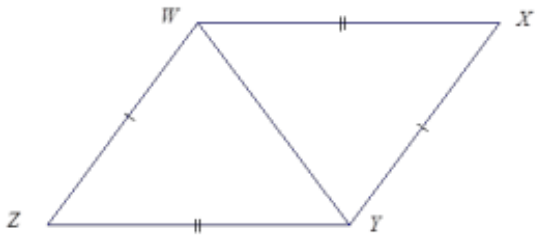

What is the relationship between the two triangles below?

Exercises 1 – 2

1.

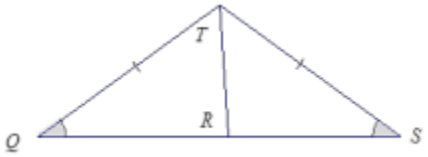

Are the triangles identical? Justify your reasoning.

2.

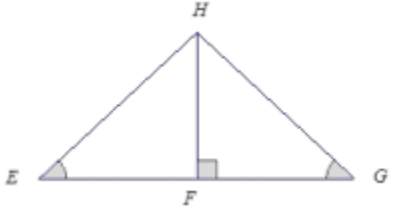

Are the triangles identical? Justify your reasoning.

Example 2

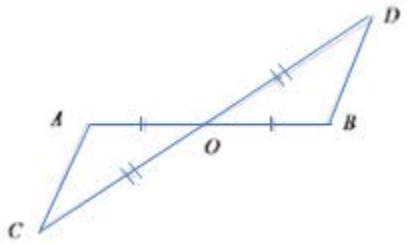

Are the triangles identical? Justify your reasoning.

Exercises 3 – 8

3.

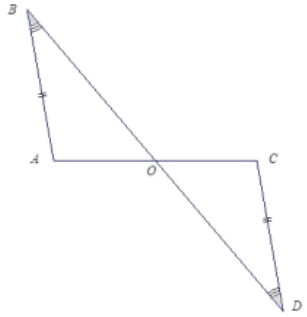

Are the triangles identical? Justify your reasoning.

4.

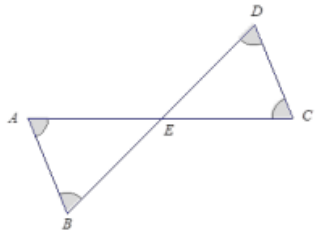

Are the triangles identical? Justify your reasoning.

5.

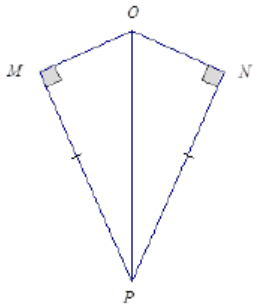

Are the triangles identical? Justify your reasoning.

6.

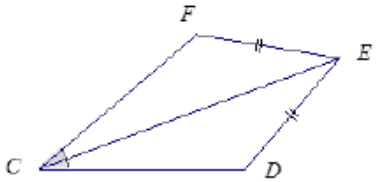

Are the triangles identical? Justify your reasoning.

7.

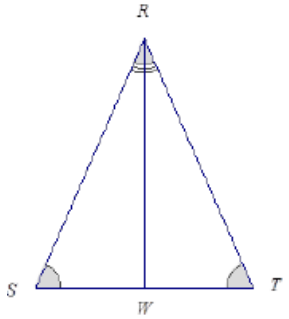

Are the triangles identical? Justify your reasoning.

8. Create your own labeled diagram and set of criteria for a pair of triangles. Ask a neighbor to determine whether the triangles are identical based on the provided information.	

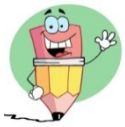

Summary

Lesson 14 - Independent Practice

In the following problems, determine whether the triangles are identical, not identical, or not necessarily identical; justify your reasoning. If the relationship between the two triangles yields information that establishes a condition, describe the information. If the triangles are identical, write a triangle correspondence that matches the sides and angles.

1. 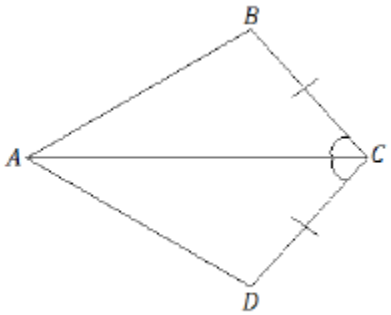	2. 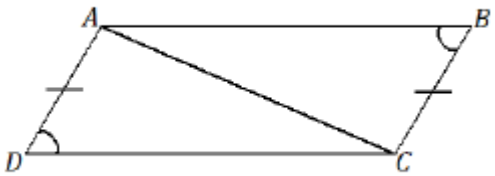
3. 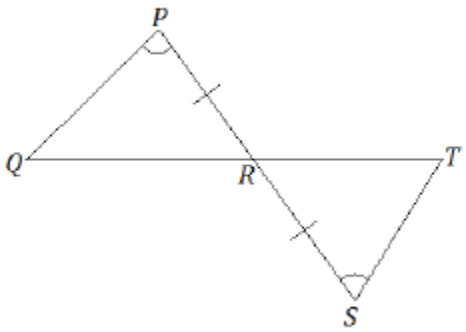	4. 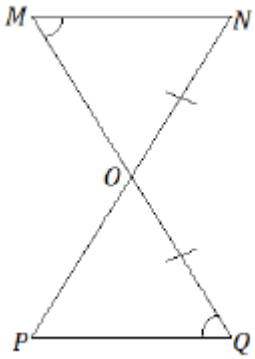

5.

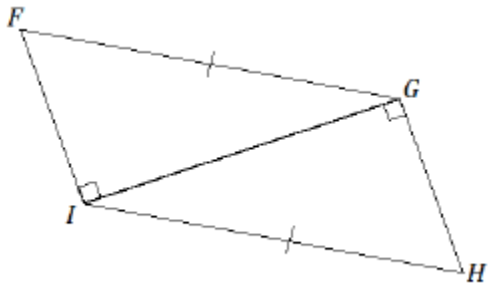

6.

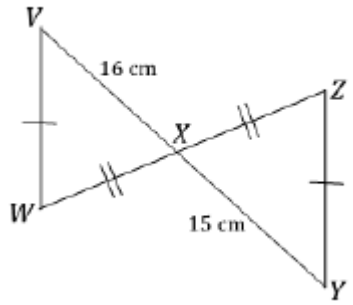

7.

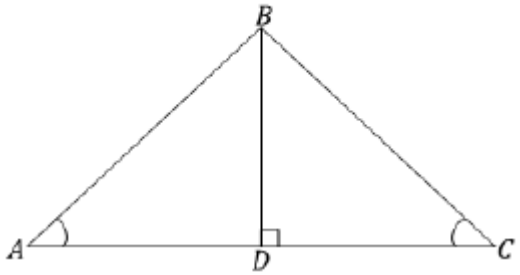

8.

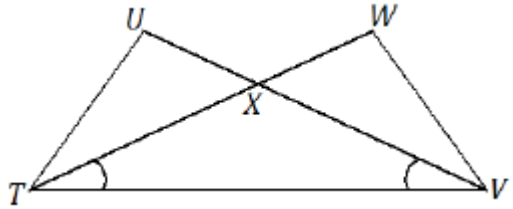

Are there any identical triangles in this diagram?

9.

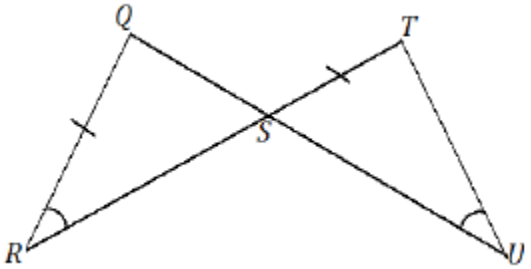

10.

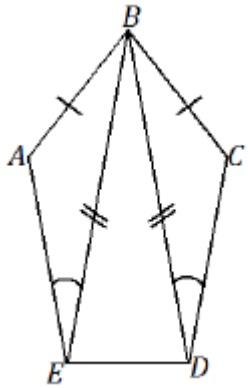

Lesson 15 – Using Unique Triangles to Solve Real-World and Mathematical Problems

Essential Questions:

Example 1

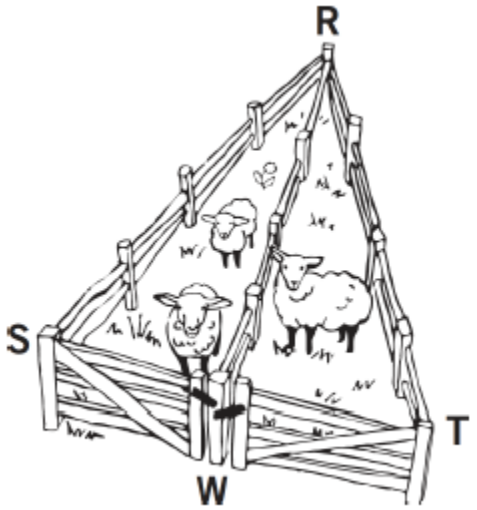

A triangular fence with two equal angles, ∠ S=∠T, is used to enclose some sheep. A fence is constructed inside the triangle that exactly cuts the other angle into two equal angles: ∠ SRW=∠ TRW. Show that the gates, represented by SW and WT, are the same width.

Example 2

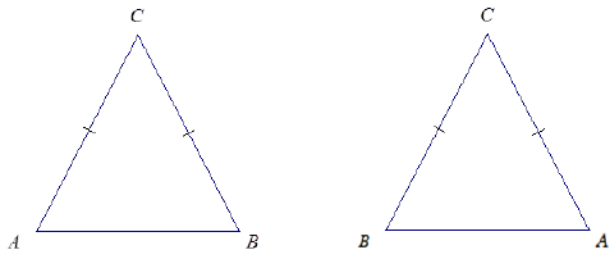

In △ ABC, AB = BC, John says that the triangle correspondence △ABC ↔△BAC matches two sides and the included angle and shows that $\angle A = \angle B$. Is John correct?

Exercises 1-4

1.

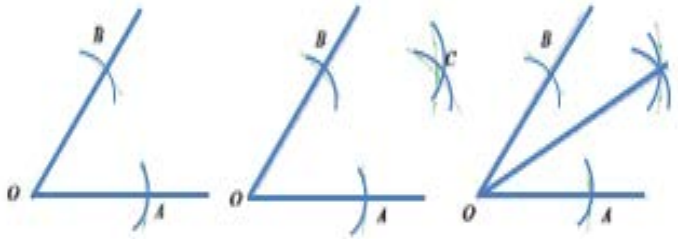

Mary puts the center of her compass at the vertex o of the angle and locates points A and B on the sides of the angle. Next, she centers her compass at each of A and B to locate point C. Finally, she constructs the ray OC. . Explain why ∠ BOC =∠ AOC.

2.

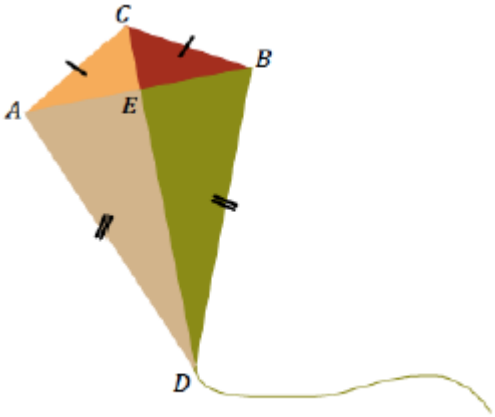

Quadrilateral ACBD is a model of a kite. The diagonals AB and CD represent the sticks that help keep the kite rigid.

   a. John says that ∠ ACD = ∠ BCD. Can you use identical triangles to show that John is correct?

   b. Jill says that the two sticks are perpendicular to each other. Use the fact that ∠ ACD =∠ BCD and what you know about identical triangles to show ∠ AEC =90°.

   c. John says that Jill's triangle correspondence that shows the sticks are perpendicular to each other also shows that the sticks cross at the midpoint of the horizontal stick. Is John correct? Explain.

3. In $\triangle ABC$, $\angle A = \angle B$. Jill says that the triangle correspondence $\triangle ABC \leftrightarrow \triangle BAC$ matches two sides and the included angle and shows that $AC = BC$. Is Jill correct?

4.

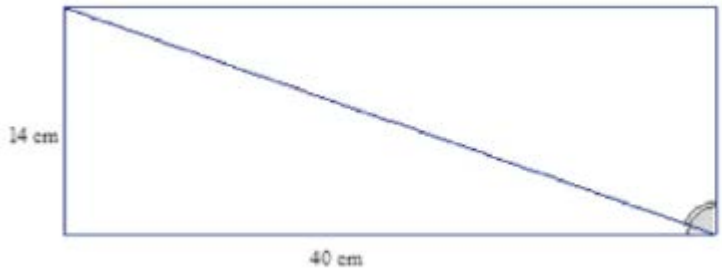

Right triangular corner flags are used to mark a soccer field. The vinyl flags have a base of 40 cm and a height of 14 cm.

   a. Mary says that the two flags can be obtained by cutting a rectangle that is 40 cm × 14 cm on the diagonal. Will that create two identical flags? Explain.

   b. Will measures the two non-right angles on a flag and adds the measurements together. Can you explain, without measuring the angles, why his answer is 90°?

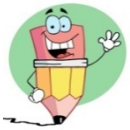

Summary

Lesson 15 - Independent Practice

1.

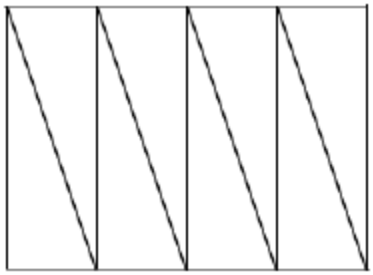

Jack is asked to cut a cake into 8 equal pieces. He first cuts it into equal fourths in the shape of rectangles, and then he cuts each rectangle along a diagonal. Did he cut the cake into 8 equal pieces? Explain.

2.

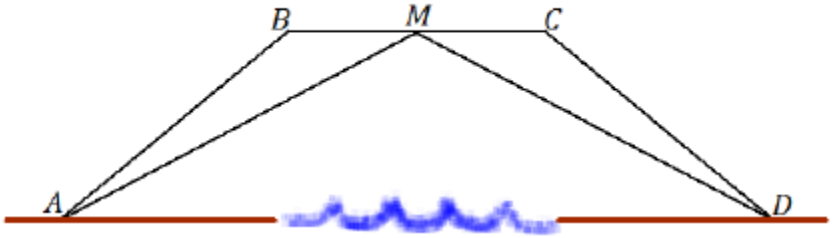

The bridge below, which crosses a river, is built out of two triangular supports. The point M lies on BC. The beams represented by AM and DM are equal in length, and the beams represented by AB and DC are equal in length. If the supports were constructed so that ∠ A and ∠ D are equal in measurement, is point M the midpoint of BC? Explain.

Lesson 16 – Slicing a Right Rectangular Prism with a Plane

Essential Questions:

Example 1

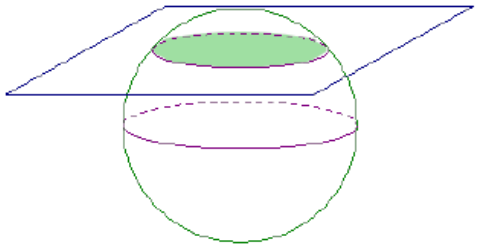

Figure 3. A Slice of Ball B

Consider a ball B. Figure 3 shows one possible slice of B.

a. What figure does the slicing plane form? Students may choose their method of representation of the slice (e.g., drawing a 2D sketch, a 3D sketch, or describing the slice in words).

b. Will all slices that pass through B be the same size? Explain your reasoning.

c. How will the plane have to meet the ball so that the plane section consists of just one point?

Example 2

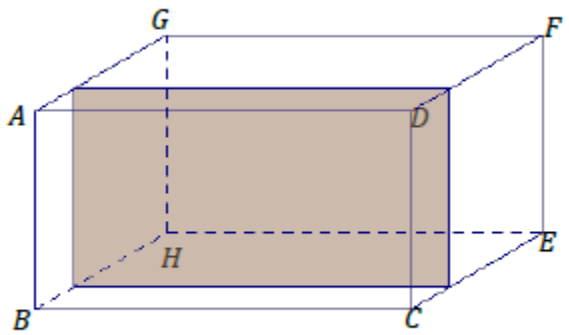

Figure 4

The right rectangular prism in Figure 4 has been sliced with a plane parallel to face ABCD. The resulting slice is a rectangular region that is identical to the parallel face.

a. Label the vertices of the rectangular region defined by the slice as WXYZ.	
b. To which other face is the slice parallel and identical?	
c. Based on what you know about right rectangular prisms, which faces must the slice be perpendicular to?	

Exercise 1:

Discuss the following questions with your group.

1. The right rectangular prism in Figure 5 has been sliced with a plane parallel to face LMON. a. Label the vertices of the rectangle defined by the slice as RSTU.	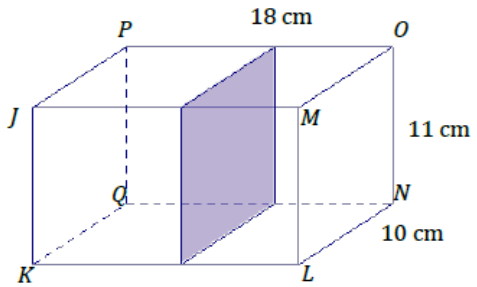 Figure 5
b. What are the dimensions of the slice?	
c. Based on what you know about right rectangular prisms, which faces must the slice be perpendicular to?	

Example 3

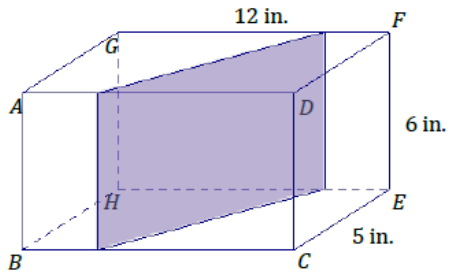

Figure 6

The right rectangular prism in Figure 6 has been sliced with a plane perpendicular to BCEH. The resulting slice is a rectangular region with a height equal to the height of the prism.

a. Label the vertices of the rectangle defined by the slice as WXYZ. b. To which other face is the slice perpendicular? c. What is the length of ZY? d. Joey looks at WXYZ and thinks that the slice may be a parallelogram that is not a rectangle. Based on what is known about how the slice is made, can he be right? Justify your reasoning.	

Exercises 2 – 6

In the following exercises, the points at which a slicing plane meets the edges of the right rectangular prism have been marked. Each slice is either parallel or perpendicular to a face of the prism. Use a straightedge to join the points to outline the rectangular region defined by the slice, and shade in the rectangular slice.

2. A slice parallel to a face	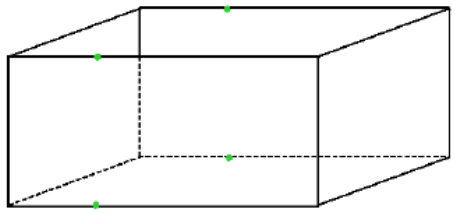
3. A slice perpendicular to a face	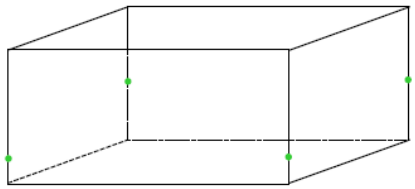
4. A slice perpendicular to a face	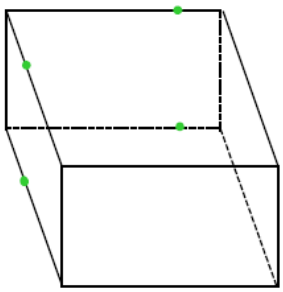

In Exercises 5–6, the dimensions of the prisms have been provided. Use the dimensions to sketch the slice from each prism, and provide the dimensions of each slice.

5. A slice parallel to a face	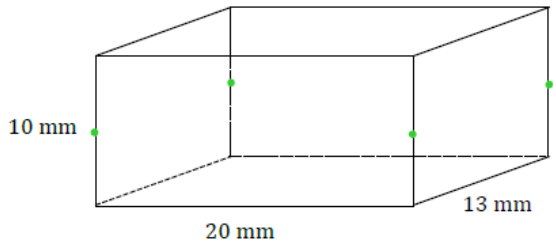
6. A slice perpendicular to a face	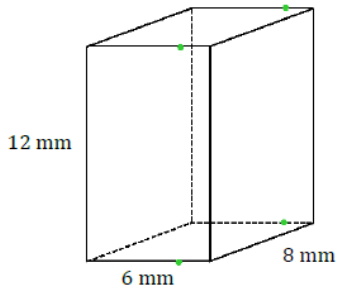

Summary

Lesson 16 - Independent Practice

A right rectangular prism is shown along with line segments that lie in a face. For each line segment, draw and give the approximate dimensions of the slice that results when the slicing plane contains the given line segment and is perpendicular to the face that contains the line segment.

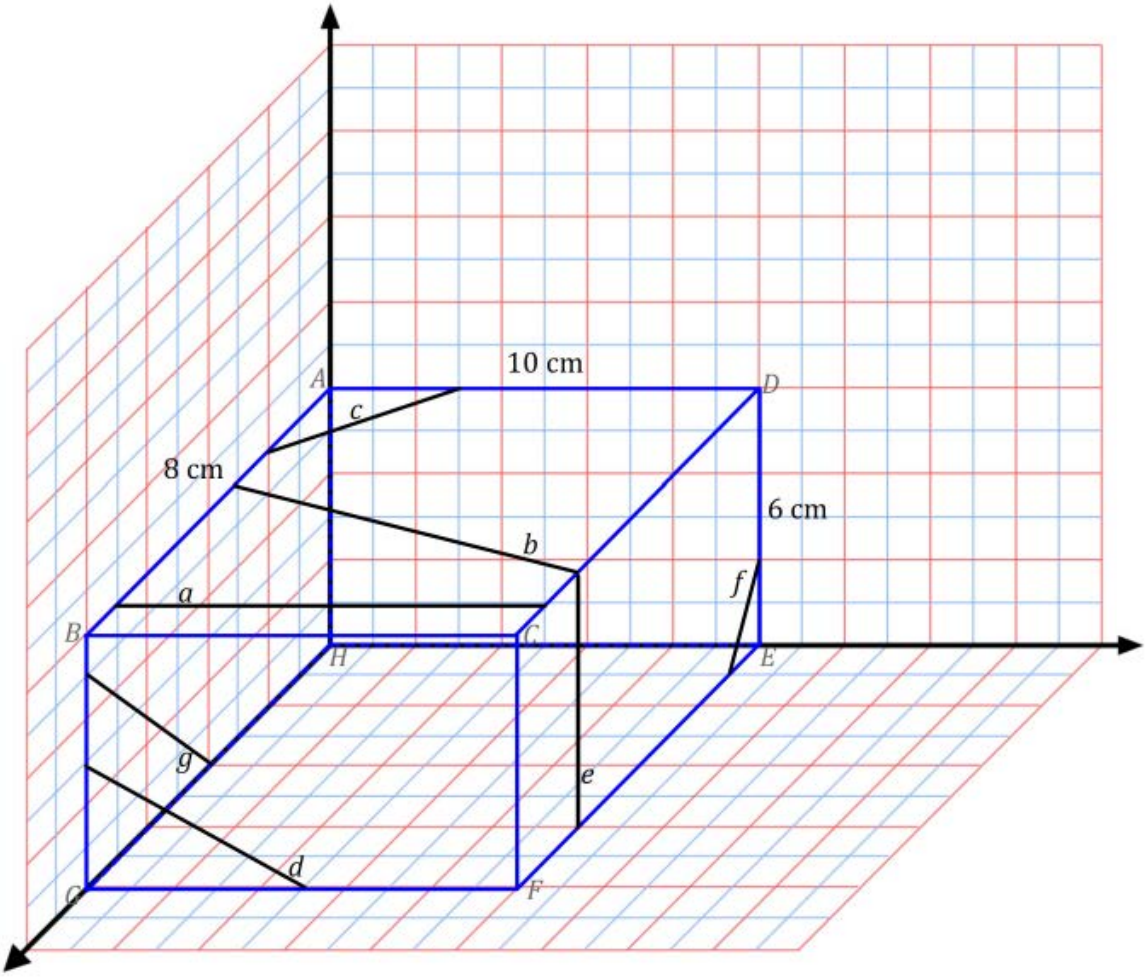

a.

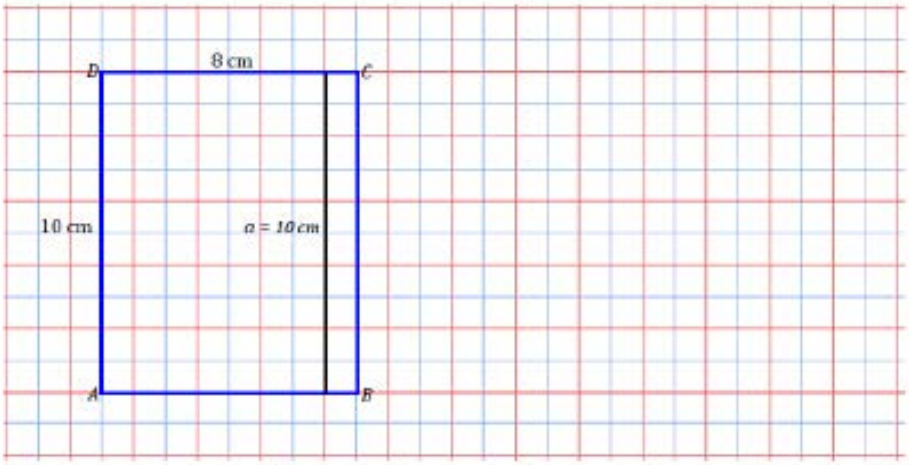

b.

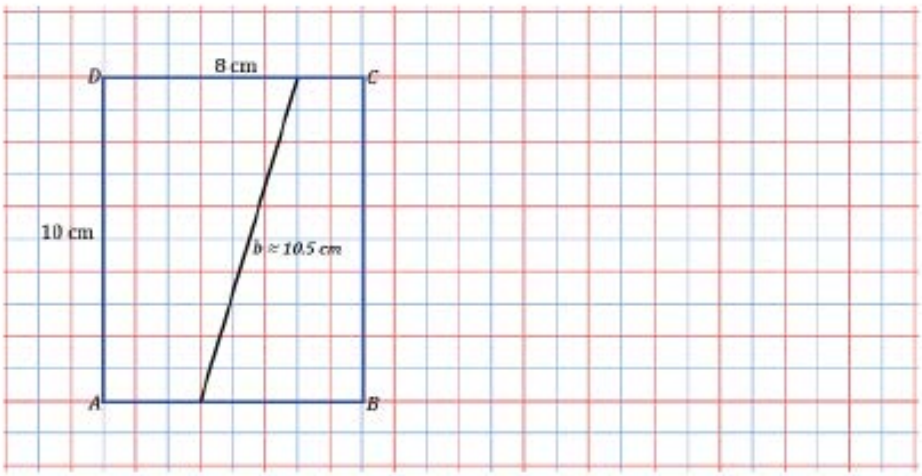

c.

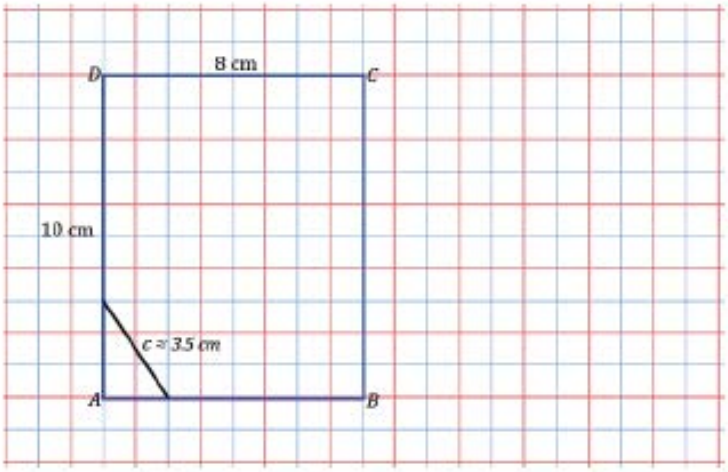

d.

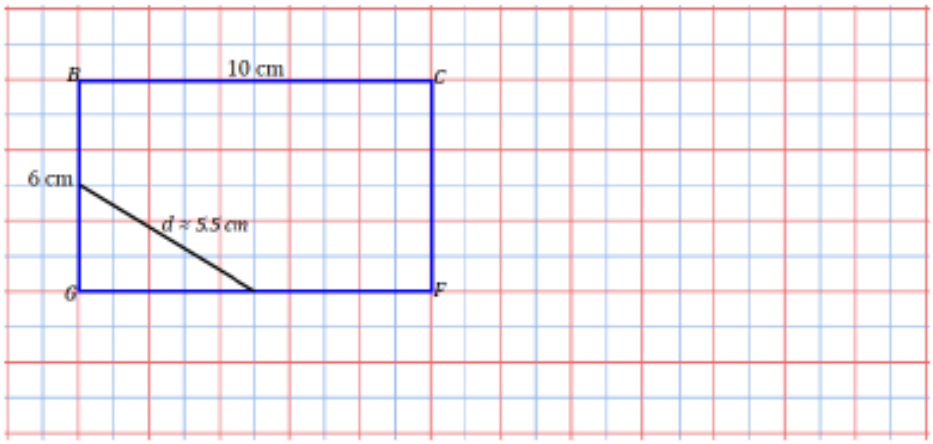

e.

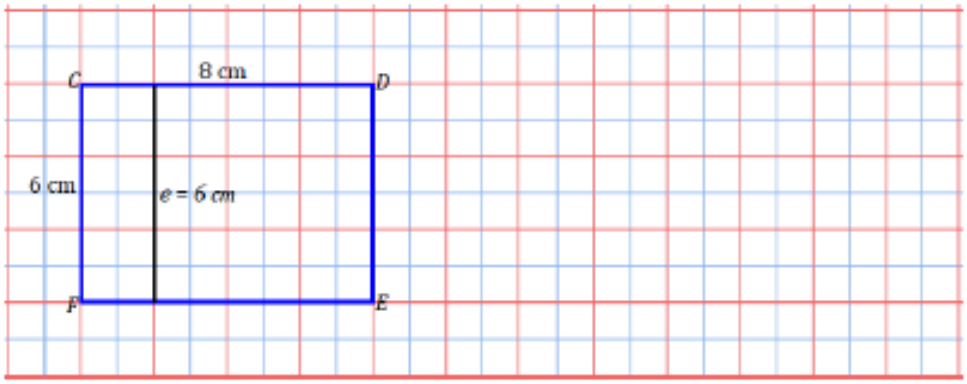

f.

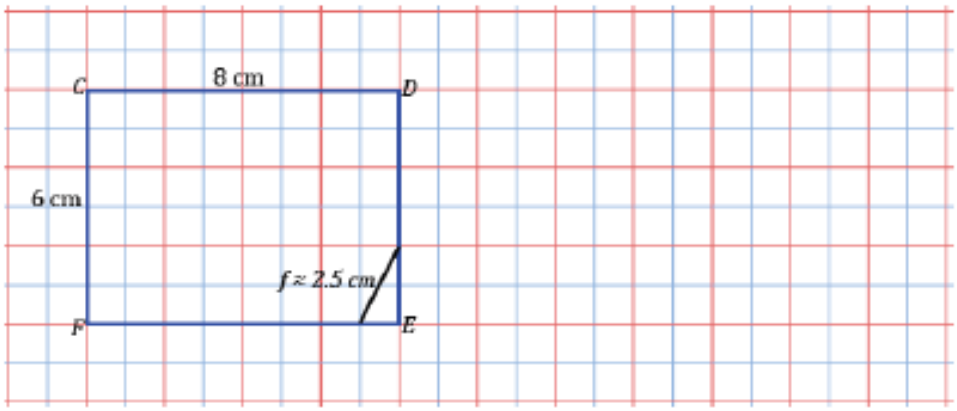

g-

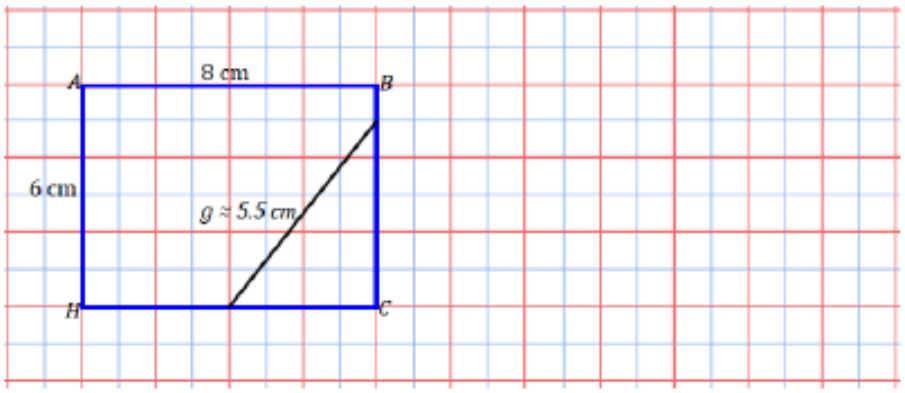

Lesson 17 – Slicing a Right Rectangular Pyramid with a Plane

Essential Questions:

Opening Classwork

RECTANGULAR PYRAMID: Given a rectangular region B in a plane E, and a point V not in E, the rectangular pyramid with base B and vertex V is the collection of all segments VP for any point P in B. It can be shown that the planar region defined by a side of the base B and the vertex V is a triangular region called a *lateral face*.

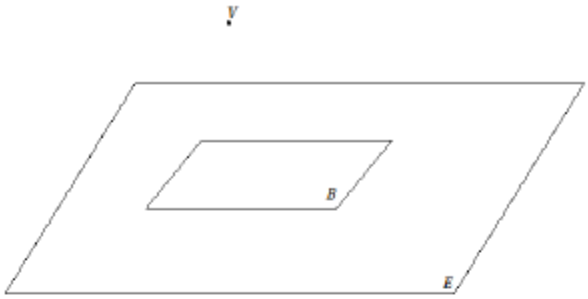

A rectangular region B in a plane E and a point V not in E.

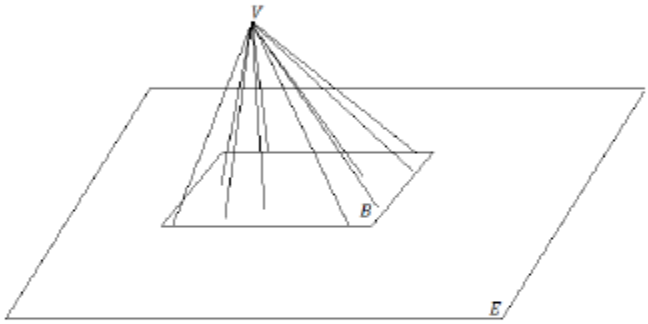

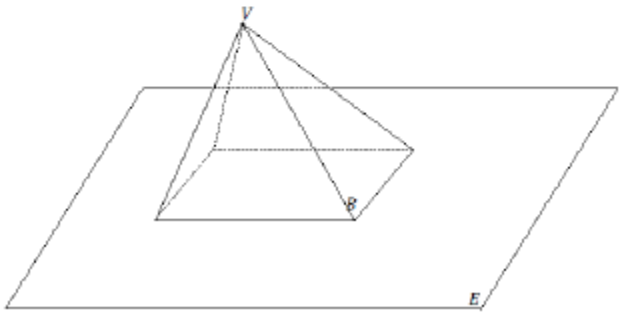

The rectangular pyramid will be determined by the collection of all segments VP for any point P. In B; here V is shown for a total of 10 points.

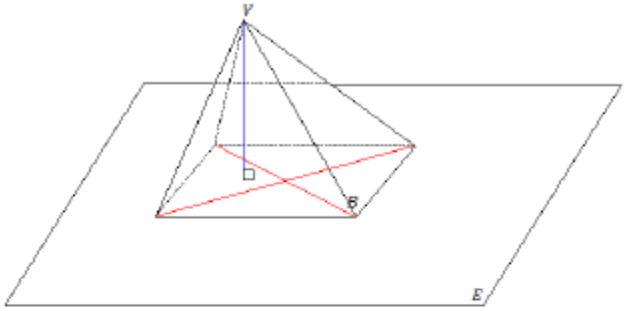

The rectangular pyramid is a solid once the collection of all segments VP for any point P in B are taken. The pyramid has a total of five faces: four lateral faces and a base.

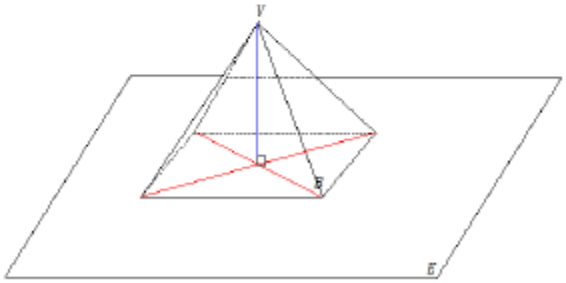

If the vertex lies on the line perpendicular to the base at its center (the intersection of the rectangle's diagonals), the pyramid is called a right rectangular pyramid. The example of the rectangular pyramid above is not a right rectangular pyramid, as evidenced in this image. The perpendicular from V does not meet at the intersection of the diagonals of the rectangular base B.

The following is an example of a right rectangular pyramid. The opposite lateral faces are identical isosceles triangles.

Example 1

Use the models you built to assist in a sketch of a pyramid. Though you are sketching from a model that is opaque, use dotted lines to represent the edges that cannot be seen from your perspective.	

Example 2

Sketch a right rectangular pyramid from three vantage points: (1) from directly over the vertex, (2) from facing straight on to a lateral face, and (3) from the bottom of the pyramid. Explain how each drawing shows each view of the pyramid.	

Example 3

Assume the following figure is a top-down view of a rectangular pyramid. Make a reasonable sketch of any two adjacent lateral faces. What measurements must be the same between the two lateral faces? Mark the equal measurement. Justify your reasoning for your choice of equal measurements.	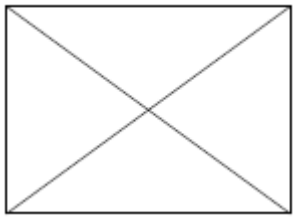

Example 4

a.

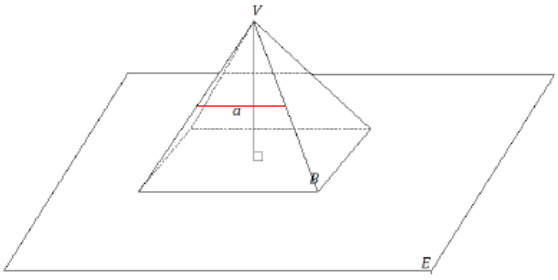

A slicing plane passes through segment a parallel to base B of the right rectangular pyramid below. Sketch what the slice will look like into the figure. Then sketch the resulting slice as a two-dimensional figure. Students may choose how to represent the slice (e.g., drawing a 2D or 3D sketch or describing the slice in words).

b. What shape does the slice make? What is the relationship between the slice and the rectangular base of the pyramid?

Example 5

A slice is to be made along segment a perpendicular to base B of the right rectangular pyramid below.

a. Which of the following figures shows the correct slice? Justify why each of the following figures is or is not a correct diagram of the slice.

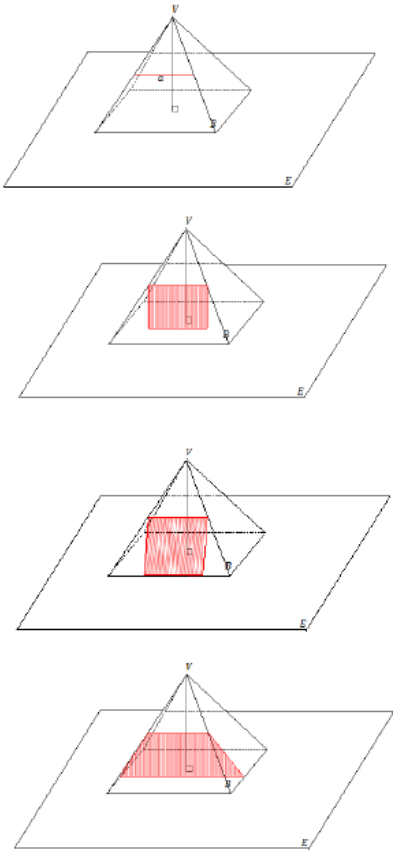

b.

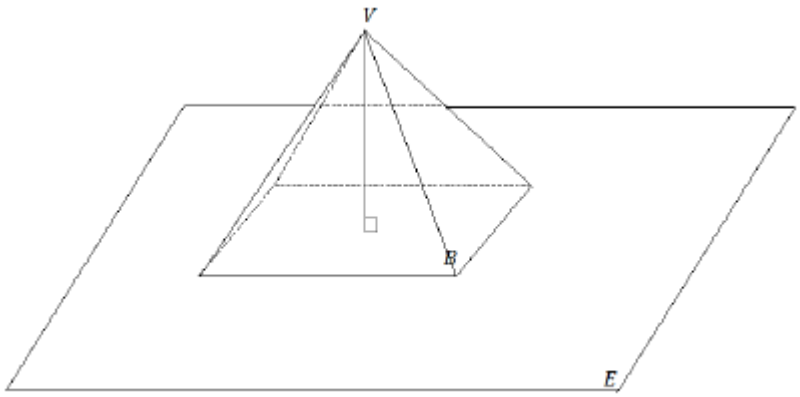

A slice is taken through the vertex of the pyramid perpendicular to the base. Sketch what the slice will look like into the figure. Then, sketch the resulting slice itself as a two-dimensional figure.

Summary

Lesson 17 - Independent Practice

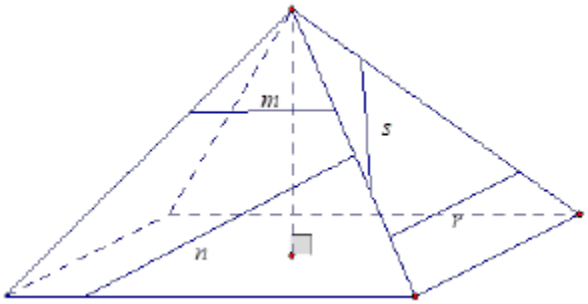

A side view of a right rectangular pyramid is given. The line segments lie in the lateral faces.

a. For segments n, s, and r, sketch the resulting slice from slicing the right rectangular pyramid with a slicing plane that contains the line segment and is perpendicular to the base.

b. For segment m, sketch the resulting slice from slicing the right rectangular pyramid with a slicing plane that contains the segment and is parallel to the base.

Note: To challenge yourself, you can try drawing the slice into the pyramid.

c.

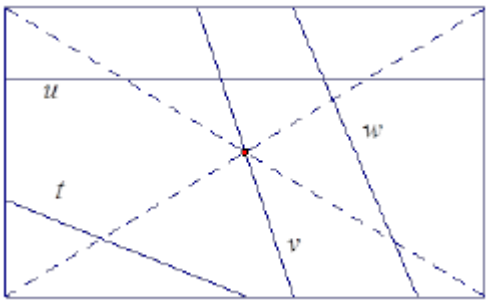

A top view of a right rectangular pyramid is given. The line segments lie in the base face. For each line segment, sketch the slice that results from slicing the right rectangular pyramid with a plane that contains the line segment and is perpendicular to the base.

Lesson 18 – Slicing on an Angle

Essential Questions:

Example 1

With your group, discuss whether a right rectangular prism can be sliced at an angle so that the resulting slice looks like the figure in Figure 1. If it is possible, draw an example of such a slice into the following prism.

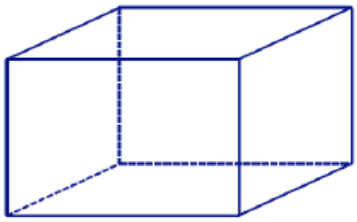

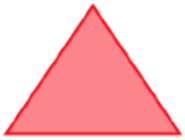

Figure 1

Exercise 1

a.

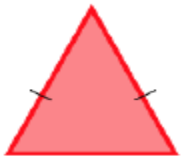

Figure 2

With your group, discuss how to slice a right rectangular prism so that the resulting slice looks like the figure in Figure 2. Justify your reasoning.

b.

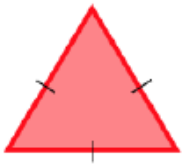

Figure 3

With your group, discuss how to slice a right rectangular prism so that the resulting slice looks like the figure in Figure 3. Justify your reasoning.

Example 2

With your group, discuss whether a right rectangular prism can be sliced at an angle so that the resulting slice looks like the figure in Figure 4. If it is possible, draw an example of such a slice into the following prism.

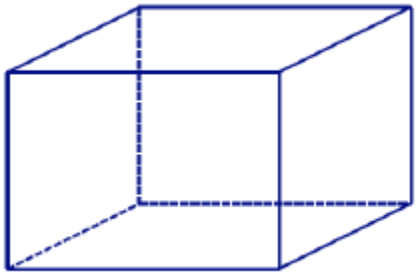

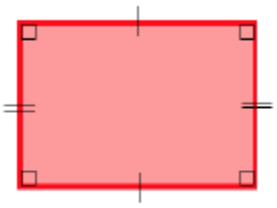

Figure 4

Exercise 2

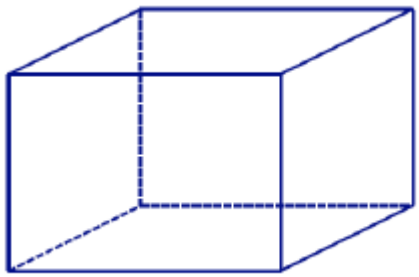

In Example 2, we discovered how to slice a right rectangular prism to makes the shapes of a rectangle and a parallelogram. Are there other ways to slice a right rectangular prism that result in other quadrilateral-shaped slices?

Example 3

a.

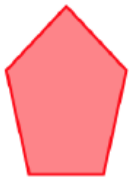

Figure 5

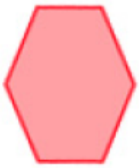

Figure 6

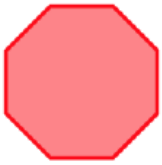

Figure 7

If slicing a plane through a right rectangular prism so that the slice meets the three faces of the prism, the resulting slice is in the shape of a triangle; if the slice meets four faces, the resulting slice is in the shape of a quadrilateral. Is it possible to slice the prism in a way that the region formed is a pentagon (as in Figure 5)? A hexagon (as in Figure 6)? An octagon (as in Figure 7)?

b. Draw an example of a slice in a pentagon shape and a slice in a hexagon shape.

Example 4

a.

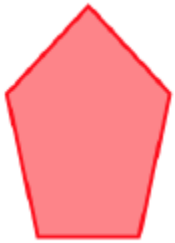

Figure 8

With your group, discuss whether a right rectangular pyramid can be sliced at an angle so that the resulting slice looks like the figure in Figure 8. If it is possible, draw an example of such a slice into the following pyramid.

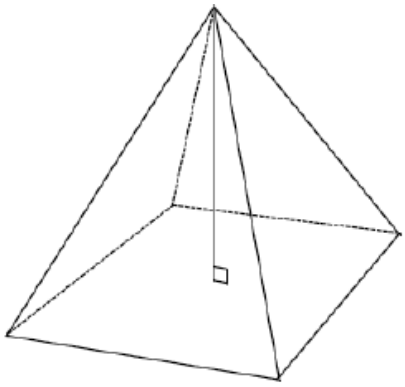

b.

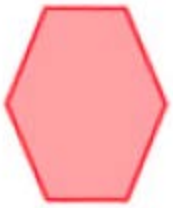

Figure 9

Summary

With your group, discuss whether a right rectangular pyramid can be sliced at an angle so that the resulting slice looks like the figure in Figure 9. If it is possible, draw an example of such a slice into the pyramid above.

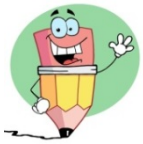

Lesson 18 - Independent Practice

1. Draw a slice into the right rectangular prism at an angle in the form of the provided shape, and draw each slice as a 2D shape.

	Slice made in the prism	Slice as a 2D shape
a. A triangle	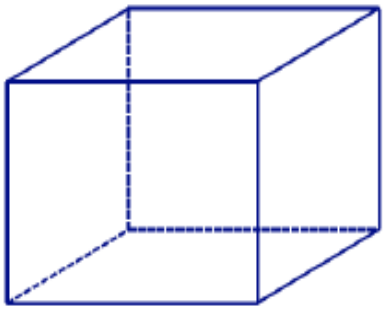	
b. A quadrilateral	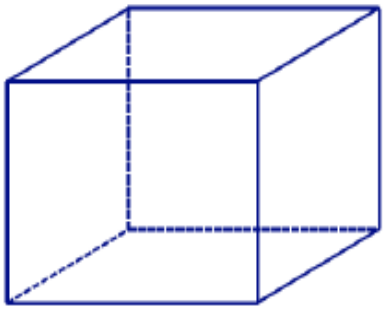	
c. A pentagon	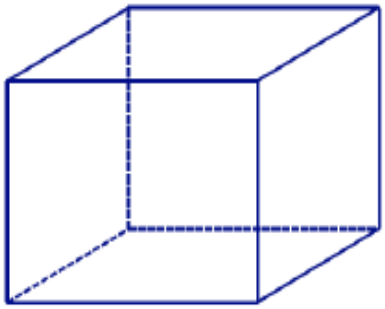	
d. A hexagon	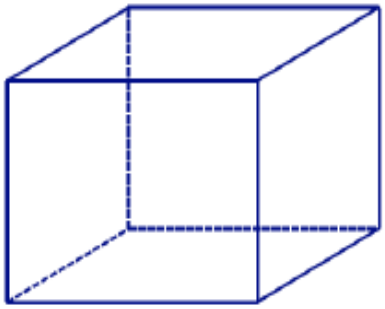	

2. Draw slices at an angle in the form of each given shape into each right rectangular pyramid, and draw each slice as a 2D shape.

	Slice made in the pyramid	Slice as a 2D shape
a. A triangle	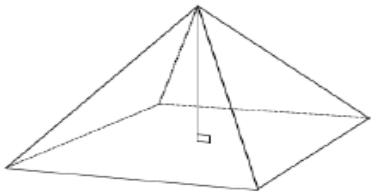	
b. A quadrilateral	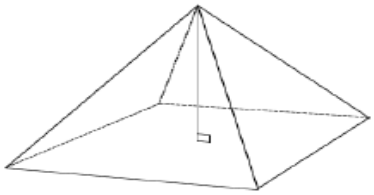	
c. A pentagon	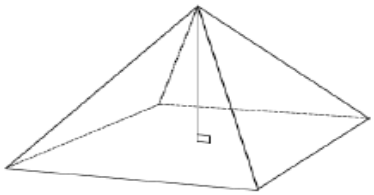	

3. Why is it not possible to draw a slice in the shape of a hexagon for a right rectangular pyramid?

4. If the slicing plane meets every face of a right rectangular prism, then the slice is a hexagonal region. What can you say about opposite sides of the hexagon?

5. Draw a right rectangular prism so that rectangles ABCD and A'B'C'D' are base faces. The line segments AA', BB', CC', and DD' are edges of the lateral faces.

   a. A slicing plane meets the prism so that vertices A, B, C, and D lie on one side of the plane, and vertices A', B', C', and D' lie on the other side. What other information can be concluded about the slice based on its position?

   b. A slicing plane meets the prism so that vertices A,B, C and B' are on one side of the plane, and vertices A', D', C', and D' are on the other side. What other information can be concluded about the slice based on its position?

Lesson 19 – Understanding Three-Dimensional Figures

Essential Questions:

Example 1

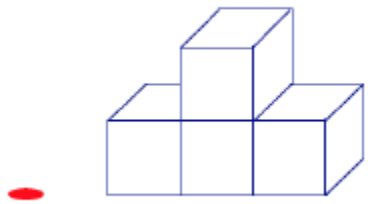

If slices parallel to the tabletop (with height a whole number of units from the tabletop) were taken of this figure, then what would each slice look like?

Example 2

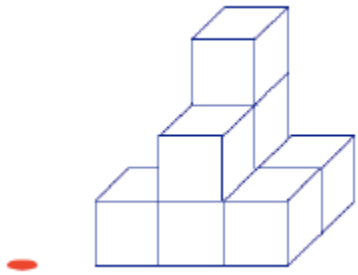

If slices parallel to the tabletop were taken of this figure, then what would each slice look like?

Exercise 1

Based on the level slices you determined in Example 2, how many unit cubes are in the figure?

Exercise 2

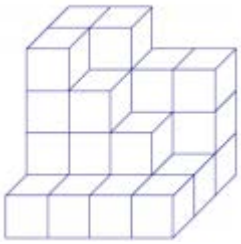

a. If slices parallel to the tabletop were taken of this figure, then what would each slice look like?

b. Given the level slices in the figure, how many unit cubes are in the figure?

Example 3

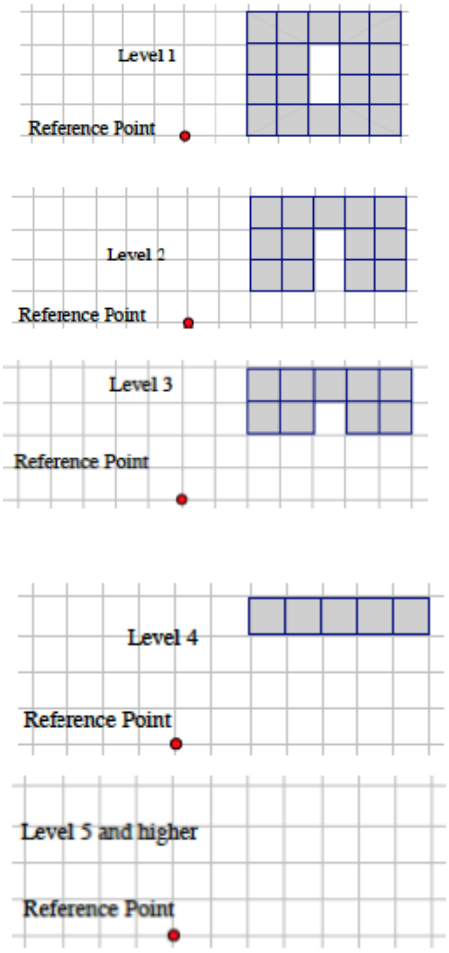

Given the level slices in the figure, how many unit cubes are in the figure?

Exercise 3

Sketch your own three-dimensional figure made from cubes and the slices of your figure. Explain how the slices relate to the figure.	

Summary

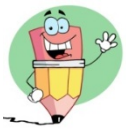

Lesson 19 - Independent Practice

1. In the given three-dimensional figures, unit cubes are stacked exactly on top of each other on a tabletop. Each block is either visible or below a visible block.

   a.

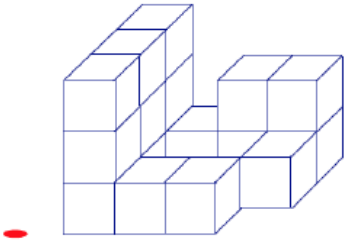

The following three-dimensional figure is built on a tabletop. If slices parallel to the tabletop are taken of this figure, then what would each slice look like?

   b. Given the level slices in the figure, how many cubes are in the figure?

2.

a.

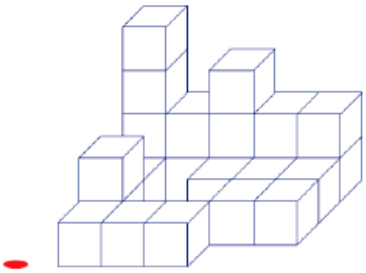

The following three-dimensional figure is built on a tabletop. If slices parallel to the tabletop are taken of this figure, then what would each slice look like?

b. Given the level slices in the figure, how many cubes are in the figure?

3.

a.

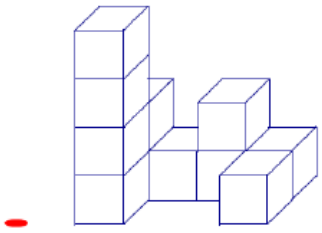

The following three-dimensional figure is built on a tabletop. If slices parallel to the tabletop are taken of this figure, then what would each slice look like?

b. Given the level slices in the figure, how many cubes are in the figure?

4. John says that we should be including the Level 0 slice when mapping slices. Naya disagrees, saying it is correct to start counting cubes from the Level 1 slice. Who is right?

5. Draw a three-dimensional figure made from cubes so that each successive layer farther away from the tabletop has one less cube than the layer below it. Use a minimum of three layers. Then draw the slices, and explain the connection between the two.

Lesson 20 – Problems Involving Area and Surface Area

Essential Questions:

Opening Exercise

Find the area of each shape based on the provided measurements. Explain how you found each area.

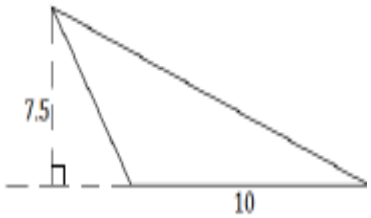	
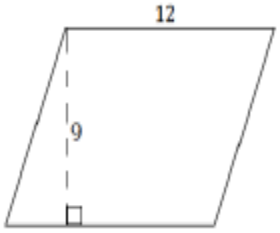	
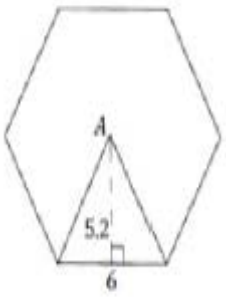	
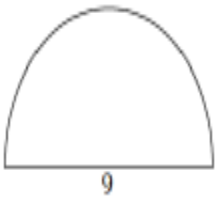	

Example 1

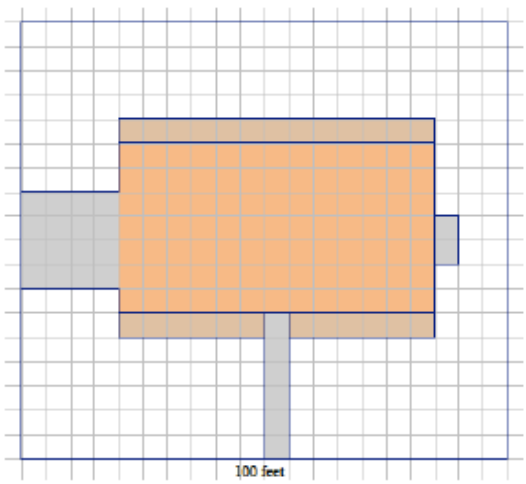

A landscape company wants to plant lawn seed. A 20 lb. bag of lawn seed will cover up to 420 sq. ft. of grass and costs $49.98 plus the 8% sales tax. A scale drawing of a rectangular yard is given. The length of the longest side is 100 ft. The house, driveway, sidewalk, garden areas, and utility pad are shaded. The unshaded area has been prepared for planting grass. How many 20 lb. bags of lawn seed should be ordered, and what is the cost?

Exercise 1

A landscape contractor looks at a scale drawing of a yard and estimates that the area of the home and garage is the same as the area of a rectangle that is 100 ft.× 35 ft. The contractor comes up with 5,500 ft2. How close is this estimate?

Example 2

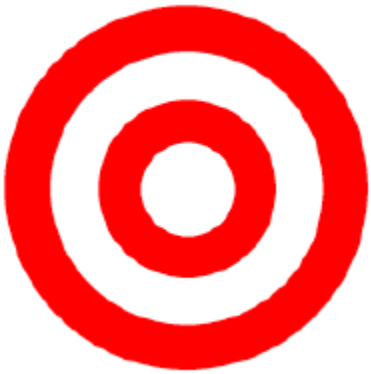

Ten dartboard targets are being painted as shown in the following figure. The radius of the smallest circle is 3 in. and each successive larger circle is 3 in. more in radius than the circle before it. A can of red and of white paint is purchased to paint the target. Each 8 oz. can of paint covers 16 ft2. Is there enough paint of each color to create all ten targets?

Summary

Lesson 20 - Independent Practice

1.

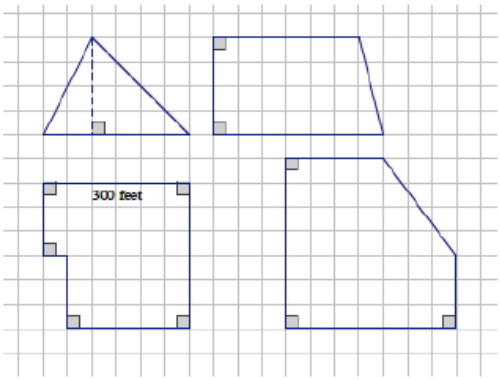

A farmer has four pieces of unfenced land as shown to the right in the scale drawing where the dimensions of one side are given. The farmer trades all of the land and $10,000 for 8 acres of similar land that is fenced. If one acre is equal to 43,560 ft2, how much per square foot for the extra land did the farmer pay rounded to the nearest cent?

2. An ordinance was passed that required farmers to put a fence around their property. The least expensive fences cost $10 for each foot. Did the farmer save money by moving the farm?

3.

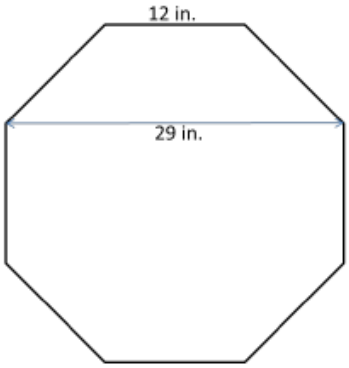

A stop sign is an octagon (i.e., a polygon with eight sides) with eight equal sides and eight equal angles. The dimensions of the octagon are given. One side of the stop sign is to be painted red. If Timmy has enough paint to cover 500 ft2, can he paint 100 stop signs? Explain your answer.

4.

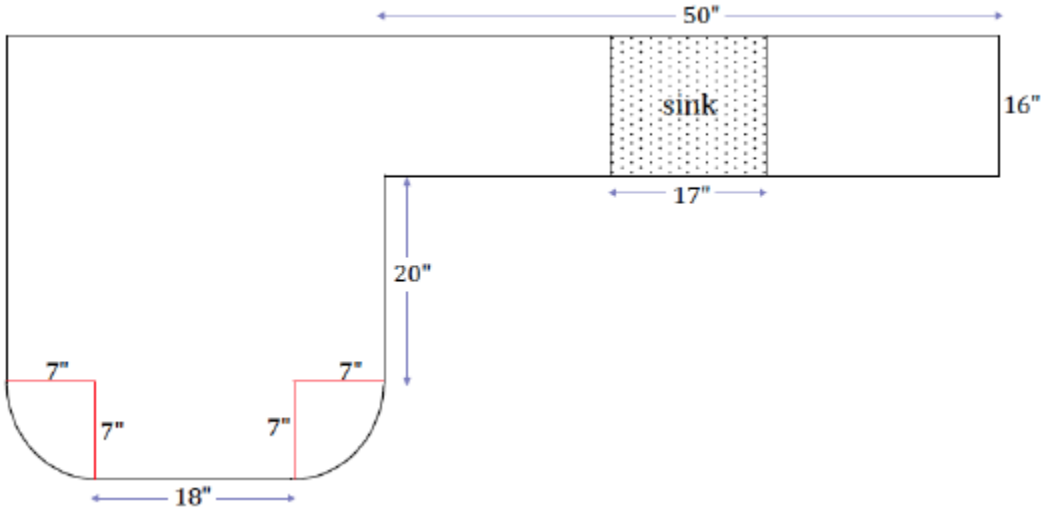

The Smith family is renovating a few aspects of their home. The following diagram is of a new kitchen countertop. Approximately how many square feet of counter space is there?

5.

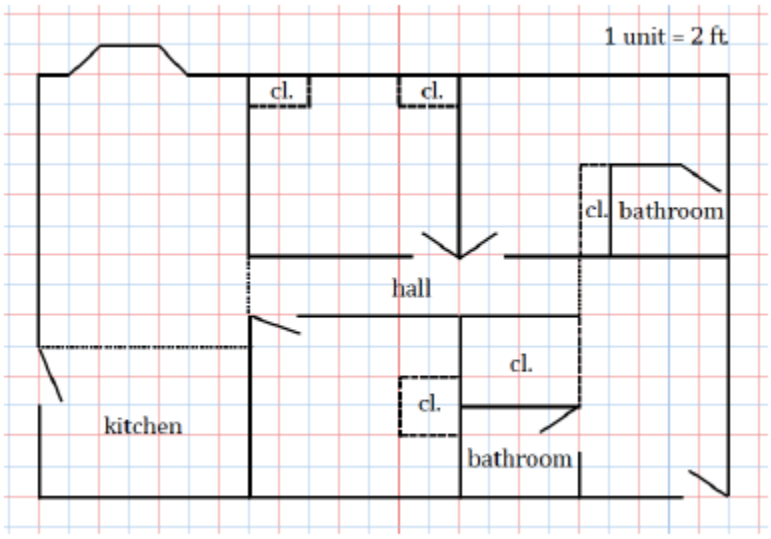

In addition to the kitchen renovation, the Smiths are laying down new carpet. Everything but closets, bathrooms, and the kitchen will have new carpet. How much carpeting must be purchased for the home?

6. Jamie wants to wrap a rectangular sheet of paper completely around cans that are 8 6 in. high and 4 in. in diameter. She can buy a roll of paper that is $8\frac{1}{2}$ in. wide and 60 ft. long. How many cans will this much paper wrap?

Lesson 21 – Mathematical Area Problems

Essential Questions:

Opening Exercise

Patty is interested in expanding her backyard garden. Currently, the garden plot has a length of 4 ft. and a width of 3 ft. a. What is the current area of the garden?	
Patty plans on extending the length of the plot by 3 ft. and the width by 2 ft. b. What will the new dimensions of the garden be? What will the new area of the garden be? c. Draw a diagram that shows the change in dimension and area of Patty's garden as she expands it. The diagram should show the original garden as well as the expanded garden. d. Based on your diagram, can the area of the garden be found in a way other than by multiplying the length by the width?	

e. Based on your diagram, how would the area of the original garden change if only the length increased by 3 ft.? By how much would the area increase?

f. How would the area of the original garden change if only the width increased by 2 ft.? By how much would the area increase?

g. Complete the following table with the numeric expression, area, and increase in area for each change in the dimensions of the garden.

Dimensions of the garden	Numeric expression for the area of the garden	Area of the garden	Increase in area of the garden
Original garden with length of 4 ft. and width of 3 ft.			
The original garden with length extended by 3 ft. and width extended by 2 ft.			
The original garden with only the length extended by 3 ft.			
The original garden with only the width extended by 2 ft.			

h. Will the increase in both the length and width by 3 ft. and 2 ft., respectively, mean that the original area will increase strictly by the areas found in parts (e) and (f)? If the area is increasing by more than the areas found in parts (e) and (f), explain what accounts for the additional increase.

Example 1

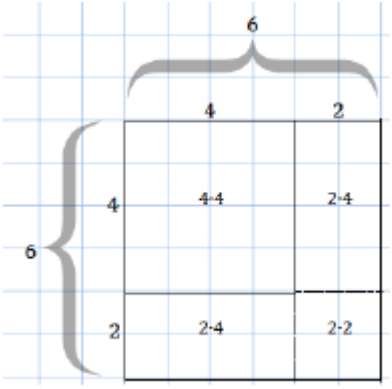

Examine the change in dimension and area of the following square as it increases by 2 units from a side length of 4 units to a new side length of 6 units. Observe the way the area is calculated for the new square. The lengths are given in units, and the areas of the rectangles and squares are given in units^2

a. Based on the example above, draw a diagram for a square with a side length of 3 units that is increasing by 2 units. Show the area calculation for the larger square in the same way as in the example.

b. Draw a diagram for a square with a side length of 5 units that is increased by 3 units. Show the area calculation for the larger square in the same way as in the example.

c.

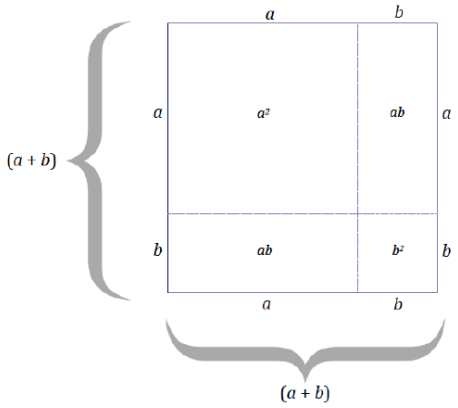

Generalize the pattern for the area calculation of a square that has an increase in dimension. Let the side length of the original square be a units and the increase in length be by b units to the length and width. Use the diagram below to guide your work.

Example 2

Bobby draws a square that is 10 units by 10 units. He increases the length by xx units and the width by 2 units.

a. Draw a diagram that models this scenario.

b. Assume the area of the large rectangle is 156 units2. Find the value of x.

Example 3

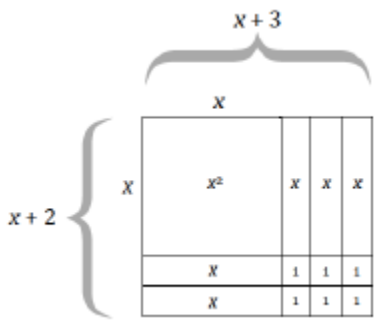

The dimensions of a square with a side length of x units are increased. In this figure, the indicated lengths are given in units, and the indicated areas are given in units2.

What are the dimensions of the large rectangle in the figure?	
Use the expressions in your response from part (a) to write an equation for the area of the large rectangle, where A represents area.	
Use the areas of the sections within the diagram to express the area of the large rectangle.	
What can be concluded from parts (b) and (c)?	
Explain how the expressions (x + 2)(x + 3) & x^2 + 3x + 2x + 6 differ within the context of the area of the figure.	

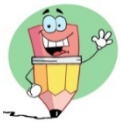

Summary

Lesson 21 - Independent Practice

1.

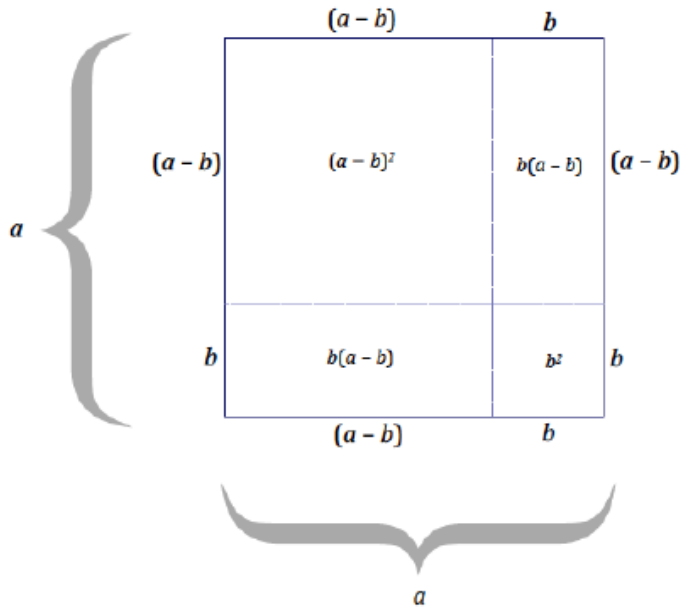

A square with side length a units is decreased by b units in both length and width.

Use the diagram to express $(a-b)^2$ in terms of the other a^2, ab, and b^2 by filling in the blanks below:

$$\begin{aligned}(a-b)^2 &= a^2 - b(a-b) - b(a-b) - b^2\\ &= a^2 - \_\_\_\_ + \_\_\_\_ - \_\_\_\_ + \_\_\_\_ - b^2\\ &= a^2 - 2ab + \_\_\_\_ - b^2\\ &= \_\_\_\_\_\end{aligned}$$

2. In Example 3, part (c), we generalized that (a + b) = $a^2 + 2ab + b^2$. Use these results to evaluate the following expressions by writing 1001=1000+1, etc.

   a. Evaluate 100^2.

   b. Evaluate 1001^2

   c. Evaluate 21^2

3. Use the results of Problem 1 to evaluate $999^2$by writing 999= 1000 – 1.

4.

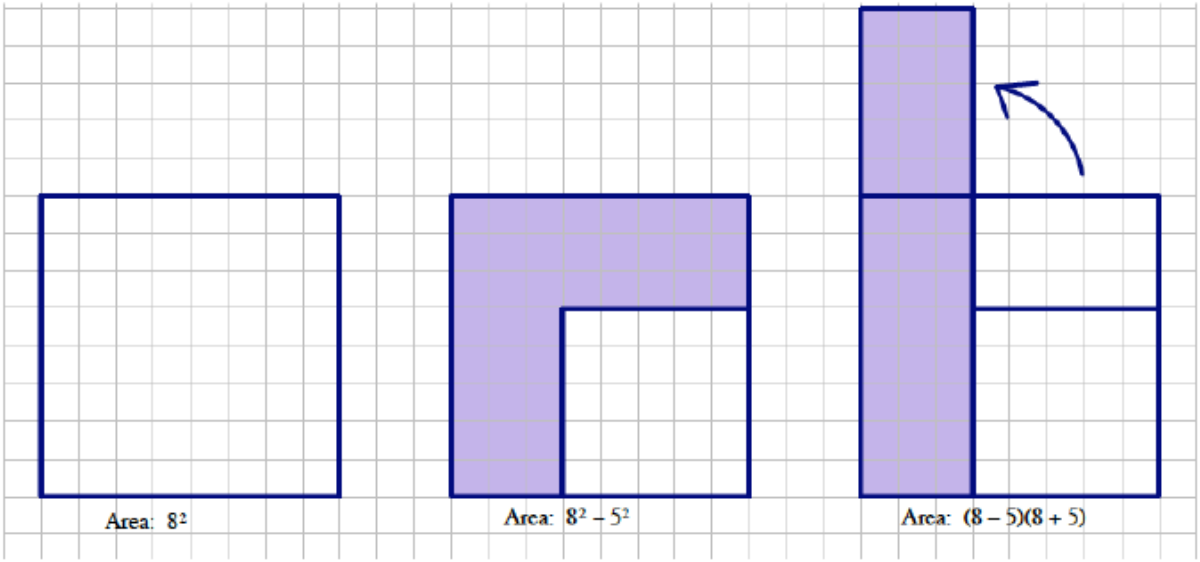

The figures below show that $8^2 - 5^2$ is equal to (8 – 5)(8 + 5).

a. Create a drawing to show $a^2 - b^2 = (a - b)(a + b)$.

b. Use the result in part (a), $a^2 - b^2 = (a - b)(a + b)$, to explain why:
   - 35^2 - $5^2 = (30)(40)$
   - 21^2 - $18^2 = (3)(39)$
   - $104^2 - 63^2 = (41)(167)$

c. Use the fact that 35^2 = (30)(40) = 5^2 = 1225 to create a way to mentally square any two digit number ending in 5.

5. Create an area model for each product. Use the area model to write an equivalent expression that represents the area.

   a. (x+1)(x+4) = $x^2 + x + 4x + 4$

   b. (x + 5) (x + 2) = x^2 + 5x + 2x + 10

   c. Based on the context of the area model, how do the expressions provided in parts (a) and (b) differ from the equivalent expression answers you found for each?

6. Use the distributive property to multiply the following expressions.

   a. (2 + 6)(2 + 4)

   b. (x + 6)(x + 4); draw a figure that models this multiplication problem.

   c. (10 + 7)(10 + 7)

d. $(a + 7)(a + 7)$

e. $(5 - 3)(5 + 3)$

f. $(x - 3)(x + 3)$

Lesson 22 – Area Problems with Circular Regions

Essential Questions:

Example 1

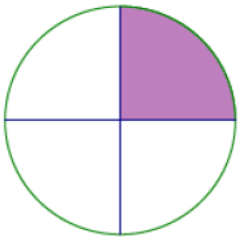

a.The circle above has a diameter of 12 cm. Calculate the area of the shaded region.	
b.Sasha, Barry, and Kyra wrote three different expressions for the area of the shaded region. Describe what each student was thinking about the problem based on their expression. Sasha's expression: $\frac{1}{4}\pi(6^2)$ Barry's expression: $\pi(6^2)$ - $\frac{3}{4}\pi(6^2)$ Kyra's expression:$\frac{1}{2}(\frac{1}{2}\pi(6^2))$	

Exercise 1

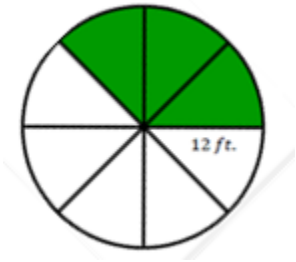

Find the area of the shaded region of the circle to the above.	
Explain how the expression you used represents the area of the shaded region.	

Exercise 2

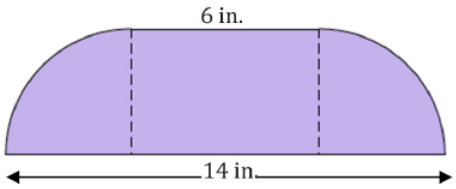

Calculate the area of the figure above that consists of a rectangle and two quarter circles, each with the same radius. Leave your answer in terms of pi.	

Example 2

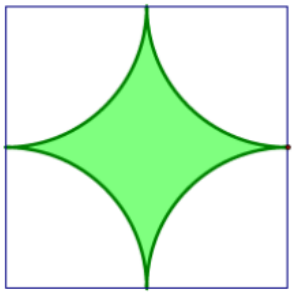

The square in this figure has a side length of 14 inches. The radius of the quarter circle is 7 inches.

14 inches

Estimate the shaded area.	
What is the exact area of the shaded region?	
What is the approximate area using : $\pi \approx \frac{22}{7}$	

Exercise 3

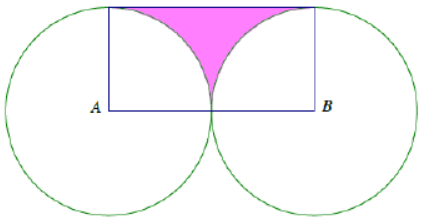

The vertices of A and B of rectangle ABCD are centers of circles each with a radius of 5 inches.

Find the exact area of the shaded region.	
What is the approximate area using : $\pi \approx \frac{22}{7}$	
Find the area to the nearest hundredth using the π key on your calculator.	

Exercise 4

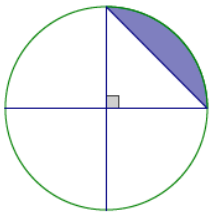

The diameter of the circle is 12 in. Write and explain a numerical expression that represents the area of the shaded region.	

Summary

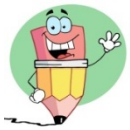

Lesson 22 - Independent Practice

1.

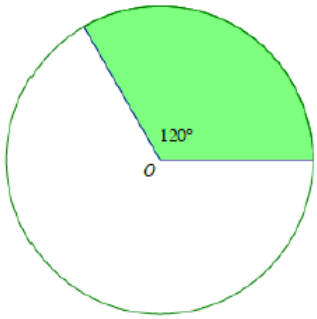

A circle with center O has an area of 96 in^2. Find the area of the shaded region.

Peyton's Solution

$$A = \frac{1}{3}(96)\ \text{in}^2 = 32\ \text{in}^2$$

Monte's Solution

$$A = \frac{96}{120}\ \text{in}^2 = 0.8\ \text{in}^2$$

Which person solved the problem correctly? Explain your reasoning.

2.

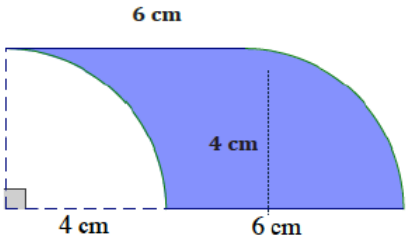

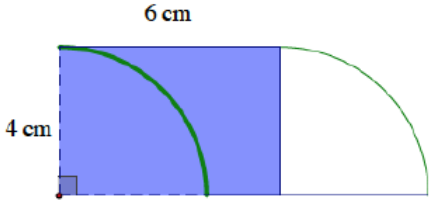

The following region is bounded by the arcs of two quarter circles each with a radius of 4 cm and by line segments 6 cm in length. The region on the right shows a rectangle with dimensions 4 cm by 6 cm. Show that both shaded regions have equal areas.

3.

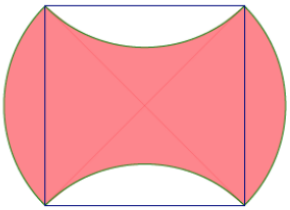

A square is inscribed in a paper disc (i.e., a circular piece of paper) with a radius of 8 cm. The paper disc is red on the front and white on the back. Two edges of the square are folded over. Write and explain a numerical expression that represents the area of the figure. Then, find the area of the figure.

4.

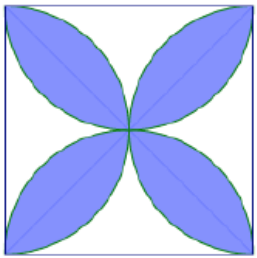

The diameters of four half circles are sides of a square with a side length of 7 cm.

7 cm

a. Find the exact area of the shaded region.

b. What is the approximate area using : $\pi \approx \frac{22}{7}$

c. Find the area using the π button on your calculator and rounding to the nearest thousandth.

5.

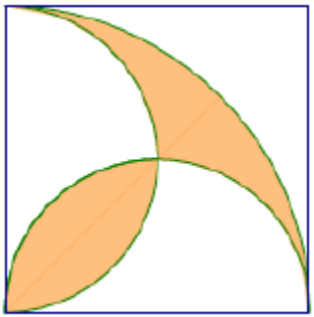

A square with a side length of 14 inches is shown below, along with a quarter circle (with a side of the square as its radius) and two half circles (with diameters that are sides of the square). Write and explain a numerical expression that represents the area of the figure.

14 inches

6.

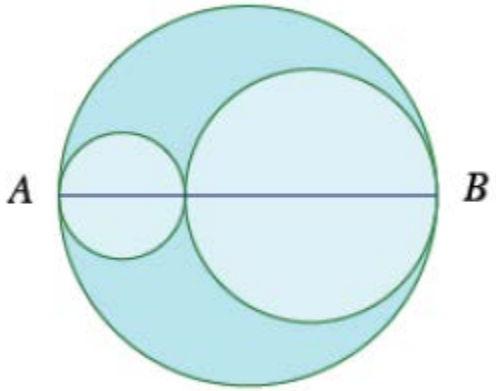

Three circles have centers on segment AB. The diameters of the circles are in the ratio $3:2:1$. If the area of the largest circle is 36 ft^2, find the area inside the largest circle but outside the smaller two circles.

7.

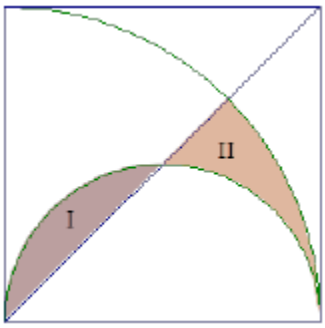

Three circles have centers on segment AB. The diameters of the circles are in the ratio 3:2:1. If the area of the largest circle is 36 ft2, find the area inside the largest circle but outside the smaller two circles.

Lesson 23 – Surface Area

Essential Questions:

Opening Exercise

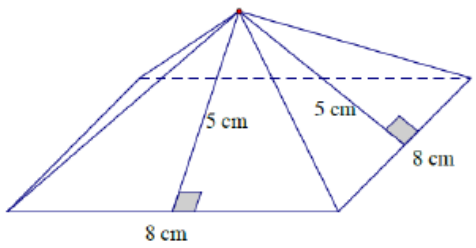

Calculate the surface area of the square pyramid.	

Example 1

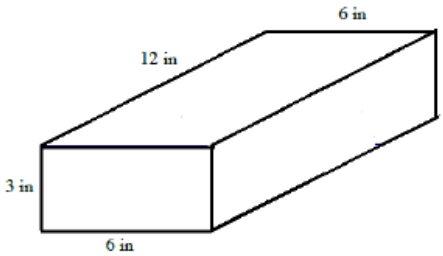

a. Calculate the surface area of the rectangular prism.	

b.

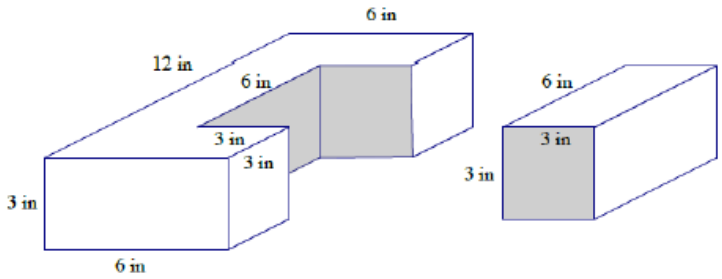

Imagine that a piece of the rectangular prism is removed. Determine the surface area of both pieces.

c. How is the surface area in part (a) related to the surface area in part (b)?

Exercise 1-5

Determine the surface area of the right prisms.

1.

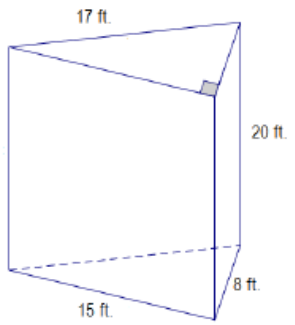

2.

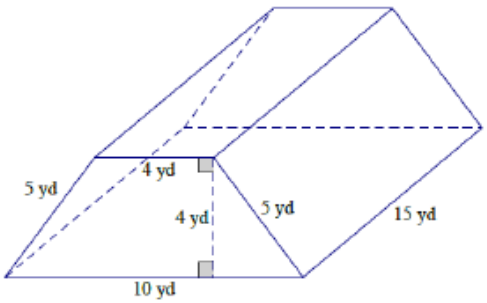

3.

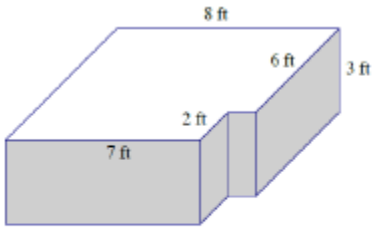

4. 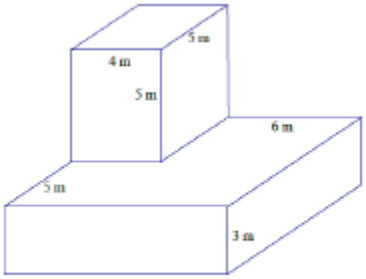	
5. 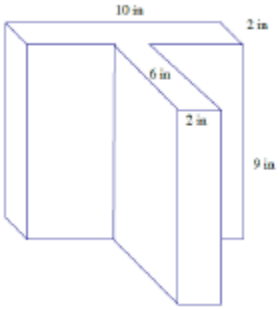	

Summary

Lesson 23 - Independent Practice

Determine the surface area of the figures.

1.

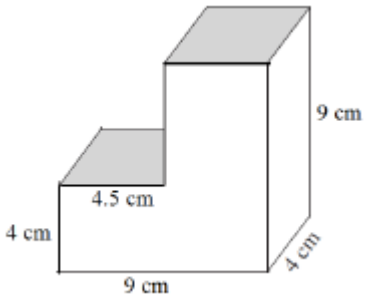

2.

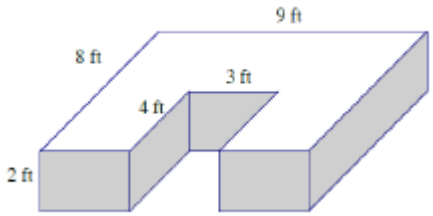

3.

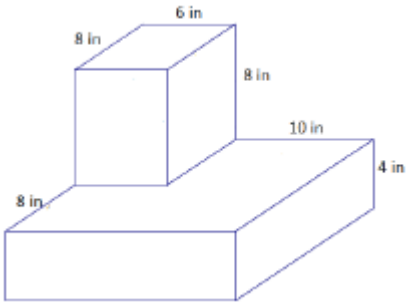

4.

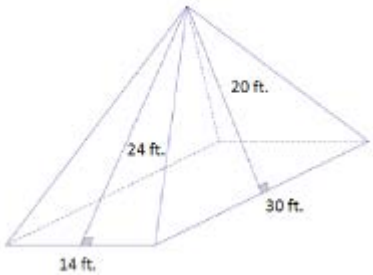

5.

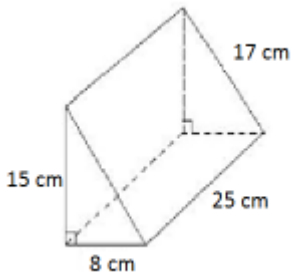

Lesson 24 – Surface Area

Essential Questions:

Example 1

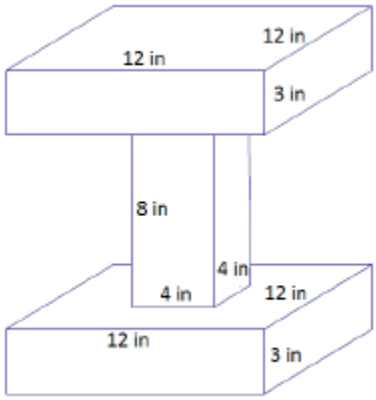

Determine the surface area of the image.	

Example 2

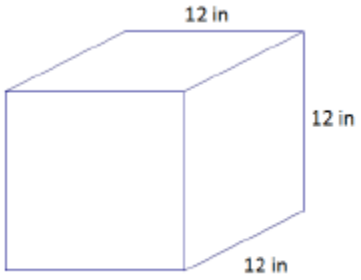

Determine the surface area of the cube.

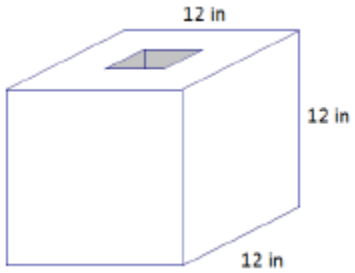

A square hole with a side length of 4 inches is drilled through the cube. Determine the new surface area.

Example 3

A right rectangular pyramid has a square base with a side length of 10 inches. The surface area of the pyramid is 260 in. Find the height of the four lateral triangular faces.	

Exercise 1-8

Determine the surface area of each figure. Assume all faces are rectangles unless it is indicated otherwise.

1. 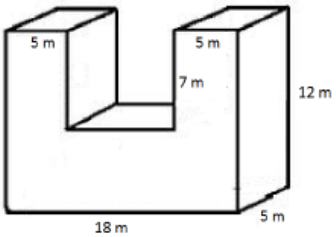	
2. In addition to your calculation, explain how the surface area of the following figure was determined. 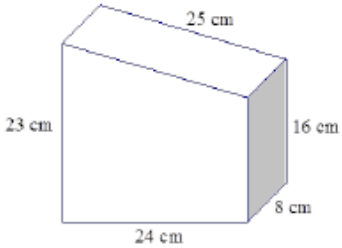	

3.

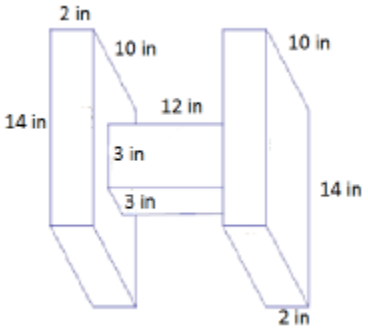

4.

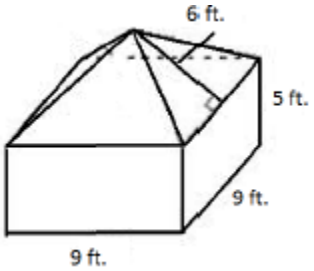

In addition to your calculation, explain how the surface area was determined.

5.

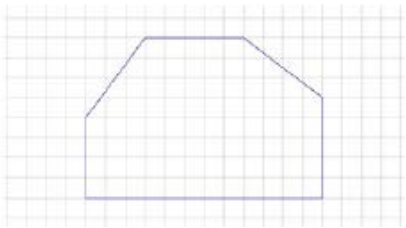

A hexagonal prism has the following base and has a height of 8 units. Determine the surface area of the prism.

6. Determine the surface area of each figure.

a.

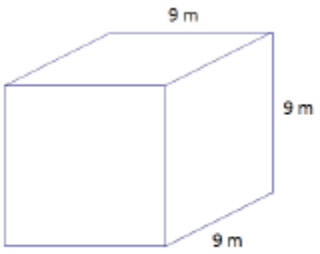

b.

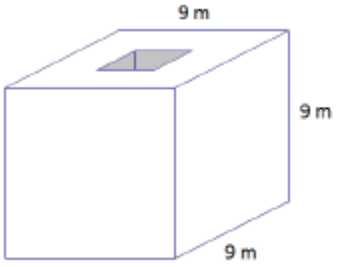

A cube with a square hole with 3 m side lengths has been drilled through the cube.

c.

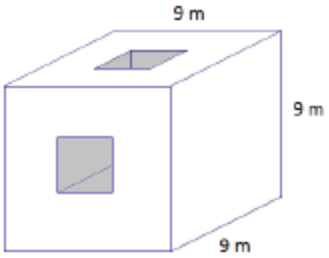

A second square hole with 3 m side lengths has been drilled through the cube.

7. The figure below shows 28 cubes with an edge length of 1 unit. Determine the surface area. 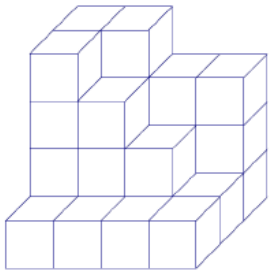	
8. The base rectangle of a right rectangular prism is 4 ft. × 6 ft. The surface area is 288 ft2. Find the height. Let *h* be the height in feet.	

Summary

Lesson 24 - Independent Practice

Determine the surface area of each figure.

1.

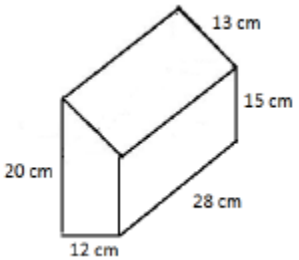

In addition to the calculation of the surface area, describe how you found the surface area.

2.

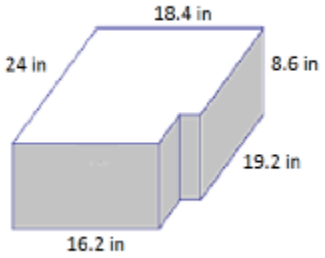

3.

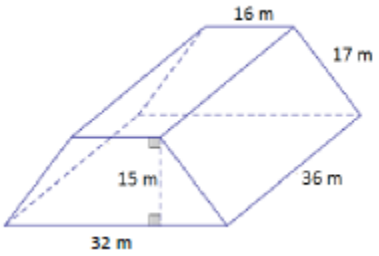

4.

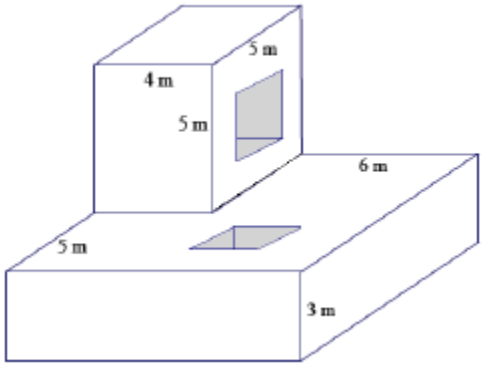

Determine the surface area after two square holes with a side length of 2 m are drilled through the solid figure composed of two rectangular prisms.

5.

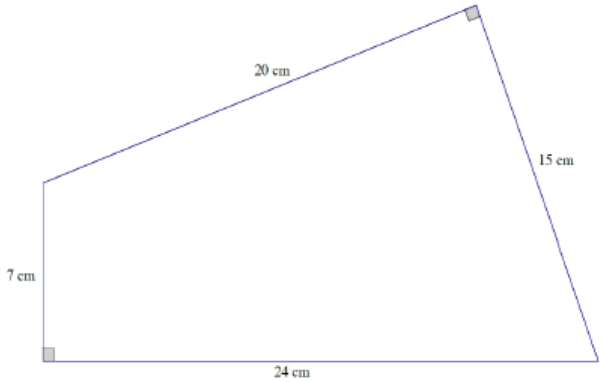

The base of a right prism is shown below. Determine the surface area if the height of the prism is 10 cm. Explain how you determined the surface area.

Lesson 25 – Volume of Right Prisms

Essential Questions:

Opening Exercise:

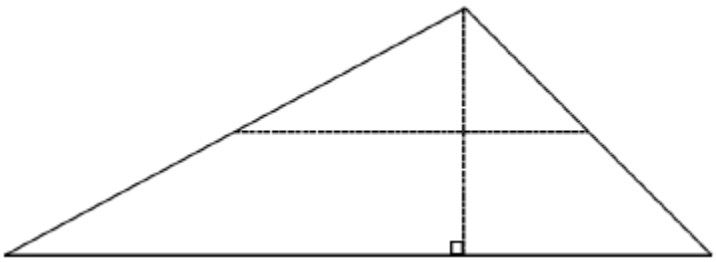

Take your copy of the following figure, and cut it into four pieces along the dotted lines (the vertical line is the altitude, and the horizontal line joins the midpoints of the two sides of the triangle).

Arrange the four pieces so that they fit together to form a rectangle.

If a prism were formed out of each shape, the original triangle, and your newly rearranged rectangle, and both prisms had the same height, would they have the same volume? Discuss with a partner.

Exercise 1

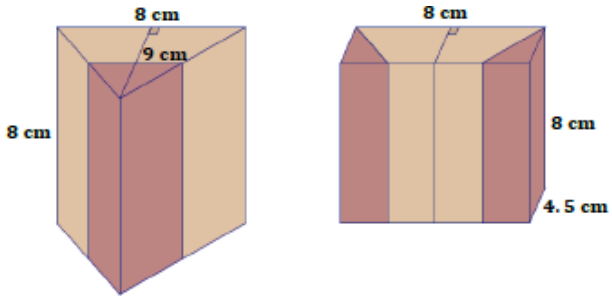

Show that the following figures have equal volumes.

How can it be shown that the prisms will have equal volumes without completing the entire calculation?

Example 1

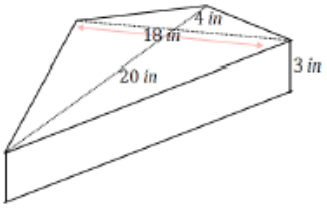

Calculate the volume of the prism.

Example 2

A container is shaped like a right pentagonal prism with an open top. When a cubic foot of water is dumped into the container, the depth of the water is 8 inches. Find the area of the pentagonal base.

Example 3

Two containers are shaped like right triangular prisms, each with the same height. The base area of the larger container is 200% more than the base area of the smaller container. How many times must the smaller container be filled with water and poured into the larger container in order to fill the larger container?

Exercise 2

Two aquariums are shaped like right rectangular prisms. The ratio of the dimensions of the larger aquarium to the dimensions of the smaller aquarium is 3:2.

- Addie says the larger aquarium holds 50% more water than the smaller aquarium.
- Berry says that the larger aquarium holds 150% more water.
- Cathy says that the larger aquarium holds over 200% more water.

Are any of the girls correct? Explain your reasoning.

Summary

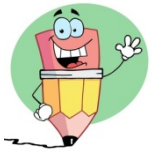

Lesson 25 - Independent Practice

1.

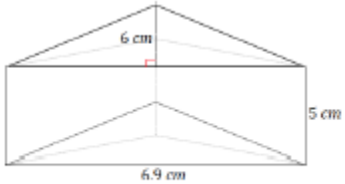

Figure 1

The pieces in Figure 1 are rearranged and put together to form Figure 2.

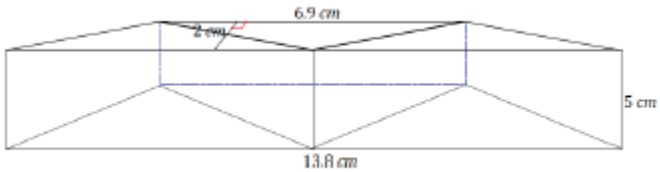

Figure 2

a. Use the information in Figure 1 to determine the volume of the prism.

b. Use the information in Figure 2 to determine the volume of the prism.

c. If we were not told that the pieces of Figure 1 were rearranged to create Figure 2, would it be possible to determine whether the volumes of the prisms were equal without completing the entire calculation for each?

2. Each of two right prism containers is filled with 60 gallons of water. The depth of the water in the first container is 20 inches. The depth of the water in the second container is 30 inches. If the area of the base in the first container is 6 ft2, find the area of the base in the second container. Explain your reasoning.

3. Two containers are shaped like right rectangular prisms. Each has the same height, but the base of the larger container is 50% more in each direction. If the smaller container holds 8 gallons when full, how many gallons does the larger container hold? Explain your reasoning.

4. A right prism container with the base area of 4 ft2 and height of 5 ft. is filled with water until it is 3 ft. deep. If a solid cube with edge length 1 ft. is dropped to the bottom of the container, how much will the water rise?

5. A right prism container with a base area of 10 ft2 and height 9 ft. is filled with water until it is 6 ft. deep. A large boulder is dropped to the bottom of the container, and the water rises to the top completely submerging the boulder and without causing overflow. Find the volume of the boulder.

6. A right prism container with a base area of 8 ft2 and height 6 ft. is filled with water until it is 5 ft. deep. A solid cube is dropped to the bottom of the container, and the water rises to the top. Find the length of the cube.

7. A rectangular swimming pool is 30 feet wide and 50 feet long. The rectangular floor of the swimming pool is 30 feet wide, 3 feet deep at one end, and 10 feet deep at the other.

   a. Sketch the swimming pool as a right prism.

   b. What kind of right prism is the swimming pool?

   c. What is the volume of the swimming pool in cubic feet?

   d. How many gallons will the swimming pool hold if each cubic feet of water is about 7.5 gallons?

8. A milliliter (mL) has a volume of 1 cm3. A 250 mL measuring cup is filled to 200 mL. A small stone is placed in the measuring cup. The stone is completely submerged, and the water level rises to 250mL.

   a. What is the volume of the stone in cm3?

   b. Describe a right rectangular prism that has the same volume as the stone.

Lesson 26 – Volume of Composite Three-Dimensional Objects

Essential Questions:

Example 1

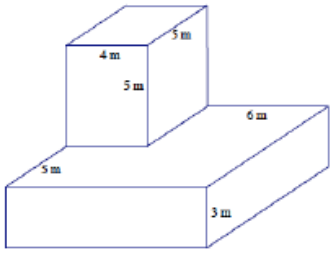

Find the volume of the following three-dimensional object composed of two right rectangular prisms.	

Exercise 1

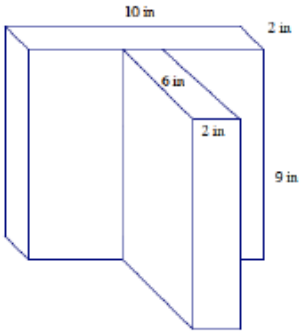

Find the volume of the following three-dimensional figure composed of two right rectangular prisms.	

Exercise 2

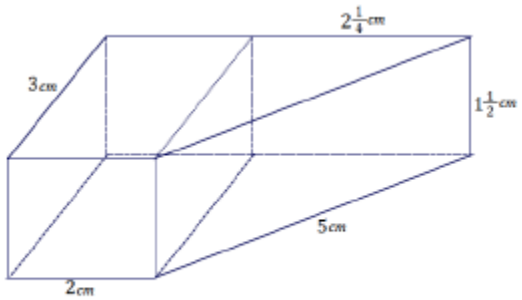

The right trapezoidal prism is composed of a right rectangular prism joined with a right triangular prism. Find the volume of the right trapezoidal prism shown in the diagram using two different strategies.	

Example 2

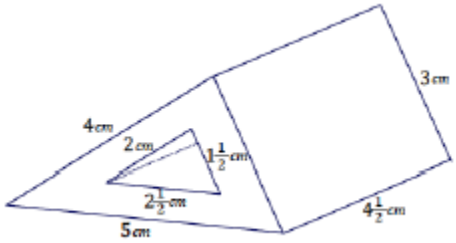

Find the volume of the right prism shown in the diagram whose base is the region between two right triangles. Use two different strategies.	

Example 3

A box with a length of 2 ft., a width of 1.5 ft., and a height of 1.25 ft. contains fragile electronic equipment that is packed inside a larger box with three inches of styrofoam cushioning material on each side (above, below, left side, right side, front, and back).

a. Give the dimensions of the larger box.	
b. Design styrofoam right rectangular prisms that could be placed around the box to provide the cushioning (i.e., give the dimensions and how many of each size are needed).	
c. Find the volume of the styrofoam cushioning material by adding the volumes of the right rectangular prisms in the previous question.	
d. Find the volume of the styrofoam cushioning material by computing the difference between the volume of the larger box and the volume of the smaller box.	

Summary

Lesson 26 - Independent Practice

1.

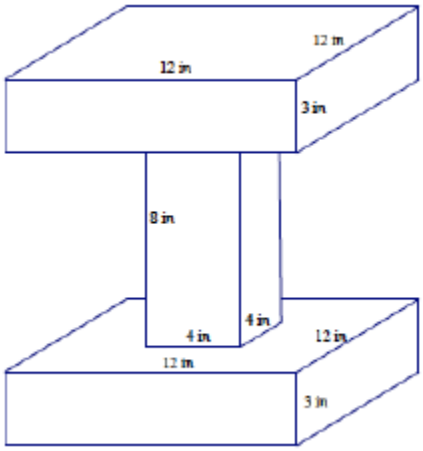

Find the volume of the three-dimensional object composed of right rectangular prisms.

2.

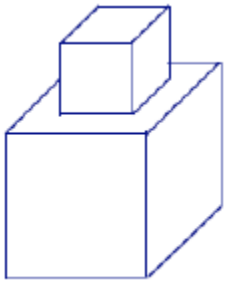

A smaller cube is stacked on top of a larger cube. An edge of the smaller cube measures $\frac{1}{2}$ cm in length, while the larger cube has an edge length three times as long. What is the total volume of the object?

3.

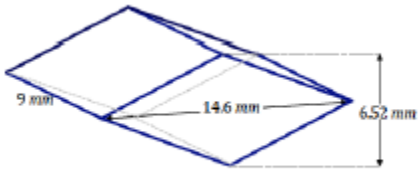

Figure 1

Two students are finding the volume of a prism with a rhombus base but are provided different information regarding the prism. One student receives Figure 1, while the other receives Figure

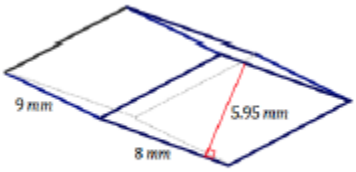

Figure 2

a. Find the expression that represents the volume in each case; show that the volumes are equal.

b. How does each calculation differ in the context of how the prism is viewed?

4.

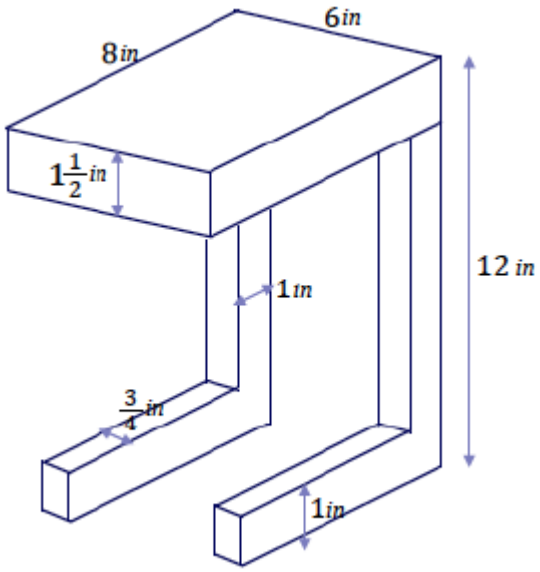

Find the volume of wood needed to construct the following side table composed of right rectangular prisms.

5.

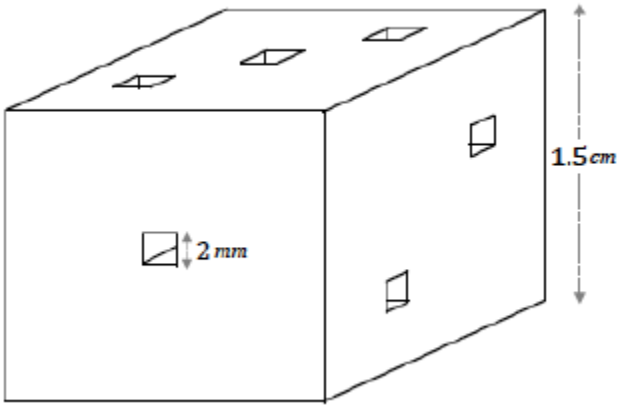

A plastic die (singular for dice) of a game has an edge length of 1.5 cm. Each face of the cube has the number of cubic cutouts as its marker is supposed to indicate (i.e., the face marked 3 has 3 cutouts). What is the volume of the die?

6.

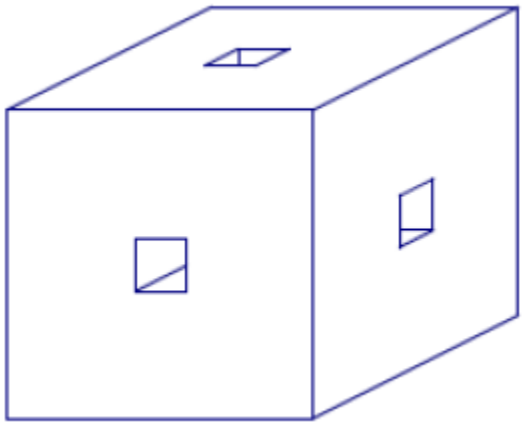

A wooden cube with edge length 6 inches has square holes (holes in the shape of right rectangular prisms) cut through the centers of each of the three sides as shown in the figure. Find the volume of the resulting solid if the square for the holes has an edge length of 1 inch.

7. A right rectangular prism has each of its dimensions (length, width, and height) increased by 50%. By what percent is its volume increased?

8. A solid is created by putting together right rectangular prisms. If each of the side lengths is increase by 40%, by what percent is the volume increased?

Lesson 27- Real World Volume Problems

Essential Questions:

Example 1

A swimming pool holds 10,000 ft3 of water when filled. Jon and Anne want to fill the pool with a garden hose. The garden hose can fill a five-gallon bucket in 30 seconds. If each cubic foot is about 7.5 gallons, find the flow rate of the garden hose in gallons per minute and in cubic feet per minute. About how long will it take to fill the pool with a garden hose? If the hose is turned on Monday morning at 8:00 a.m., approximately when will the pool be filled?	

Example 2

A square pipe (a rectangular prism-shaped pipe) with inside dimensions of 2 in.×2 in. has water flowing through it at the speed of 3 ft/s. The water flows into a pool in the shape of a right triangular prism, with a base in the shape of a right isosceles triangle and with legs that are each 5 feet in length. How long will it take for the water to reach a depth of 4 feet?	

Exercise 1

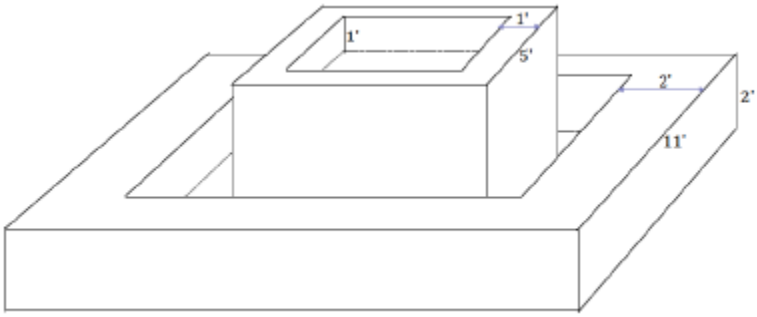

A park fountain is about to be turned on in the spring after having been off all winter long. The fountain flows out of the top level and into the bottom level until both are full, at which point the water is just recycled from top to bottom through an internal pipe. The outer wall of the top level, a right square prism, is five feet in length, the thickness of the stone between outer and inner wall is 1 ft., and the depth is 1 ft. The bottom level, also a right square prism, has an outer wall that is 11 ft. long with a 2 ft. thickness between the outer and inner wall and a depth of 2 ft. Water flows through a 3 in.×3 in. square pipe into the top level of the fountain at a rate of 4 ft/s Approximately how long will it take for both levels of the fountain to fill completely?	

Exercise 2

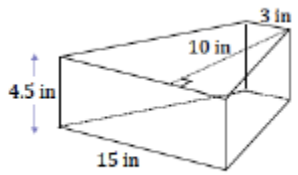

A decorative bathroom faucet has a 3 in.×3 in. square pipe that flows into a basin in the shape of an isosceles trapezoid prism like the one shown in the diagram. If it takes one minute and twenty seconds to fill the basin completely, what is the approximate rate of flow from the faucet in feet per second?	

Summary

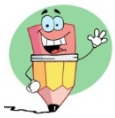

Lesson 26 - Independent Practice

1. Harvey puts a container in the shape of a right rectangular prism under a spot in the roof that is leaking. Rainwater is dripping into the container at an average rate of 12 drops a minute. The container Harvey places under the leak has a length and width of 5 cm and a height of 10 cm. Assuming each raindrop is roughly 1 cm3, approximately how long does Harvey have before the container overflows?

2. A large square pipe has inside dimensions 3 in.×3 in., and a small square pipe has inside dimensions 1 in.×1 in. Water travels through each of the pipes at the same constant speed. If the large pipe can fill a pool in 2 hours, how long will it take the small pipe to fill the same pool?

3. A pool contains 12,000 ft3 of water and needs to be drained. At 8:00 a.m., a pump is turned on that drains water at the rate of 10 ft3 per minute. Two hours later, at 10:00 a.m., a second pump is activated that drains water at the rate of 8 ft3 per minute. At what time will the pool be empty?

4. In the previous problem, if water starts flowing into the pool at noon at the rate of 3 ft3 per minute, how much longer will it take to drain the pool?

5. A pool contains 6,000 ft3 of water. Pump A can drain the pool in 15 hours, Pump B can drain it in 12 hours, and Pump C can drain it in 10 hours. How long will it take all three pumps working together to drain the pool?

6. A 2,000-gallon fish aquarium can be filled by water flowing at a constant rate in 10 hours. When a decorative rock is placed in the aquarium, it can be filled in 9.5 hours. Find the volume of the rock in cubic feet (1 ft3 = 7.48 gal.).