Eureka Math Module 5 – Statistics and Probability

Topic A	
Lesson 1: Chance Experiments	
Lesson 2: Estimating Probabilities by Collecting Data	
Lesson 3: Chance Experiments with Equally Likely Outcomes	
Lesson 4: Probabilities for Chance Experiments with Equally Likely Outcomes	
Lesson 5: Chance Experiments with Outcomes That Are Not Equally Likely	
Lesson 6: Using Tree Diagrams to Represent a Sample Space and to Calculate Probabilities	
Lesson 7: Calculating Probabilities of Compound Events	

Topic B	
Lesson 8: The Difference Between Theoretical and Estimated Probabilities	
Lesson 9: Comparing Estimated Probabilities to Probabilities Predicted by a Model	
Lesson 10: Conducting a Simulation to Estimate the Probability of an Event	
Lesson 11: Conducting a Simulation to Estimate the Probability of an Event	

Topic C	
Lesson 13: Populations, Samples, and Generalizing from a Sample to a Population	
Lesson 14: Selecting a Sample	
Lesson 15: Random Sampling	
Lesson 16: Methods for Selecting a Random Sample	
Lesson 17: Sampling Variability	
Lesson 18: Sampling Variability and the Effect of Sample Size	
Lesson 19: Understanding Variability When Estimating a Population Proportion	
Lesson 20: Estimating a Population Proportion	

Topic D	
Lesson 21: Why Worry About Sampling Variability?	
Lesson 22: Using Sample Data to Compare the Means of Two or More Populations	
Lesson 23: Using Sample Data to Compare the Means of Two or More Populations	

Lesson 1 – Chance Experiments

Essential Questions:

Example 1:

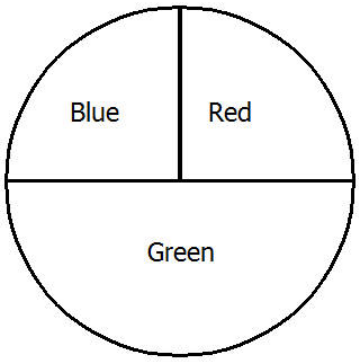

Spinner Game

Suppose you and your friend are about to play a game using the spinner shown here:

Rules of the game:

1. Decide who will go first.
2. Each person picks a color. Both players cannot pick the same color.
3. Each person takes a turn spinning the spinner and recording what color the spinner stops on. The winner is the person whose color is the first to happen 10 times.

Play the game, and remember to record the color the spinner stops on for each spin.

Exercises 1-4

1. Which color was the first to occur 10 times?	
2. Do you think it makes a difference who goes first to pick a color?	
3. Which color would you pick to give you the best chance of winning the game? Why would you pick that color?	
4. Here are three different spinners. On which spinner is the green likely to win, unlikely to win, and equally likely to win?	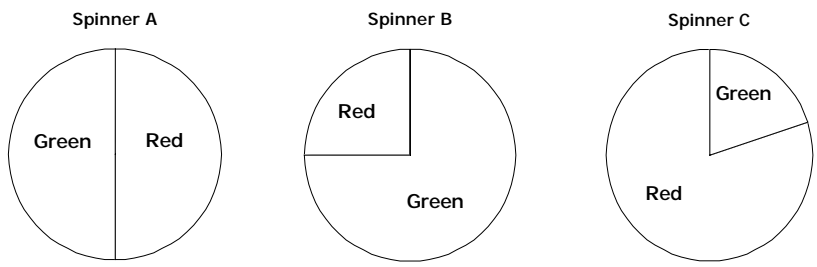

Example 2: What is Probability?

Probability is a measure of how likely it is that an event will happen. A probability is indicated by a number between 0 and 1. Some events are certain to happen, while others are impossible. In most cases, the probability of an event happening is somewhere between certain and impossible.

For example, consider a box that contains only red cubes. If you were to select one cube from the bag, you are certain to pick a red one. We say that an event that is certain to happen has a probability of 1. If we were to reach into the same bag of cubes, it is impossible to select a yellow cube. An impossible event has a probability of 0.

Description	Example	Explanation
Some events are impossible. These events have a probability of 0.	You have a bag with two green cubes, and you select one at random. Selecting a blue cube is an impossible event.	There is no way to select a blue cube if there are no blue cubes in the bag.
Some events are certain. These events have a probability of 1.	You have a bag with two green cubes, and you select one at random. Selecting a green cube is a certain event.	You will always get a green cube if there are only green cubes in the bag.
Some events are classified as equally likely to happen or not to happen. These events have a probability of $\frac{1}{2}$.	You have a bag with one blue cube and one red cube, and you randomly pick one. Selecting a blue cube is equally likely to happen or not to happen.	Since exactly half of the bag is made up of blue cubes and exactly half of the bag is comprised of red cubes, there is a 50/50 chance (equally likely) of selecting a blue cube and a 50/50 chance (equally likely) of NOT selecting a blue cube.
Some events are more likely to happen than not to happen. These events have a probability that is greater than 0.5. These events could be described as *likely* to occur.	If you have a bag that contains eight blue cubes and two red cubes, and you select one at random, it is likely that you will get a blue cube.	Even though it is not certain that you will get a blue cube, a blue cube would be selected most of the time because there are many more blue cubes than red cubes.
Some events are less likely to happen than not to happen. These events have a probability that is less than 0.5. These events could be described as *unlikely* to occur.	If you have a bag that contains eight blue cubes and two red cubes, and you select one at random, it is unlikely that you will get a red cube.	Even though it is not impossible to get a red cube, a red cube would not be selected very often because there are many more blue cubes than red cubes.

Exercises 1-4

1.

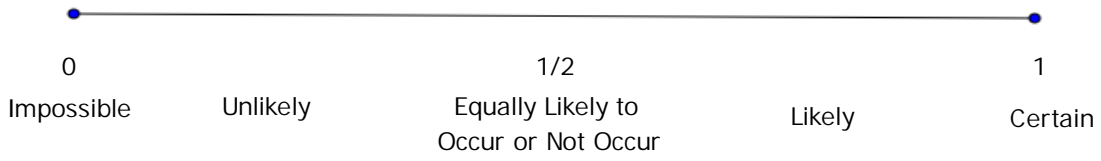

Decide where each event would be located on the scale below. Place the letter for each event on the appropriate place on the probability scale.

Event:

A. You will see a live dinosaur on the way home from school today.

B. A solid rock dropped in the water will sink.

C. A round disk with one side red and the other side yellow will land yellow side up when flipped.

D. A spinner with four equal parts numbered 1-4 will land on the 4 on the next spin.

E. Your full name will be drawn when a full name is selected randomly from a bag containing the full names of all of the students in your class.

F. A red cube will be drawn when a cube is selected from a bag that has five blue cubes and five red cubes.

G. Tomorrow the temperature outside will be –250 degrees.

2. Design a spinner so that the probability of green is 1.	
3. Design a spinner so that the probability of green is 0.	
4. Design a spinner with two outcomes in which it is equally likely to land on the red and green parts.	

Exercises 5-6

An event that is impossible has a probability of 0 and will never occur, no matter how many observations you make. This means that in a long sequence of observations, it will occur 0% of the time. An event that is certain has a probability of 1 and will always occur. This means that in a long sequence of observations, it will occur 100% of the time.

5. What do you think it means for an event to have a probability of $\frac{1}{2}$?	
6. What do you think it means for an event to have a probability of $\frac{1}{4}$?	

Summary

Lesson 1 - Independent Practice

1. Match each spinner below with the words *impossible*, *unlikely*, *equally likely to occur or not occur*, *likely*, and *certain* to describe the chance of the spinner landing on black.

Spinner A:

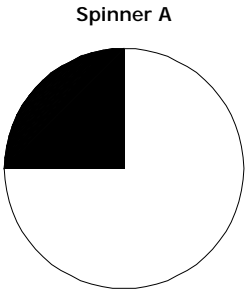

Spinner B:

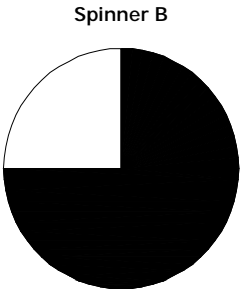

Spinner C:

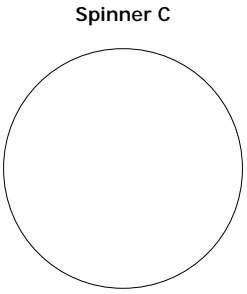

Spinner D:

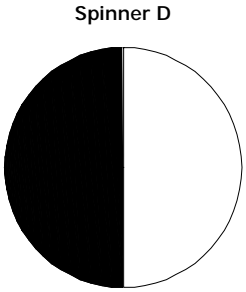

Spinner E:

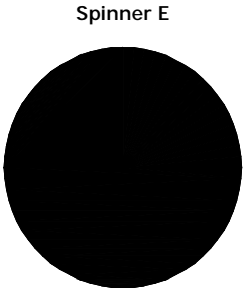

2. Decide if each of the following events is *impossible*, *unlikely*, *equally likely to occur or not occur*, *likely*, or *certain* to occur.
   a. A vowel will be picked when a letter is randomly selected from the word *lieu*.

   b. A vowel will be picked when a letter is randomly selected from the word *math*.

   c. A blue cube will be drawn from a bag containing only five blue and five black cubes.

   d. A red cube will be drawn from a bag of 100 red cubes.

   e. A red cube will be drawn from a bag of 10 red and 90 blue cubes.

3.

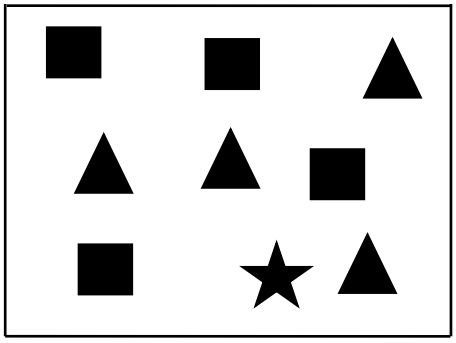

A shape will be randomly drawn from the box shown below. Decide where each event would be located on the probability scale. Then, place the letter for each event on the appropriate location on the probability scale.

Event:

A. A circle is drawn.

B. A square is drawn.

C. A star is drawn.

D. A shape that is not a square is drawn.

Probability Scale

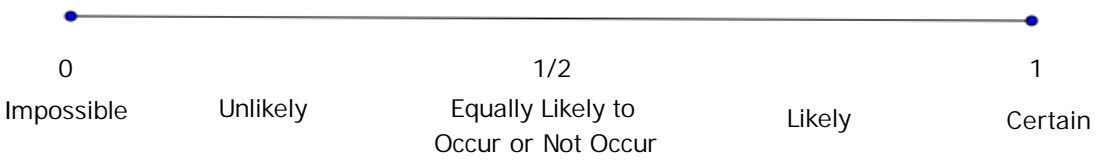

4.

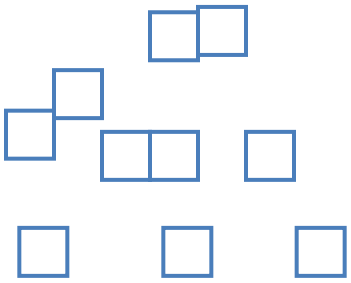

Color the cubes below so that it would be equally likely to choose a blue or yellow cube.

5.

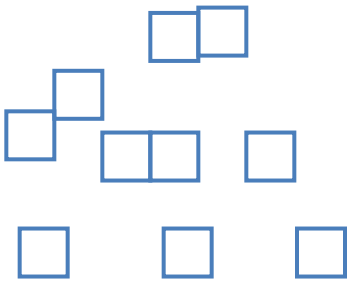

Color the cubes below so that it would be likely but not certain to choose a blue cube from the bag.

6.

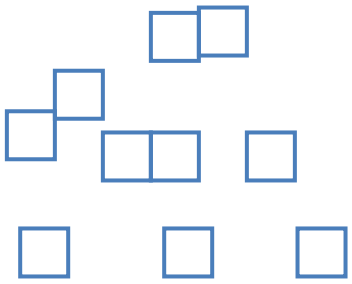

Color the cubes below so that it would be unlikely but not impossible to choose a blue cube from the bag.

7.

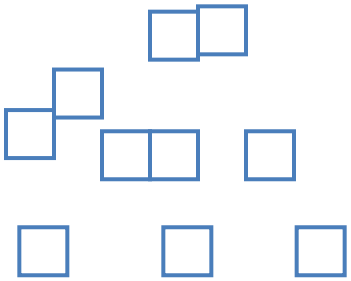

Color the cubes below so that it would be impossible to choose a blue cube from the bag.

Lesson 2 – Estimating Probabilities by Collecting Data

Essential Questions:

Example 1: Carnival Game

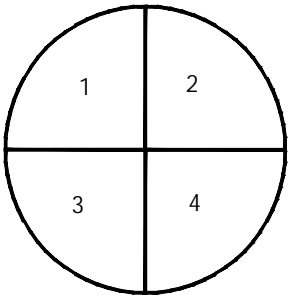

At the school carnival, there is a game in which students spin a large spinner. The spinner has four equal sections numbered 1-4 as shown below. To play the game, a student spins the spinner twice and adds the two numbers that the spinner lands on. If the sum is greater than or equal to 5, the student wins a prize.

Exercises 1–8

You and your partner will play this game 15 times. Record the outcome of each spin in the table below.

Turn	1st Spin Results	2nd Spin Results	Sum
1			
2			
3			
4			
5			
6			
7			
8			
9			
10			
11			
12			
13			
14			
15			

1. Out of the 15 turns, how many times was the sum greater than or equal to 5?	
2. What sum occurred most often?	
3. What sum occurred least often?	
4. If students were to play a lot of games, what proportion of the games would they win? Explain your answer.	
5. Name a sum that would be impossible to get while playing the game.	
6. What event is certain to occur while playing the game?	

When you were spinning the spinner and recording the outcomes, you were performing a *chance experiment*. You can use the results from a chance experiment to estimate the probability of an event. In the example above, you spun the spinner 15 times and counted how many times the sum was greater than or equal to 5. An estimate for the probability of a sum greater than or equal to 5 is

$$P(\text{sum} \geq 5) = \frac{\text{Number of observed occurrences of the event}}{\text{Total number of observations}}.$$

7. Based on your experiment of playing the game, what is your estimate for the probability of getting a sum of 5 or more?	
8. Based on your experiment of playing the game, what is your estimate for the probability of getting a sum of exactly 5?	

Example 2: Animal Crackers

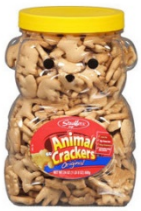

A student brought a very large jar of animal crackers to share with students in class. Rather than count and sort all the different types of crackers, the student randomly chose 20 crackers and found the following counts for the different types of animal crackers. Estimate the probability of selecting a zebra

Lion	2
Camel	1
Monkey	4
Elephant	5
Zebra	3
Penguin	3
Tortoise	2
	Total 20

Exercises 9–15

If a student randomly selected a cracker from a large jar:

9. What is your estimate for the probability of selecting a lion?	

10. What is your estimate for the probability of selecting a monkey?	
11. What is your estimate for the probability of selecting a penguin or a camel?	
12. What is your estimate for the probability of selecting a rabbit?	
13. Is there the same number of each kind of animal cracker in the large jar? Explain your answer.	
14. If the student randomly selected another 20 animal crackers, would the same results occur? Why or why not?	
15. If there are 500 animal crackers in the jar, how many elephants are in the jar? Explain your answer.	

Summary

Lesson 2 - Independent Practice

1.

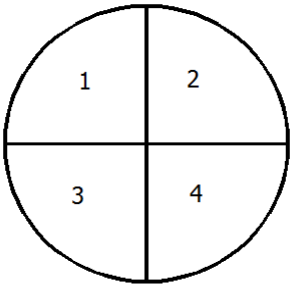

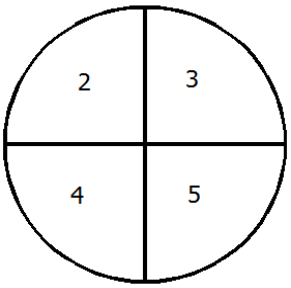

Play a game using the two spinners below. Spin each spinner once, and then multiply the outcomes together. If the result is less than or equal to 8, you win the game. Play the game 15 times, and record your results in the table below. Then, answer the questions that follow.

Turn	1st Spin Results	2nd Spin Results	Product
1			
2			
3			
4			
5			
6			
7			
8			
9			
10			
11			
12			
13			
14			
15			

a. What is your estimate for the probability of getting a product of 8 or less?

b. What is your estimate for the probability of getting a product of more than 8?

c. What is your estimate for the probability of getting a product of exactly 8?

d. What is the most likely product for this game?

e. If you play this game another 15 times, will you get the exact same results? Explain.

2.

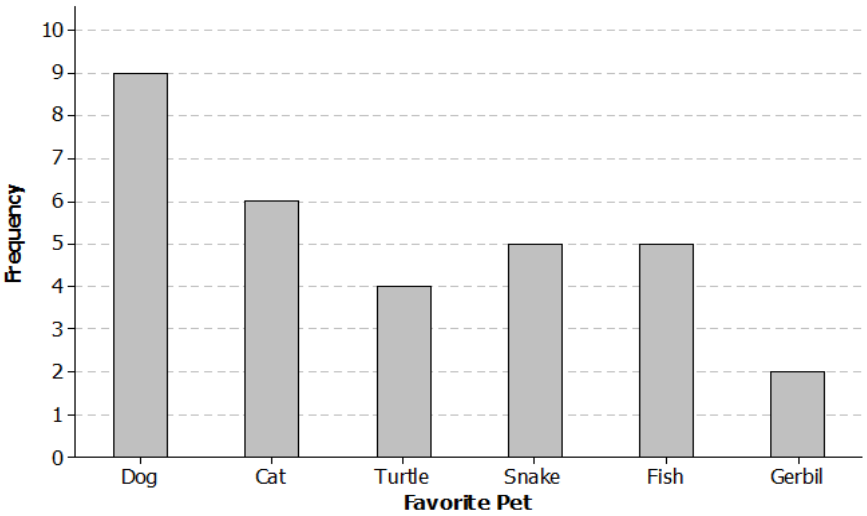

A seventh-grade student surveyed students at her school. She asked them to name their favorite pet. Below is a bar graph showing the results of the survey.

Use the results from the survey to answer the following questions.

a. How many students answered the survey question?

b. How many students said that a snake was their favorite pet?

Now suppose a student will be randomly selected and asked what his favorite pet is.

c. What is your estimate for the probability of that student saying that a dog is his favorite pet?

d. What is your estimate for the probability of that student saying that a gerbil is his favorite pet?

e. What is your estimate for the probability of that student saying that a frog is his favorite pet?

3. A seventh-grade student surveyed 25 students at her school. She asked them how many hours a week they spend playing a sport or game outdoors. The results are listed in the table below.

Number of hours	Tally	Frequency
0	| | |	3
1	| | | |	4
2	~~||||~~	5
3	~~||||~~ | |	7
4	| | |	3
5		0
6	| |	2
7		0
8	|	1

a.

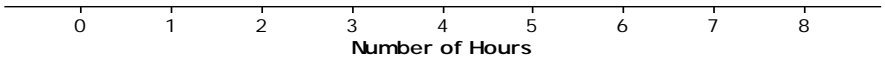

Draw a dot plot of the results.

Suppose a student will be randomly selected.

b. What is your estimate for the probability of that student answering 3 hours?

c. What is your estimate for the probability of that student answering 8 hours?

d. What is your estimate for the probability of that student answering 6 or more hours?

e. What is your estimate for the probability of that student answering 3 or fewer hours?

f. If another 25 students were surveyed do you think they would give the exact same results? Explain your answer.

g. If there are 200 students at the school, what is your estimate for the number of students who would say they play a sport or game outdoors 3 hours per week? Explain your answer.

4. A student played a game using one of the spinners below. The table shows the results of 15 spins. Which spinner did the student use? Give a reason for your answer.

Spin	Results
1	1
2	1
3	2
4	3
5	1
6	2
7	3
8	2
9	2
10	1
11	2
12	2
13	1
14	3
15	1

Spinner A

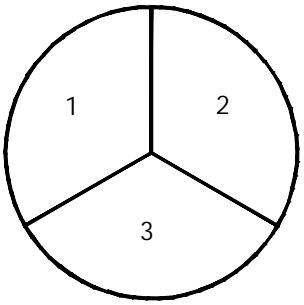

Spinner B

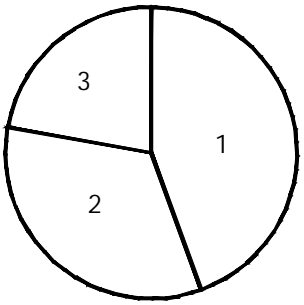

Spinner C

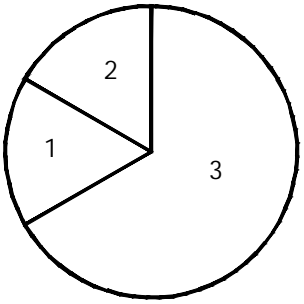

Lesson 3 – Chance Experiments with Equally Likely Outcomes

Essential Questions:

Example 1

Jamal, a seventh grader, wants to design a game that involves tossing paper cups. Jamal tosses a paper cup five times and records the outcome of each toss. An ***outcome*** is the result of a single trial of an experiment.

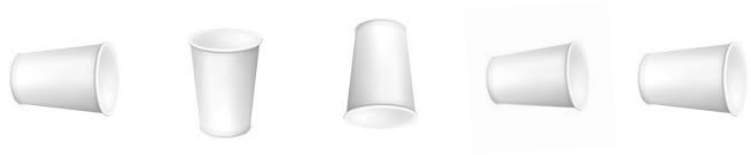

Here are the results of each toss:

Jamal noted that the paper cup could land in one of three ways: on its side, right side up, or upside down. The collection of these three outcomes is called the *sample space* of the experiment. The ***sample space*** of an experiment is the set of all possible outcomes of that experiment.

For example, the sample space when flipping a coin is heads, tails.

The sample space when drawing a colored cube from a bag that has 3 red, 2 blue, 1 yellow, and 4 green cubes is red, blue, yellow, green.

Exercises 1–6

For each of the following chance experiments, list the sample space (i.e., all the possible outcomes).

1. Drawing a colored cube from a bag with 2 green, 1 red, 10 blue, and 3 black.	
2. Tossing an empty soup can to see how it lands.	

3. Shooting a free-throw in a basketball game.	
4. Rolling a number cube with the numbers 1-6 on its faces.	
5. Selecting a letter from the word *probability*.	
6. Spinning the spinner: 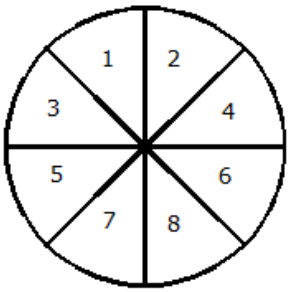	

Example 2: Equally Likely Outcomes

The sample space for the paper cup toss was on its side, right side up, and upside down. Do you think each of these outcomes has the same chance of occurring? If they do, then they are equally likely to occur.

The outcomes of an experiment are equally likely to occur when the probability of each outcome is equal.

Toss the paper cup 30 times and record in a table the results of each toss.

Toss	Outcome
1	
2	
3	
4	
5	
6	
7	
8	
9	
10	
11	
12	
13	
14	
15	
16	
17	
18	
19	
20	
21	
22	
23	
24	
25	
26	
27	
28	
29	
30	

Exercises 7–10

7. Using the results of your experiment, what is your estimate for the probability of a paper cup landing on its side?	
8. Using the results of your experiment, what is your estimate for the probability of a paper cup landing upside down?	
9. Using the results of your experiment, what is your estimate for the probability of a paper cup landing right side up?	
10. Based on your results, do you think the three outcomes are equally likely to occur?	

Exercises 11-12

11.

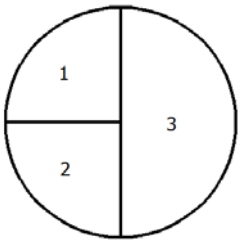

Using the spinner, answer the following questions.

a. Are the events spinning and landing on 1 or 2 equally likely?	
b. Are the events spinning and landing on 2 or 3 equally likely?	
c. How many times do you predict the spinner will land on each section after 100 spins?	
12. Draw a spinner that has 3 sections that are equally likely to occur when the spinner is spun. How many times do you think the spinner will land on each section after 100 spins?	

Summary

Lesson 3 - Independent Practice

1. For each of the following chance experiments, list the sample space (all the possible outcomes).
   a. Rolling a 4-sided die with the numbers 1-4 on the faces of the die.

   b. Selecting a letter from the word *mathematics*.

   c. Selecting a marble from a bag containing 50 black marbles and 45 orange marbles.

   d. Selecting a number from the even numbers from 2-14, inclusive.

   e.

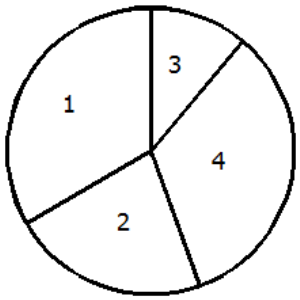

Spinning the spinner below:

2. For each of the following, decide if the two outcomes listed are equally likely to occur. Give a reason for your answer.
   a. Rolling a 1 or a 2 when a 6-sided number cube with the numbers 1-6 on the faces of the cube is rolled.

   b. Selecting the letter *a* or *k* from the word *take*.

   c. Selecting a black or an orange marble from a bag containing 50 black and 45 orange marbles.

   d. Selecting a 4 or an 8 from the even numbers from 2-14, including 2 and 14.

   e.

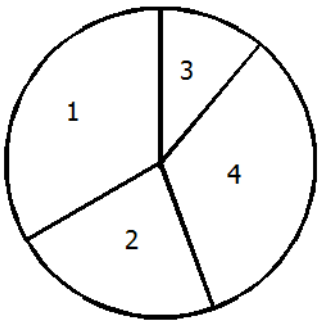

Landing on a 1 or 3 when spinning the spinner below.

3.

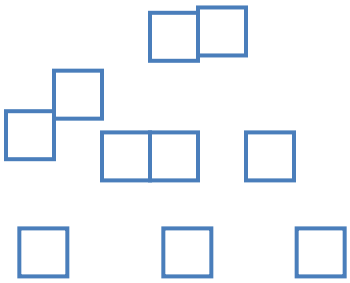

Color the cubes below so that it would be equally likely to choose a blue or yellow cube.

4.

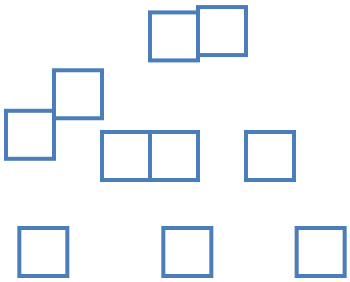

Color the cubes below so that it would be more likely to choose a blue than a yellow cube.

5.

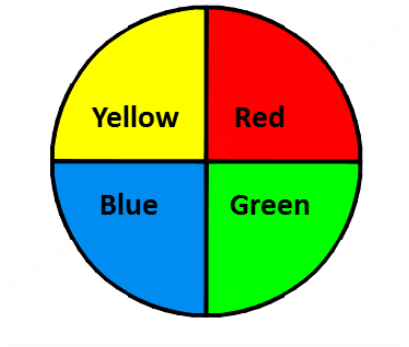

You are playing a game using the spinner below. The game requires that you spin the spinner twice. For example, one outcome could be yellow on 1st spin and red on 2nd spin. List the sample space (all the possible outcomes) for the two spins.

6. List the sample space for the chance experiment of flipping a coin twice.

Lesson 4 – Calculating Probabilities for Chance Experiments with Equally Likely Outcomes

Essential Questions:

Examples: Theoretical Probability

In a previous lesson, you saw that to find an estimate of the probability of an event for a chance experiment you divide

$$P(\text{event}) = \frac{\text{Number of observed occurrences of the event}}{\text{Total number of observations}}.$$

Your teacher has a bag with some cubes colored yellow, green, blue, and red. The cubes are identical except for their color. Your teacher will conduct a chance experiment by randomly drawing a cube with replacement from the bag. Record the outcome of each draw in the table below.

Trial	Outcome
1	
2	
3	
4	
5	
6	
7	
8	
9	
10	
11	
12	
13	
14	
15	
16	
17	
18	
19	
20	

Examples 1-4

1. Based on the 20 trials, estimate for the probability of

a. choosing a yellow cube.	
b. choosing a green cube.	
c. choosing a red cube.	
d. choosing a blue cube.	
2. If there are 40 cubes in the bag, how many cubes of each color are in the bag? Explain.	
3. If your teacher were to randomly draw another 20 cubes one at a time and with replacement from the bag, would you see exactly the same results? Explain.	
4. Find the fraction of each color of cubes in the bag. Yellow Green Red Blue	

Define: *theoretical probability*	
When all the possible outcomes of an experiment are equally likely, the probability of each outcome is	
An event is a collection of outcomes, and when the outcomes are equally likely, the theoretical probability of an event can be expressed as	
The theoretical probability of drawing a blue cube is	
Examples 5-6 5. Is each color equally likely to be chosen? Explain your answer.	
6. How do the theoretical probabilities of choosing each color from Exercise 4 compare to the experimental probabilities you found in Exercise 1?	

Example 7

7. An experiment consisted of flipping a nickel and a dime. The first step in finding the theoretical probability of obtaining a heads on the nickel and a heads on the dime is to list the sample space. For this experiment, the sample space is shown below.

Nickel	Dime
H	H
H	T
T	H
T	T

If the counts are fair, these outcomes are equally likely so the probability of each outcome is _____.

The probability of two heads is _____ or $P(\text{two heads}) =$ _____.

Exercise 1

Consider a chance experiment of rolling a number cube.

a. What is the sample space? List the probability of each outcome in the sample space.	
b. What is the probability of rolling an odd number?	
c. What is the probability of rolling a number less than 5?	

Exercise 2

Consider an experiment of randomly selecting a letter from the word *number*.

d. What is the sample space? List the probability of each outcome in the sample space.	
e. What is the probability of selecting a vowel?	
f. What is the probability of selecting the letter *z*?	

Exercise 3

Consider an experiment of randomly selecting a cube from a bag of 10 cubes.

a. Color the cubes to the right so that the probability of selecting a blue cube is $\frac{1}{2}$.	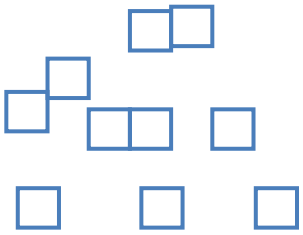
b. Color the cubes to the right so that the probability of selecting a blue cube is $\frac{4}{5}$.	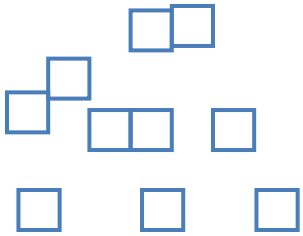

Exercise 4

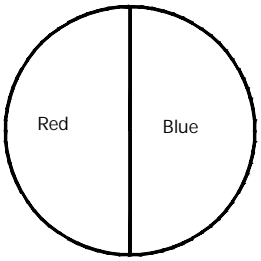

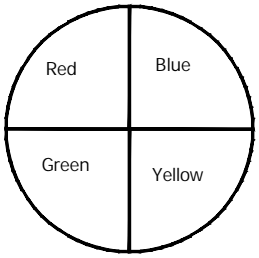

Students are playing a game that requires spinning the two spinners shown below.

c. List the sample space and the probability of each outcome in the sample space	
d. A student wins the game if both spins land on red. What is the probability of winning the game?	

Summary

Lesson 4 - Independent Practice

1. In a seventh grade class of 28 students, there are 16 girls and 12 boys. If one student is randomly chosen to win a prize, what is the probability that a girl is chosen?

2.

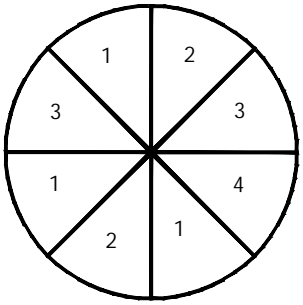

An experiment consists of spinning the spinner once.

   a. Find the probability of landing on a 2.

   b. Find the probability of landing on a 1.

   c. Is landing in each section of the spinner equally likely to occur? Explain.

3.

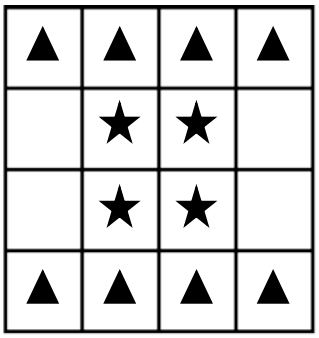

An experiment consists of randomly picking a square section from the board shown below.

   a. Find the probability of choosing a triangle.

   b. Find the probability of choosing a star.

   c. Find the probability of choosing an empty square.

   d. Find the probability of choosing a circle.

4. Seventh graders are playing a game where they randomly select two integers from 0–9, inclusive, to form a two-digit number. The same integer might be selected twice.
   a. List the sample space for this chance experiment. List the probability of each outcome in the sample space.

   b. What is the probability that the number formed is between 90 and 99, inclusive?

   c. What is the probability that the number formed is evenly divisible by 5?

   d. What is the probability that the number formed is a factor of 64?

5. A chance experiment consists of flipping a coin and rolling a number cube with the numbers 1-6 on the faces of the cube.
   a. List the sample space of this chance experiment. List the probability of each outcome in the sample space.

   b. What is the probability of getting a heads on the coin and the number 3 on the number cube?

   c. What is the probability of getting a tails on the coin and an even number on the number cube?

6.

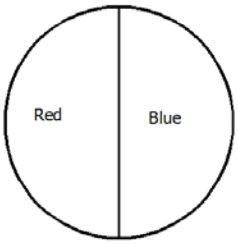

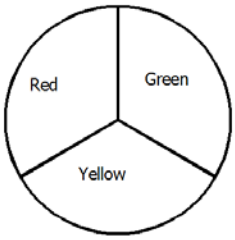

A chance experiment consists of spinning the two spinners below.

a. List the sample space and the probability of each outcome.

b. Find the probability of the event of getting a red on the first spinner and a red on the second spinner.

c. Find the probability of a red on at least one of the spinners.

Lesson 5 – Chance Experiments with Outcomes That Are Not Equally Likely

Essential Questions:

In previous lessons, you learned that when the outcomes in a sample space are equally likely, the probability of an event is the number of outcomes in the event divided by the number of outcomes in the sample space. However, when the outcomes in the sample space are *not* equally likely, we need to take a different approach.

Example 1

When Jenna goes to the farmer's market she usually buys bananas. The number of bananas she might buy and their probabilities are shown in the table.

Number of Bananas	0	1	2	3	4	5
Probability	0.1	0.1	0.1	0.2	0.2	0.3

a. What is the probability that Jenna buys exactly 3 bananas?	
b. What is the probability that Jenna does not buy any bananas?	
c. What is the probability that Jenna buys more than 3 bananas?	
d. What is the probability that Jenna buys at least 3 bananas?	
e. What is the probability that Jenna doesn't buy exactly 3 bananas?	
f. Notice that the sum of the probabilities in the table is	

Exercises 1–2

Jenna's husband, Rick, is concerned about his diet. On any given day, he eats 0, 1, 2, 3, or 4 servings of fruit and vegetables. The probabilities are given in the table below.

Number of Servings of Fruit and Vegetables	0	1	2	3	4
Probability	0.08	0.13	0.28	0.39	0.12

1. On a given day, find the probability that Rick eats:

a. Two servings of fruit and vegetables.	
b. More than two servings of fruit and vegetables.	
c. At least two servings of fruit and vegetables.	
2. Find the probability that Rick does not eat exactly two servings of fruit and vegetables.	

Example 2

Luis works in an office, and the phone rings occasionally. The possible number of phone calls he receives in an afternoon and their probabilities are given in the table below.

Number of Phone Calls	0	1	2	3	4
Probability	$\frac{1}{6}$	$\frac{1}{6}$	$\frac{2}{9}$	$\frac{1}{3}$	$\frac{1}{9}$

a. Find the probability that Luis receives 3 or 4 phone calls.	
b. Find the probability that Luis receives fewer than 2 phone calls.	
c. Find the probability that Luis receives 2 or fewer phone calls.	
d. Find the probability that Luis does not receive 4 phone calls.	

Exercise 3

When Jenna goes to the farmer's market, she also usually buys some broccoli. The possible number of heads of broccoli that she buys and the probabilities are given in the table below.

Number of Heads of Broccoli	0	1	2	3	4
Probability	$\frac{1}{12}$	$\frac{1}{6}$	$\frac{5}{12}$	$\frac{1}{4}$	$\frac{1}{12}$

Find the probability that Jenna a. Buys exactly 3 heads of broccoli.	
b. Does not buy exactly 3 heads of broccoli.	
c. Buys more than 1 head of broccoli.	
d. Buys at least 3 heads of broccoli.	

Exercises 4-7

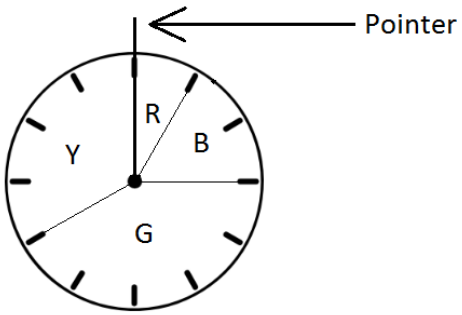

The diagram below shows a spinner designed like the face of a clock. The sectors of the spinner are colored red (R), blue (B), green (G), and yellow (Y).

4. Writing your answers as fractions in lowest terms, find the probability that the pointer stops on the following colors.

a. Red:	
b. Blue:	
c. Green:	
d. Yellow:	
5. Complete the table of probabilities.	

Color	Red	Blue	Green	Yellow
Probability				

6. Find the probability that the pointer stops in either the blue region or the green region.	
7. Find the probability that the pointer does not stop in the green region.	

Summary

Lesson 5 - Independent Practice

1. The Gator Girls are a soccer team. The possible number of goals the Gator Girls will score in a game and their probabilities are shown in the table below.

Number of Goals	0	1	2	3	4
Probability	0.22	0.31	0.33	0.11	0.03

Find the probability that the Gator Girls:

a. Score more than two goals.

b. Score at least two goals.

c. Do not score exactly 3 goals.

2.

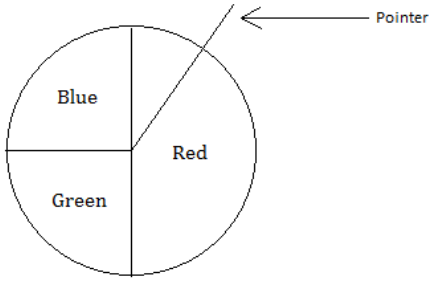

The diagram at the right shows a spinner. The pointer is spun, and the player is awarded a prize according to the color on which the pointer stops.

a. What is the probability that the pointer stops in the red region?

b. Complete the table below showing the probabilities of the three possible results.

Color	Red	Green	Blue
Probability			

c. Find the probability that the pointer stops on green or blue.

d. Find the probability that the pointer does not stop on green.

3. Wayne asked every student in his class how many siblings (brothers and sisters) they had. Survey results are shown in the table below. (Wayne included himself in the results.)

Number of Siblings	0	1	2	3	4
Number of Students	4	5	14	6	3

(Note: The table tells us that 4 students had no siblings, 5 students had one sibling, 14 students had two siblings, and so on.)

a. How many students are there in Wayne's class, including Wayne?

b. What is the probability that a randomly selected student does not have any siblings? Write your answer as a fraction in lowest terms.

c. The table below shows the possible number of siblings and the probabilities of each number. Complete the table by writing the probabilities as fractions in lowest terms.

Number of Siblings	0	1	2	3	4
Probability					

d. Writing your answers as fractions in lowest terms, find the probability that the student

i. Has fewer than two siblings.

ii. Has two or fewer siblings.

iii. Does not have exactly one sibling.

Lesson 6 – Using Tree Diagrams to Represent a Sample Space and to Calculate Probabilities

Essential Questions:

Suppose a girl attends a preschool where the students are studying primary colors. To help teach calendar skills, the teacher has each student maintain a calendar in his or her cubby. For each of the four days that they are covering primary colors in class, students get to place a colored dot on their calendar: blue, yellow, or red. When the four days of the school week have passed (Monday–Thursday), what might the young girl's calendar look like?

One outcome would be four blue dots if the student chose blue each day. But consider that the first day (Monday) could be blue, and the next day (Tuesday) could be yellow, and Wednesday could be blue, and Thursday could be red. Or, maybe Monday and Tuesday could be yellow, Wednesday could be blue, and Thursday could be red. Or, maybe Monday, Tuesday, and Wednesday could be blue, and Thursday could be red, and so on and so forth.

As hard to follow as this seems now, we have only mentioned 3 of the 81 possible outcomes in terms of the four days of colors! Listing the other 78 outcomes would take several pages! Rather than listing outcomes in the manner described above (particularly when the situation has multiple stages, such as the multiple days in the case above), we often use a *tree diagram* to display all possible outcomes visually. Additionally, when the outcomes of each stage are the result of a chance experiment, tree diagrams are helpful for computing probabilities.

Example 1: Two Nights of Games

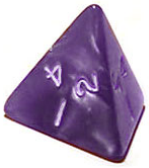

Imagine that a family decides to play a game each night. They all agree to use a tetrahedral die (i.e., a four-sided pyramidal die where each of four possible outcomes is equally likely) each night to randomly determine if they will play a board game (B) or a card game (C). The tree diagram mapping the possible overall outcomes over two consecutive nights will be developed below.

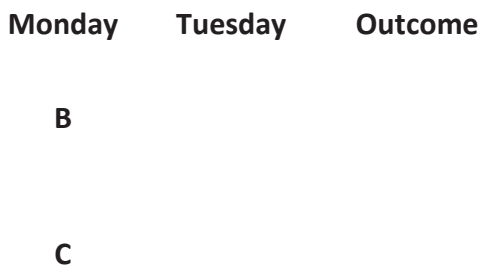

To make a tree diagram, first present all possibilities for the first stage. (In this case, Monday.)

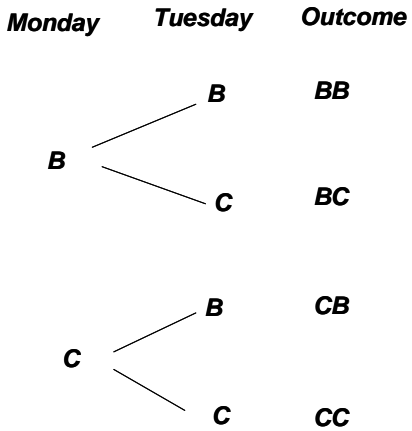

Then, from *each* branch of the first stage, attach all possibilities for the second stage (Tuesday).

Note: If the situation has more than two stages, this process would be repeated until all stages have been presented.

a. If BB represents two straight nights of board games, what does CB represent?	
b. List the outcomes where exactly one board game is played over two days. How many outcomes were there?	

Example 2: Two Nights of Games (with Probabilities)

In the example above, each night's outcome is the result of a chance experiment (rolling the tetrahedral die). Thus, there is a probability associated with each night's outcome.

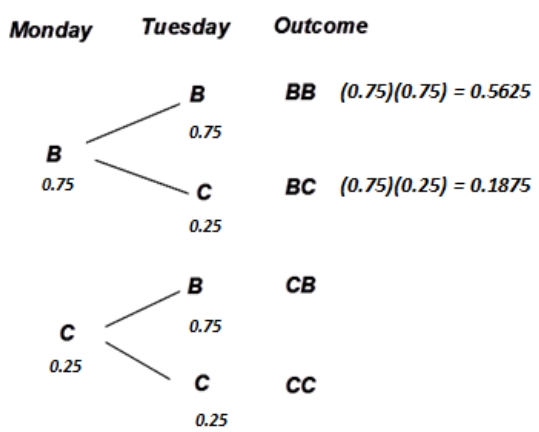

By multiplying the probabilities of the outcomes from each stage, we can obtain the probability for each "branch of the tree." In this case, we can figure out the probability of each of our four outcomes: BB, BC, CB, and CC.

For this family, a card game will be played if the die lands showing a value of 1, and a board game will be played if the die lands showing a value of 2, 3, or 4. This makes the probability of a board game (B) on a given night 0.75.

a. The probabilities for two of the four outcomes are shown. Now, compute the probabilities for the two remaining outcomes.	
b. What is the probability that there will be exactly one night of board games over the two nights?	

Exercises: Two Children

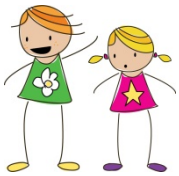

Two friends meet at a grocery store and remark that a neighboring family just welcomed their second child. It turns out that both children in this family are girls, and they are not twins. One of the friends is curious about what the chances are of having 2 girls in a family's first 2 births. Suppose that for each birth the probability of a boy birth is 0.5 and the probability of a girl birth is also 0.5.

1. Draw a tree diagram demonstrating the four possible birth outcomes for a family with 2 children (no twins). Use the symbol B for the outcome of *boy* and G for the outcome of *girl*. Consider the first birth to be the first stage. (Refer to Example 1 if you need help getting started.)	
2. Write in the probabilities of each stage's outcome to the tree diagram you developed above, and determine the probabilities for each of the 4 possible birth outcomes for a family with 2 children (no twins).	
3. What is the probability of a family having 2 girls in this situation? Is that greater than or less than the probability of having exactly 1 girl in 2 births?	

Summary

Lesson 6 - Independent Practice

1. Imagine that a family of three (Alice, Bill, and Chester) plays bingo at home every night. Each night, the chance that any one of the three players will win is $\frac{1}{3}$.

   a. Using A for Alice wins, B for Bill wins, and C for Chester wins, develop a tree diagram that shows the nine possible outcomes for two consecutive nights of play.

   b. Is the probability that “Bill wins both nights" the same as the probability that “Alice wins the first night and Chester wins the second night”? Explain.

2. According to the Washington, D.C. Lottery's website for its Cherry Blossom Doubler instant scratch game, the chance of winning a prize on a given ticket is about 17%. Imagine that a person stops at a convenience store on the way home from work every Monday and Tuesday to buy a Scratcher ticket to play the game.

   a. Develop a tree diagram showing the four possible outcomes of playing over these two days. Call stage 1 "Monday," and use the symbols W for a winning ticket and L for a non-winning ticket.

   b. What is the chance that the player will not win on Monday but will win on Tuesday?

   c. What is the chance that the player will win at least once during the two-day period?

Lesson 7 – Calculating Probabilities of Compound Events

Essential Questions:

A previous lesson introduced *tree diagrams* as an effective method of displaying the possible outcomes of certain multistage chance experiments. Additionally, in such situations, tree diagrams were shown to be helpful for computing probabilities.

In those previous examples, diagrams primarily focused on cases with two stages. However, the basic principles of tree diagrams can apply to situations with more than two stages.

Example 1: Three Nights of Games

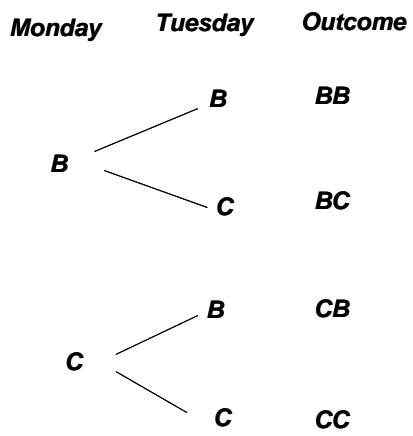

Recall a previous example where a family decides to play a game each night, and they all agree to use a tetrahedral die (a four-sided die in the shape of a pyramid where each of four possible outcomes is equally likely) each night to randomly determine if the game will be a board (B) or a card (C) game. The tree diagram mapping the possible overall outcomes over two consecutive nights was as follows:

But how would the diagram change if you were interested in mapping the possible overall outcomes over three consecutive nights? To accommodate this additional third stage, you would take steps similar to what you did before. You would attach all possibilities for the third stage (Wednesday) to each branch of the previous stage (Tuesday).

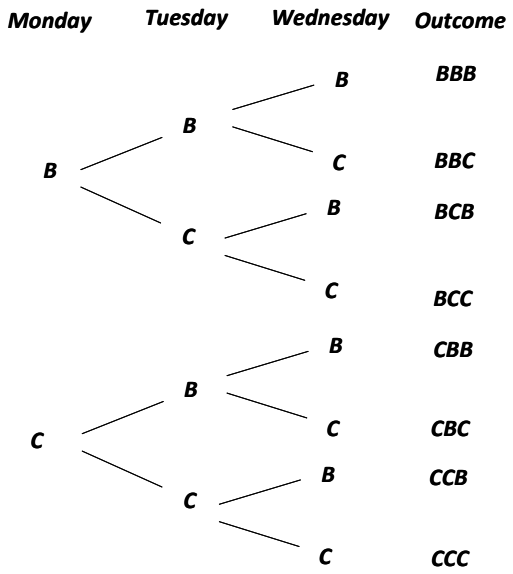

Exercises 1-3 1. If BBB represents three straight nights of board games, what does CBB represent?	
2. List all outcomes where exactly two board games were played over three days. How many outcomes were there?	
3. There are eight possible outcomes representing the three nights. Are the eight outcomes representing the three nights equally likely? Why or why not?	

Example 2: Three Nights of Games (with Probabilities)

In the example above, each night's outcome is the result of a chance experiment (rolling the four-sided die). Thus, there is a probability associated with each night's outcome.

By multiplying the probabilities of the outcomes from each stage, you can obtain the probability for each "branch of the tree." In this case, you can figure out the probability of each of our eight outcomes.

For this family, a card game will be played if the die lands showing a value of 1, and a board game will be played if the die lands showing a value of 2, 3, or 4. This makes the probability of a board game (B) on a given night 0.75.

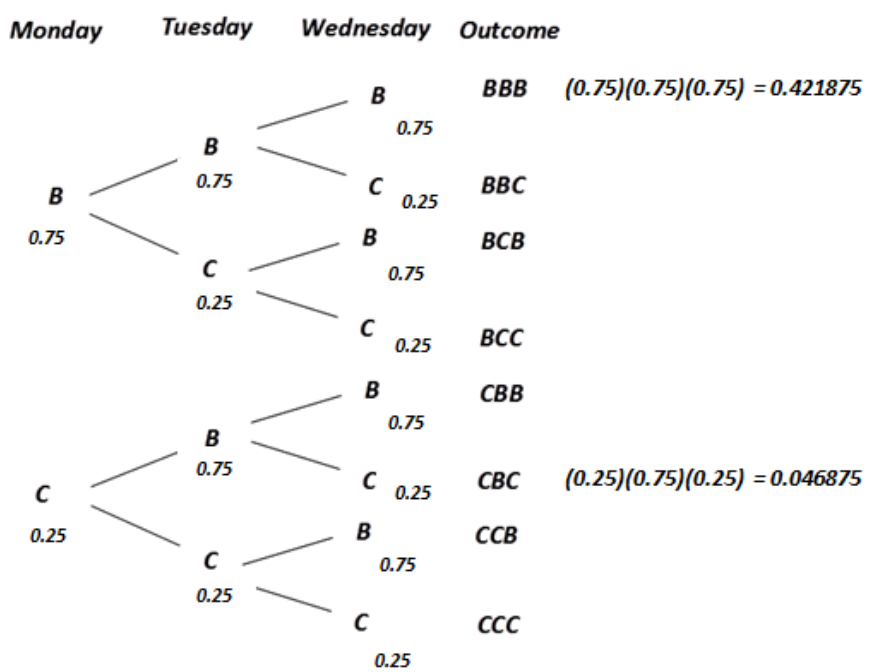

Let's use a tree to examine the probabilities of the outcomes for the three days.

Exercises 4-6 4. Probabilities for two of the eight outcomes are shown. Calculate the approximate probabilities for the remaining six outcomes.	
5. What is the probability that there will be exactly two nights of board games over the three nights?	
6. What is the probability that the family will play at least one night of card games?	

Exercises 7–10: Three Children

A neighboring family just welcomed their third child. It turns out that all 3 of the children in this family are girls, and they are not twins or triplets. Suppose that for each birth the probability of a boy birth is 0.5 and the probability of a girl birth is also 0.5. What are the chances of having 3 girls in a family's first 3 births?

7. Draw a tree diagram showing the eight possible birth outcomes for a family with 3 children (no twins or triplets). Use the symbol B for the outcome of *boy* and G for the outcome of *girl*. Consider the first birth to be the first stage. (Refer to Example 1 if you need help getting started.)	
8. Write in the probabilities of each stage's outcomes in the tree diagram you developed above, and determine the probabilities for each of the eight possible birth outcomes for a family with 3 children (no twins).	

9. What is the probability of a family having 3 girls in this situation? Is that greater than or less than the probability of having exactly 2 girls in 3 births?	
10. What is the probability of a family of 3 children having at least 1 girl?	

Summary

Lesson 7 - Independent Practice

1. According to the Washington, D.C. Lottery's website for its Cherry Blossom Double" instant scratch game, the chance of winning a prize on a given ticket is about 17%. Imagine that a person stops at a convenience store on the way home from work every Monday, Tuesday, and Wednesday to buy a Scratcher ticket and plays the game.

   a. Develop a tree diagram showing the eight possible outcomes of playing over these three days. Call stage one "Monday," and use the symbols W for a winning ticket and L for a non-winning ticket.

   b. What is the probability that the player will not win on Monday but will win on Tuesday and Wednesday?

   c. What is the probability that the player will win at least once during the 3-day period?

2. A survey company is interested in conducting a statewide poll prior to an upcoming election. They are only interested in talking to registered voters.

   Imagine that 55% of the registered voters in the state are male and 45% are female. Also, consider that the distribution of ages may be different for each group. In this state, 30% of male registered voters are age 18–24, 37% are age 25–64, and 33% are 65 or older. 32% of female registered voters are age 18–24, 26% are age 25–64, and 42% are 65 or older.

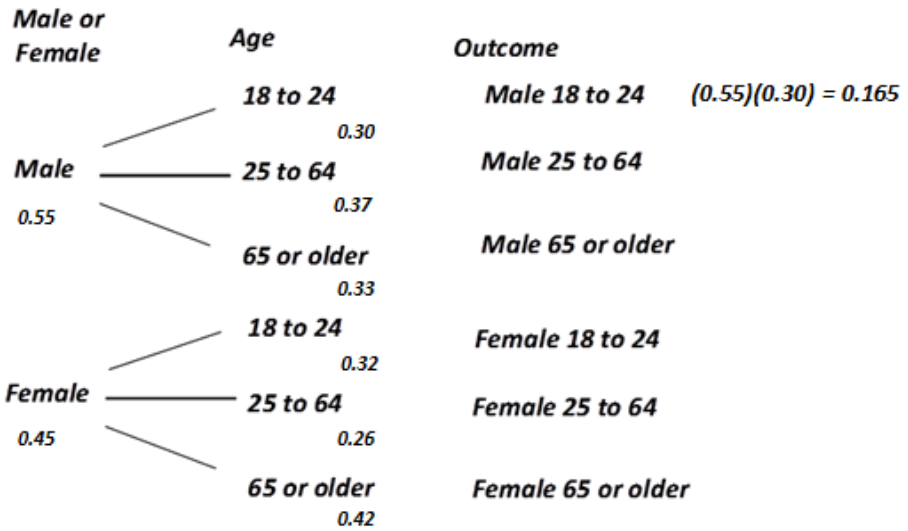

   The following tree diagram describes the distribution of registered voters. The probability of selecting a male registered voter age 18–24 is 0.165.

   a. What is the chance that the polling company will select a registered female voter age 65 or older?

   b. What is the chance that the polling company will select any registered voter age 18–24?

Lesson 8 – The Difference Between Theoretical Probabilities and Estimated Probabilities

Essential Questions:

Did you ever watch the beginning of a Super Bowl game? After the traditional handshakes, a coin is tossed to determine which team gets to kick-off first. Whether or not you are a football fan, the toss of a fair coin is often used to make decisions between two groups.

Examples 1-9: Why a Coin?

Coins were discussed in previous lessons of this module. What is special about a coin? In most cases, a coin has two different sides: a head side (heads) and a tail side (tails). The sample space for tossing a coin is {heads, tails}. If each outcome has an equal chance of occurring when the coin is tossed, then the probability of getting heads is $\frac{1}{2}$, or 0.5. The probability of getting tails is also 0.5. Note that the sum of these probabilities is 1.

The probabilities formed using the sample space and what we know about coins are called the theoretical probabilities. Using observed relative frequencies is another method to estimate the probabilities of heads or tails. A relative frequency is the proportion derived from the number of the observed outcomes of an event divided by the total number of outcomes. Recall from earlier lessons that a relative frequency can be expressed as a fraction, a decimal, or a percent. Is the estimate of a probability from this method close to the theoretical probability? The following example investigates how relative frequencies can be used to estimate probabilities.

Beth tosses a coin 10 times and records her results. Here are the results from the 10 tosses:

Toss	1	2	3	4	5	6	7	8	9	10
Result	H	H	T	H	H	H	T	T	T	H

The total number of heads divided by the total number of tosses is the relative frequency of heads. It is the proportion of the time that heads occurred on these tosses. The total number of tails divided by the total number of tosses is the relative frequency of tails.

1. Beth started to complete the following table as a way to investigate the relative frequencies. For each outcome, the total number of tosses increased. The total number of heads or tails observed so far depends on the outcome of the current toss. Complete this table for the 10 tosses recorded above.

Toss	Outcome	Total number of heads so far	Relative frequency of heads so far (to the nearest hundredth)	Total number of tails so far	Relative frequency of tails so far (to the nearest hundredth)
1	H	1	$\frac{1}{1} = 1$	0	$\frac{0}{1} = 0$
2	H	2	$\frac{2}{2} = 1$	0	$\frac{0}{2} = 0$
3	T	2	$\frac{2}{3} \approx 0.67$	1	$\frac{1}{3} \approx 0.33$
4					
5					
6					
7					
8					
9					
10					

2. What is the sum of the relative frequency of heads and the relative frequency of tails for each row of the table?

3.

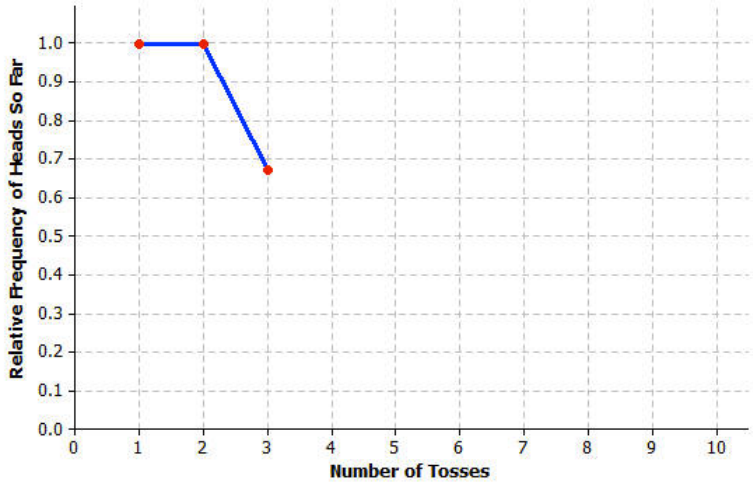

Beth's results can also be displayed using a graph. From the table above, complete the graph below using the values of relative frequency of heads so far.

4. Beth continued tossing the coin and recording results for a total of 40 tosses. Here are the results of the next 30 tosses:

Toss	11	12	13	14	15	16	17	18	19	20
Result	T	H	T	H	T	H	H	T	H	T

Toss	21	22	23	24	25	26	27	28	29	30
Result	H	T	T	H	T	T	T	T	H	T

Toss	31	32	33	34	35	36	37	38	39	40
Result	H	T	H	T	H	T	H	H	T	T

As the number of tosses increases, the relative frequency of heads changes. Complete the following table for the 40 coin tosses:

Number of tosses	**Total number of heads so far**	**Relative frequency of heads so far (to the nearest hundredth)**
1		
5		
10		
15		
20		
25		
30		
35		
40		

5. From the table above, complete the graph to the right using the relative frequency of heads so far for the total number of tosses of 1, 5, 10, 15, 20, 25, 30, 35, and 40.	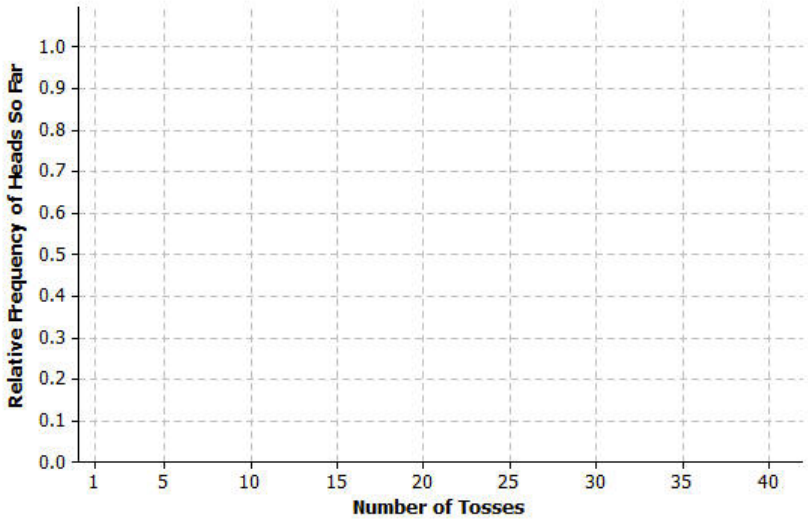
6. What do you notice about the changes in the relative frequency of the number of heads so far as the number of tosses increases?	
7. If you tossed the coin 100 times, what do you think the relative frequency of heads would be? Explain your answer.	
8. Based on the graph and the relative frequencies, what would you estimate the probability of getting heads to be? Explain your answer.	

9. How close is your estimate in Example 8 to the theoretical probability of 0.5? Would the estimate of this probability have been as good if Beth had only tossed the coin a few times instead of 40?	
The value you gave in Example 8 is an estimate of the theoretical probability and is called	

Exercises 1–8

Beth received nine more pennies. She securely taped them together to form a small stack. The top penny of her stack showed heads, and the bottom penny showed tails. If Beth tosses the stack, what outcomes could she observe?

1. Beth wanted to determine the probability of getting heads when she tosses the stack. Do you think this probability is the same as the probability of getting heads with just one coin? Explain your answer.	

2. Make a sturdy stack of 10 pennies in which one end of the stack has a penny showing heads and the other end tails. Make sure the pennies are taped securely, or you may have a mess when you toss the stack. Toss the stack to observe possible outcomes.

a. What is the sample space for tossing a stack of 10 pennies taped together?	
b. Do you think the probability of each outcome of the sample space is equal? Explain your answer.	

3. Record the results of 10 tosses. Complete the following table of the relative frequencies of heads for your 10 tosses:

Toss	1	2	3	4	5	6	7	8	9	10
Result										
Relative frequency of heads so far										

4. Based on the value of the relative frequencies of heads so far, what would you estimate the probability of getting heads to be?	

5. Toss the stack of 10 pennies another 20 times. Complete the following table:

Toss	11	12	13	14	15	16	17	18	19	20
Result										

Toss	21	22	23	24	25	26	27	28	29	30
Result										

6. Summarize the relative frequency of heads so far by completing the following table:

Number of tosses	**Total number of heads so far**	**Relative frequency of heads so far (to the nearest hundredth)**
1		
5		
10		
15		
20		
25		
30		

7. Based on the relative frequencies for the 30 tosses, what is your estimate of the probability of getting heads? Can you compare this estimate to a theoretical probability like you did in the first example? Explain your answer.

8. Create another stack of pennies. Consider creating a stack using 5 pennies, 15 pennies or 20 pennies taped together in the same way. Again, make sure the pennies are taped securely!

   Toss the stack you made 30 times and record the outcome for each toss.

Toss	1	2	3	4	5	6	7	8	9	10
Result										

Toss	11	12	13	14	15	16	17	18	19	20
Result										

Toss	21	22	23	24	25	26	27	28	29	30
Result										

Summary

Lesson 8 - Independent Practice

1. If you created a stack of 15 pennies taped together, do you think the probability of getting a heads on a toss of the stack would be different than for a stack of 10 pennies? Explain your answer.

2. If you created a stack of 20 pennies taped together, what do you think the probability of getting a heads on a toss of the stack would be? Explain your answer.

3. Based on your work in this lesson, complete the following table of the relative frequencies of heads for the stack you created:

Number of tosses	Total number of heads so far	Relative frequency of heads so far (to the nearest hundredth)
1		
5		
10		
15		
20		
25		
30		

4. What is your estimate of the probability that your stack of pennies will land heads up when tossed? Explain your answer.

5. Is there a theoretical probability you could use to compare to the estimated probability? Explain you answer.

Lesson 9 – Comparing Estimated Probabilities to Probabilities Predicted by a Model

Essential Questions:

Exploratory Challenge: Game Show—Picking Blue!

Imagine, for a moment, the following situation: You and your classmates are contestants on a quiz show called *Picking Blue!* There are two bags in front of you, Bag A and Bag B. Each bag contains red and blue chips. You are told that one of the bags has exactly the same number of blue chips as red chips. But you are told nothing about the ratio of blue to red chips in the other bag.

Each student in your class will be asked to select either Bag A or Bag B. Starting with Bag A, a chip is randomly selected from the bag. If a blue chip is drawn, all of the students in your class who selected Bag A win a Blue Token. The chip is put back in the bag. After mixing up the chips in the bag, another chip is randomly selected from the bag. If the chip is blue, the students who picked Bag A win another Blue Token. After the chip is placed back into the bag, the process continues until a red chip is picked. When a red chip is picked, the game moves to Bag B. A chip from the Bag B is then randomly selected. If it is blue, all of the students who selected Bag B win a Blue Token. But if the chip is red, the game is over. Just like for Bag A, if the chip is blue, the process repeats until a red chip is picked from the bag. When the game is over, the students with the greatest number of Blue Tokens are considered the winning team.

Without any information about the bags, you would probably select a bag simply by guessing. But surprisingly, the show's producers are going to allow you to do some research before you select a bag. For the next 20 minutes, you can pull a chip from either one of the two bags, look at the chip, and then put the chip back in the bag. You can repeat this process as many times as you want within the 20 minutes. At the end of 20 minutes, you must make your final decision and select which of the bags you want to use in the game.

Getting Started

Assume that the producers of the show do not want to give away a lot of their Blue Tokens. As a result, if one bag has the same number of red and blue chips, do you think the other bag would have more, or fewer, blue chips than red chips? Explain your answer.

Planning the Research

Your teacher will provide you with two bags labeled 'A' and 'B.' You have 20 minutes to experiment with pulling chips one at a time from the bags. After you examine a chip, you must put it back in the bag. Remember, no peeking in the bags as that will disqualify you from the game. You can pick chips from just one bag, or you can pick chips from one bag and then the other bag.

Use the results from 20 minutes of research to determine which bag you will choose for the game.

Provide a description outlining how you will carry out your research:

Carrying Out the Research

Share your plan with your teacher. Your teacher will verify whether your plan is within the rules of the quiz show. Approving your plan does not mean, however, that your teacher is indicating that your research method offers the most accurate way to determine which bag to select. If your teacher approves your research, carry out your plan as outlined. Record the results from your research, as directed by your teacher.

Playing the Game

After the research has been conducted, the competition begins. First, your teacher will shake up Bag A. A chip is selected. If the chip is blue, all students who selected Bag A win an imaginary blue token. The chip is put back in the bag, and the process continues. When a red chip is picked from Bag A, students selecting Bag A have completed the competition. Your teacher will now shake up Bag B. A chip is selected. If it is blue, all students who selected Bag B win an imaginary blue token. The process continues until a red chip is picked. At that point, the game is over.

How many blue tokens did you win?

Examining Your Results

At the end of the game, your teacher will open the bags and reveal how many blue and red chips were in each bag. Answer the questions that follow. After you have answered these questions, discuss them with your class.

1. Before you played the game, what were you trying to learn about the bags from your research?	
2. What did you expect to happen when you pulled chips from the bag with the same number of blue and red chips? Did the bag that you thought had the same number of blue and red chips yield the results you expected?	
3. How confident were you in predicting which bag had the same number of blue and red chips? Explain.	
4. What bag did you select to use in the competition and why?	
5. If you were the show's producers, how would you make up the second bag? (Remember, one bag has the same number of red and blue chips.)	
6. If you picked a chip from Bag 'B' 100 times and found that you picked each color exactly 50 times, would you know for sure that bag B was the one with equal numbers of each color?	

Summary

Lesson 9 - Independent Practice

Jerry and Michael played a game similar to *Picking Blue!*. The following results are from their research using the same two bags:

Jerry's research:

	Number of red chips picked	**Number of blue chips picked**
Bag A	2	8
Bag B	3	7

Michael's research:

	Number of red chips picked	**Number of blue chips picked**
Bag A	28	12
Bag B	22	18

1. If all you knew about the bags were the results of Jerry's research, which bag would you select for the game? Explain your answer.

2. If all you knew about the bags were the results of Michael's research, which bag would you select for the game? Explain your answer.

3. Does Jerry's research or Michael's research give you a better indication of the make-up of the blue and red chips in each bag? Explain why you selected this research.

4. Assume there are 12 chips in each bag. Use either Jerry's or Michael's research to estimate the number of red and blue chips in each bag. Then, explain how you made your estimates.

Bag A	**Bag B**
Number of red chips:	Number of red chips:
Number of blue chips:	Number of blue chips:

5. In a different game of *Picking Blue!*, two bags each contain red, blue, green, and yellow chips. One bag contains the same number of red, blue, green, and yellow chips. In the second bag, half of the chips are blue. Describe a plan for determining which bag has more blue chips than any of the other colors.

Lesson 10 – Conducting a Simulation to Estimate the Probability of an Event

Essential Questions:

In previous lessons, you estimated probabilities of events by collecting data empirically or by establishing a theoretical probability model. There are real problems for which those methods may be difficult or not practical to use. Simulation is a procedure that will allow you to answer questions about real problems by running experiments that closely resemble the real situation.

It is often important to know the probabilities of real-life events that may not have known theoretical probabilities. Scientists, engineers, and mathematicians design simulations to answer questions that involve topics such as diseases, water flow, climate changes, or functions of an engine. Results from the simulations are used to estimate probabilities that help researchers understand problems and provide possible solutions to these problems.

Example 1: Families

How likely is it that a family with three children has all boys or all girls?

Let's assume that a child is equally likely to be a boy or a girl. Instead of observing the result of actual births, a toss of a fair coin could be used to simulate a birth. If the toss results in heads (H), then we could say a boy was born; if the toss results in tails (T), then we could say a girl was born. If the coin is fair (i.e., heads and tails are equally likely), then getting a boy or a girl is equally likely.

Exercises 1–2

Suppose that a family has three children. To simulate the genders of the three children, the coin or number cube or a card would need to be used three times, once for each child. For example, three tosses of the coin resulted in HHT, representing a family with two boys and one girl. Note that HTH and THH also represent two boys and one girl.

1. Suppose that when a prime number (P) is rolled on the number cube, it simulates a boy birth, and a non-prime (N) simulates a girl birth. Using such a number cube, list the outcomes that would simulate a boy birth, and those that simulate a girl birth. Are the boy and girl birth outcomes equally likely?	
2. Suppose that one card is drawn from a regular deck of cards. A red card (R) simulates a boy birth, and a black card (B) simulates a girl birth. Describe how a family of three children could be simulated.	

Example 2

Simulation provides an estimate for the probability that a family of three children would have three boys or three girls by performing three tosses of a fair coin many times. Each sequence of three tosses is called a trial. If a trial results in either HHH or TTT, then the trial represents all boys or all girls, which is the event that we are interested in. These trials would be called a *success*. If a trial results in any other order of H's and T's, then it is called a *failure*.

The estimate for the probability that a family has either three boys or three girls based on the simulation is the number of successes divided by the number of trials. Suppose 100 trials are performed, and that in those 100 trials, 28 resulted in either HHH or TTT. Then, the estimated probability that a family of three children has either three boys or three girls would be $\frac{28}{100} = 0.28$.

Exercises 3–5

Use the following outcomes of 50 trials of tossing a fair coin three times per trial. Use H to represent a boy birth and T to represent a girl birth.

HHT	HTH	HHH	TTH	THT	THT	HTT	HHH	TTH	HHH
HHT	TTT	HHT	TTH	HHH	HTH	THH	TTT	THT	THT
THT	HHH	THH	HTT	HTH	TTT	HTT	HHH	TTH	THT
THH	HHT	TTT	TTH	HTT	THH	HTT	HTH	TTT	HHH
HTH	HTH	THT	TTH	TTT	HHT	HHT	THT	TTT	HTT

3. Find an estimate of the probability that a family with three children will have exactly one girl using the following outcomes of 50 trials of tossing a fair coin three times per trial.	

4. Perform a simulation of 50 trials by rolling a fair number cube in order to find an estimate of the probability that a family with three children will have exactly one girl.

a. Specify what outcomes of one roll of a fair number cube will represent a boy and what outcomes will represent a girl.	
b. Simulate 50 trials, keeping in mind that one trial requires three rolls of the number cube. List the results of your 50 trials.	
c. Calculate the estimated probability.	

5. Calculate the theoretical probability that a family with three children will have exactly one girl. a. List the possible outcomes for a family with three children. For example, one possible outcome is BBB (all three children are boys).	
b. Assume that having a boy and having a girl are equally likely. Calculate the theoretical probability that a family with three children will have exactly one girl.	
c. Compare it to the estimated probabilities found in parts (a) and (b) above.	

Example 3: Basketball Player

Suppose that, on average, a basketball player makes about three out of every four foul shots. In other words, she has a 75% chance of making each foul shot she takes. Since a coin toss produces equally likely outcomes, it could not be used in a simulation for this problem.

Instead, a number cube could be used by specifying that the numbers 1, 2, or 3 represent a hit, the number 4 represents a miss, and the numbers 5 and 6 would be ignored. Based on the following 50 trials of rolling a fair number cube, find an estimate of the probability that she makes five or six of the six foul shots she takes.

441323	342124	442123	422313	441243
124144	333434	243122	232323	224341
121411	321341	111422	114232	414411
344221	222442	343123	122111	322131
131224	213344	321241	311214	241131
143143	243224	323443	324243	214322
214411	423221	311423	142141	411312
343214	123131	242124	141132	343122
121142	321442	121423	443431	214433
331113	311313	211411	433434	323314

Summary

Lesson 10 - Independent Practice

1.

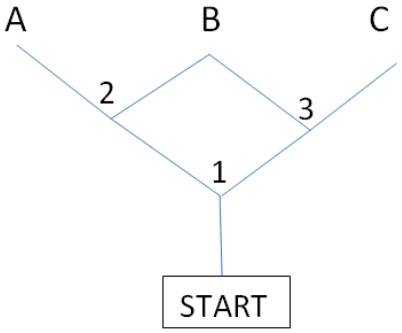

A mouse is placed at the start of the maze shown below. If it reaches station B, it is given a reward. At each point where the mouse has to decide which direction to go, assume that it is equally likely to go in either direction. At each decision point 1, 2, 3, it must decide whether to go left (L) or right (R). It cannot go backwards.

a. Create a theoretical model of probabilities for the mouse to arrive at terminal points A, B, and C.

i. List the possible paths of a sample space for the paths the mouse can take. For example, if the mouse goes left at decision point 1, and then right at decision point 2, then the path would be denoted LR.

ii. Are the paths in your sample space equally likely? Explain.

iii. What are the theoretical probabilities that a mouse reaches terminal points A, B, and C? Explain.

b. Based on the following set of simulated paths, estimate the probabilities that the mouse arrives at points A, B, and C.

RR	RR	RL	LL	LR	RL	LR	LL	LR	RR
LR	RL	LR	RR	RL	LR	RR	LL	RL	RL
LL	LR	LR	LL	RR	RR	RL	LL	RR	LR
RR	LR	RR	LR	LR	LL	LR	RL	RL	LL

c. How do the simulated probabilities in part (b) compare to the theoretical probabilities of part (a)?

2.

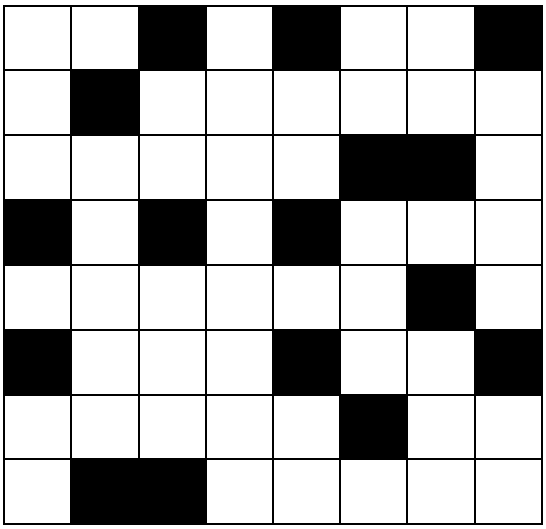

Suppose that a dartboard is made up of the 8 x 8 grid of squares shown below. Also, suppose that when a dart is thrown, it is equally likely to land on any one of the 64 squares. A point is won if the dart lands on one of the 16 black squares. Zero points are earned if the dart lands in a white square.

a. For one throw of a dart, what is the probability of winning a point? Note that a point is won if the dart lands on a black square.

b. Lin wants to use a number cube to simulate the result of one dart. She suggests that 1 on the number cube could represent a win. Getting 2, 3, or 4 could represent no point scored. She says that she would ignore getting a 5 or 6. Is Lin's suggestion for a simulation appropriate? Explain why you would use it, or if not, how you would change it.

c. Suppose a game consists of throwing a dart three times. A trial consists of three rolls of the number cube. Based on Lin's suggestion in part (b) and the following simulated rolls, estimate the probability of scoring two points in three darts.

324	332	411	322	124
224	221	241	111	223
321	332	112	433	412
443	322	424	412	433
144	322	421	414	111
242	244	222	331	224
113	223	333	414	212
431	233	314	212	241
421	222	222	112	113
212	413	341	442	324

d. The theoretical probability model for winning 0, 1, 2, and 3 points in three throws of the dart as described in this problem is

i. Winning 0 points has a probability of 0.42;

ii. Winning 1 point has a probability of 0.42;

iii. Winning 2 points has a probability of 0.14;

iv. Winning 3 points has a probability of 0.02.

Use the simulated rolls in part (c) to build a model of winning 0, 1, 2, and 3 points, and compare it to the theoretical model.

Lesson 11 – Conducting a Simulation to Estimate the Probability of an Event

Essential Questions:

Examples 1-2: Simulation

In the last lesson, we used coins, number cubes, and cards to carry out simulations. Another option is putting identical pieces of paper or colored disks into a container, mixing them thoroughly, and then choosing one.

For example, if a basketball player typically makes five out of eight foul shots, then a colored disk could be used to simulate a foul shot. A green disk could represent a made shot, and a red disk could represent a miss. You could put five green and three red disks in a container, mix them, and then choose one to represent a foul shot. If the color of the disk is green, then the shot is made. If the color of the disk is red, then the shot is missed. This procedure simulates one foul shot.

1. Using colored disks, describe how one at-bat could be simulated for a baseball player who has a batting average of 0.300. Note that a batting average of 0.300 means the player gets a hit (on average) three times out of every ten times at bat. Be sure to state clearly what a color represents.	
2. Using colored disks, describe how one at-bat could be simulated for a player who has a batting average of 0.273. Note that a batting average of 0.273 means that on average, the player gets 273 hits out of 1,000 at-bats.	

Example 3: Using Random Number Tables

Why is using colored disks not practical for the situation described in Example 2? Another way to carry out a simulation is to use a random number table, or a random number generator. In a random number table, the digits 0, 1, 2, 3, 4, 5, 6, 7, 8, and 9 occur equally often in the long run. Pages and pages of random numbers can be found online.

For example, here are three lines of random numbers. The space after every five digits is only for ease of reading. Ignore the spaces when using the table.

25256	65205	72597	00562	12683	90674	78923	96568	32177	33855
76635	92290	88864	72794	14333	79019	05943	77510	74051	87238
07895	86481	94036	12749	24005	80718	13144	66934	54730	77140

To use the random number table to simulate an at-bat for the 0.273 hitter in Exercise 2, you could use a three-digit number to represent one at bat. The three-digit numbers from 000-272 could represent a hit, and the three-digit numbers from 273-999 could represent a non-hit. Using the random numbers above and starting at the beginning of the first line, the first three-digit random number is 252, which is between 000 and 272, so that simulated at-bat is a hit. The next three-digit random number is 566, which is a non-hit.

Continuing on the first line of the random numbers above, what would the hit/non-hit outcomes be for the next six at-bats? Be sure to state the random number and whether it simulates a hit or non-hit.	

Example 4: Baseball Player

A batter typically gets to bat four times in a ballgame. Consider the 0.273 hitter from the previous example. Use the following steps (and the random numbers shown above) to estimate that player's probability of getting at least three hits (three or four) in four times at-bat.

a. Describe what one trial is for this problem.	
b. Describe when a trial is called a success and when it is called a failure.	
c. Simulate 12 trials.	
d. Use the results of the simulation to estimate the probability that a 0.273 hitter gets three or four hits in four times at-bat. Compare your estimate with other groups.	

Example 5: Birth Month

a. In a group of more than 12 people, is it likely that at least two people, maybe more, will have the same birth month? Why? Try it in your class.	
b. Now, suppose that the same question is asked for a group of only seven people. Are you likely to find some groups of seven people in which there is a match but other groups in which all seven people have different birth months?	

Exercises 1–4

1. What might be a good way to generate outcomes for the birth month problem—using coins, number cubes, cards, spinners, colored disks, or random numbers?	
2. How would you simulate one trial of seven birth months?	
3. How is a success determined for your simulation?	

4. How is the simulated estimate determined for the probability that a least two in a group of seven people were born in the same month?

Summary

Lesson 11 - Independent Practice

1. A model airplane has two engines. It can fly if one engine fails but is in serious trouble if both engines fail. The engines function independently of one another. On any given flight, the probability of a failure is 0.10 for each engine. Design a simulation to estimate the probability that the airplane will be in serious trouble the next time it goes up.

   a. How would you simulate the status of an engine?

   b. What constitutes a trial for this simulation?

   c. What constitutes a success for this simulation?

   d. Carry out 50 trials of your simulation, list your results, and calculate an estimate of the probability that the airplane will be in serious trouble the next time it goes up.

2. In an effort to increase sales, a cereal manufacturer created a really neat toy that has six parts to it. One part is put into each box of cereal. Which part is in a box is not known until the box is opened. You can play with the toy without having all six parts, but it is better to have the complete set. If you are really lucky, you might only need to buy six boxes to get a complete set. But if you are very unlucky, you might need to buy many, many boxes before obtaining all six parts.

   a. How would you represent the outcome of purchasing a box of cereal, keeping in mind that there are six different parts? There is one part in each box.

   b. What constitutes a trial in this problem?

   c. What constitutes a success in a trial in this problem?

   d. Carry out 15 trials, list your results, and compute an estimate of the probability that it takes the purchase of 10 or more boxes to get all six parts.

3. Suppose that a type A blood donor is needed for a certain surgery. Carry out a simulation to answer the following question: If 40% of donors have type A blood, what is an estimate of the probability that it will take at least four donors to find one with type A blood?

   a. How would you simulate a blood donor having or not having type A?

   b. What constitutes a trial for this simulation?

   c. What constitutes a success for this simulation?

   d. Carry out 15 trials, list your results, and compute an estimate for the probability that it takes at least four donors to find one with type A blood.

Lesson 12 – Applying Probability to Make Informed Decisions

Essential Questions:

Example 1: Number Cube

Your teacher gives you a number cube with numbers 1-6 on its faces. You have never seen that particular cube before. You are asked to state a theoretical probability model for rolling it once. A probability model consists of the list of possible outcomes (the sample space) and the theoretical probabilities associated with each of the outcomes. You say that the probability model might assign a probability of $\frac{1}{6}$ to each of the possible outcomes, but because you have never seen this particular cube before, you would like to roll it a few times. (Maybe it is a trick cube.) Suppose your teacher allows you to roll it 500 times, and you get the following results:

Outcome	1	2	3	4	5	6
Frequency	77	92	75	90	76	90

Exercises 1–2

1. If the equally likely model were correct, about how many of each outcome would you expect to see if the cube is rolled 500 times?	
2. Based on the data from the 500 rolls, how often were odd numbers observed? How often were even numbers observed?	

Example 2: Probability Model

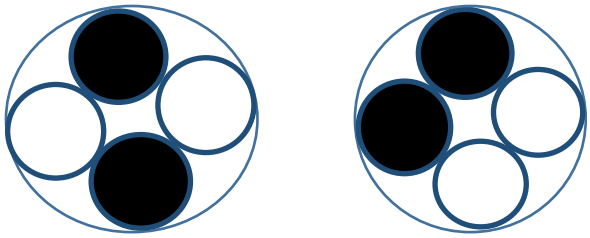

Two black balls and two white balls are put in a small cup whose bottom allows the four balls to fit snugly. After shaking the cup well, two patterns of colors are possible as shown. The pattern on the left shows the similar colors are opposite each other, and the pattern on the right shows the similar colors are next to or adjacent to each other.

Philippe is asked to specify a probability model for the chance experiment of shaking the cup and observing the pattern. He thinks that because there are two outcomes—like heads and tails on a coin—that the outcomes should be equally likely. Sylvia isn't so sure that the equally likely model is correct, so she would like to collect some data before deciding on a model.

Exercise 3

3. Collect data for Sylvia. Carry out the experiment of shaking a cup that contains four balls, two black and two white, observing, and recording whether the pattern is opposite or adjacent. Repeat this process 20 times. Then, combine the data with that collected by your classmates.	
Do your results agree with Philippe's equally likely model, or do they indicate that Sylvia had the right idea? Explain.	

Exercises 4–5

There are three popular brands of mixed nuts. Your teacher loves cashews, and in his experience of having purchased these brands, he suggests that not all brands have the same percentage of cashews. One has around 20% cashews, one has 25%, and one has 35%.

Your teacher has bags labeled A, B, and C representing the three brands. The bags contain red beads representing cashews and brown beads representing other types of nuts. One bag contains 20% red beads, another 25% red beads, and the third has 35% red beads. You are to determine which bag contains which percentage of cashews. You cannot just open the bags and count the beads.

4. Work as a class to design a simulation. You need to agree on what an outcome is, what a trial is, what a success is, and how to calculate the estimated probability of getting a cashew. Base your estimate on 50 trials.	
5. Your teacher will give your group one of the bags labeled A, B, or C. Using your plan from part (a), collect your data. Do you think you have the 20%, 25%, or 35% cashews bag? Explain.	

Exercises 6–8

Suppose you have two bags, A and B, in which there are an equal number of slips of paper. Positive numbers are written on the slips. The numbers are not known, but they are whole numbers between 1 and 75, inclusive. The same number may occur on more than one slip of paper in a bag.

These bags are used to play a game. In this game, you choose one of the bags, and then choose one slip from that bag. If you choose bag A, and the number you choose from it is a prime number, then you win. If you choose bag B, and the number you choose from it is a power of 2, you win. Which bag should you choose?

6. Emma suggests that it doesn't matter which bag you choose because you don't know anything about what numbers are inside the bags. So she thinks that you are equally likely to win with either bag. Do you agree with her? Explain.	
7. Aamir suggests that he would like to collect some data from both bags before making a decision about whether or not the model is equally likely. Help Aamir by drawing 50 slips from each bag, being sure to replace each one before choosing again. Each time you draw a slip, record whether it would have been a winner or not. Using the results, what is your estimate for the probability of drawing a prime number from bag A and drawing a power of 2 from bag B?	
8. If you were to play this game, which bag would you choose? Explain why you would pick this bag.	

Summary

Lesson 12 - Independent Practice

1. Some M&M's are "defective." For example, a defective M&M may have its "m" missing, or it may be cracked, broken, or oddly shaped. Is the probability of getting a defective M&M higher for peanut M&M's than for plain M&M's?

   Gloriann suggests the probability of getting a defective plain M&M is the same as the probability of getting a defective peanut M&M. Suzanne doesn't think this is correct because a peanut M&M is bigger than a plain M&M, and, therefore, has a greater opportunity to be damaged.

   a. Simulate inspecting a plain M&M by rolling two number cubes. Let a sum of 7 or 11 represent a defective plain M&M, and the other possible rolls represent a plain M&M that is not defective. Do 50 trials, and compute an estimate of the probability that a plain M&M is defective. Record the 50 outcomes you observed. Explain your process.

   b. Simulate inspecting a peanut M&M by selecting a card from a well-shuffled deck of cards. Let a one-eyed face card and clubs represent a defective peanut M&M, and the other cards represent a peanut M&M that is not defective. Be sure to replace the chosen card after each trial and to shuffle the deck well before choosing the next card. Note that the one-eyed face cards are the King of Diamonds, Jack of Hearts, and Jack of Spades. Do 20 trials, and compute an estimate of the probability that a peanut M&M is defective. Record the list of 20 cards that you observed. Explain your process.

c. For this problem, suppose that the two simulations provide accurate estimates of the probability of a defective M&M for plain and peanut M&M's. Compare your two probability estimates, and decide whether Gloriann's belief is reasonable that the defective probability is the same for both types of M&M's. Explain your reasoning.

2.

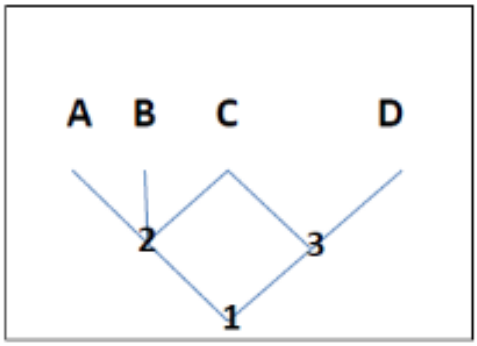

One at a time, mice are placed at the start of the maze shown below. There are four terminal stations at A, B, C, and D. At each point where a mouse has to decide in which direction to go, assume that it is equally likely for it to choose any of the possible directions. A mouse cannot go backwards.

   In the following simulated trials, L stands for Left, R for Right, and S for Straight. Estimate the probability that a mouse finds station C where the food is. No food is at A, B, or D. The following data were collected on 50 simulated paths that the mice took.

   LR RL RL LL LS LS RL RR RR RL

   RL LR LR RR LR LR LL LS RL LR

   RR LS RL RR RL LR LR LL LS RR

   RL RL RL RR RR RR LR LL LL RR

   RR LS RR LR RR RR LL RR LS LS

   a. What paths constitute a success, and what paths constitute a failure?

b. Use the data to estimate the probability that a mouse finds food. Show your calculation.

c. Paige suggests that it is equally likely that a mouse gets to any of the four terminal stations. What does your simulation suggest about whether her equally likely model is believable? If it is not believable, what do your data suggest is a more believable model?

d. Does your simulation support the following theoretical probability model? Explain.

   i. The probability a mouse finds terminal point A is 0.167.

   ii. The probability a mouse finds terminal point B is 0.167.

   iii. The probability a mouse finds terminal point C is 0.417.

   iv. The probability a mouse finds terminal point D is 0.250.

Lesson 13 – Populations, Samples, and Generalizing from a Sample to a Population

Essential Questions:

In this lesson, you will learn about collecting data from a sample that is selected from a population. You will also learn about summary values for both a population and a sample and think about what can be learned about the population by looking at a sample from that population.

Exercises 1–4: Collecting Data

1. Describe what you would do if you had to collect data to investigate the following statistical questions using either a sample statistic or a population characteristic. Explain your reasoning in each case.

a. How might you collect data to answer the question, "Does the soup taste good?"	
b. How might you collect data to answer the question, "How many movies do students in your class see in a month?"	
c. How might you collect data to answer the question, "What is the median price of a home in our town?"	
d. How might you collect data to answer the question, "How many pets do people own in my neighborhood?"	

e. How might you collect data to answer the question, "What is the typical number of absences in math classes at your school on a given day?"	
f. How might you collect data to answer the question, "What is the typical life span of a particular brand of flashlight battery?"	
g. How might you collect data to answer the question, "What percentage of girls and of boys in your school have a curfew?"	
h. How might you collect data to answer the question, "What is the most common blood type of students in my class?"	
A *population* is	
A *sample* is	
Population characteristics are	
Statistics is	

2. For which of the scenarios in Exercise 1 did you describe collecting data from a population and which from a sample?	
3. Think about collecting data in the scenarios above. Give at least two reasons you might want to collect data from a sample rather than from the entire population.	

4. Make up a result you might get in response to the situations in Exercise 1, and identify whether the result would be based on a population characteristic or a sample statistic.

a. Does the soup taste good?	
b. How many movies do your classmates see in a month?	
c. What is the median price of a home in our town?	
d. How many pets do people in my neighborhood own?	
e. What is the typical number of absences in math classes at your school on a given day?	

f. What is the typical life span of a particular brand of flashlight batteries?	
g. What percentage of girls and of boys in your school that have a curfew?	
h. What is the most common blood type of my classmates?	

Exercise 5: Population or Sample?

5. Indicate whether the following statements are summarizing data collected to answer a statistical question from a population or from a sample. Identify references in the statement as population characteristics or sample statistics.

a. 54% of the responders to a poll at a university indicated that wealth needed to be distributed more evenly among people.	
b. Are students in the Bay Shore school district proficient on the state assessments in mathematics? In 2013, after all the tests taken by the students in the Bay Shore schools were evaluated, over 52% of those students were at or above proficient on the state assessment.	

c. Does talking on mobile phones while driving distract people? Researchers measured the reaction times of 38 study participants as they talked on mobile phones and found that the average level of distraction from their driving was rated 2.25 out of 5.	
d. Did most people living in New York in 2010 have at least a high school education? Based on the data collected from all New York residents in 2010 by the United States Census Bureau, 84.6% of people living in New York had at least a high school education.	
e. Were there more deaths than births in the United States between July 2011 and July 2012? Data from a health service agency indicated that there were 2% more deaths than births in the U.S. during that timeframe.	
f. What is the fifth best-selling book in the United States? Based on the sales of books in the United States, the fifth best-selling book was *Oh, the Places You'll Go!* by Dr. Seuss.	

Exercises 6–8: A Census

6. When data are collected from an entire population, it is called a census. The United States takes a census of its population every ten years, with the most recent one occurring in 2010. Go to http://ri.essortment.com/unitedstatesce_rlta.htm to find the history of the U.S. census.

a. Identify three things that you found to be interesting.	
b. Why is the census important in the United States?	

7. Go to the site: www.census.gov/2010census/popmap/ipmtext.php?fl=36.

Select the state of New York.

a. How many people were living in New York for the 2010 census?	
b. Estimate the ratio of those 65 and older to those under 18 years old. Why is this important to think about?	
c. Is the ratio a population characteristic or a statistic? Explain your thinking.	

8. The American Community Survey (ACS) takes samples from a small percentage of the U.S. population in years between the censuses. (www.census.gov/acs/www/about_the_survey/american_community_survey/)

a. What is the difference between the way the ACS collects information about the U.S. population and the way the U.S. Census Bureau collects information?	
b. In 2011, the ACS sampled workers living in New York about commuting to work each day. Why do you think these data are important for the state to know?	

c. Suppose that from a sample of 200,000 New York workers, 32,400 reported traveling more than an hour to work each day. From this information, statisticians determined that between 16% and 16.4% of the workers in the state traveled more than an hour to work every day in 2011. If there were 8,437,512 workers in the entire population, about how many traveled more than an hour to work each day?	
d. Reasoning from a sample to the population is called making an inference about a population characteristic. Identify the statistic involved in making the inference in part (c).	
e. The data about traveling time to work suggest that across the United States typically between 79.8% and 80% of commuters travel alone, 10% to 10.2% carpool, and 4.9% to 5.1% use public transportation. Survey your classmates to find out how a worker in their family gets to work. How do the results compare to the national data? What might explain any differences?	

Summary

Lesson 13 - Independent Practice

1. The lunch program at Blake Middle School is being revised to align with the new nutritional standards that reduce calories and increase servings of fruits and vegetables. The administration decided to do a census of all students at Blake Middle School by giving a survey to all students about the school lunches.

   http://frac.org/federal-foodnutrition-programs/school-breakfast-program/school-meal-nutrition-standards

   a. Name some questions that you would include in the survey. Explain why you think those questions would be important to ask.

   b. Read through the paragraph below that describes some of the survey results. Then, identify the population characteristics and the sample statistics.

      About $\frac{3}{4}$ of the students surveyed eat the school lunch regularly. The median number of days per month that students at Blake Middle School ate a school lunch was 18 days. 36% of students responded that their favorite fruit is bananas. The survey results for Tanya's seventh-grade homeroom showed that the median number of days per month that her classmates ate lunch at school was 22 and only 20% liked bananas. The fiesta salad was approved by 78% of the group of students who tried it, but when it was put on the lunch menu, only 40% of the students liked it. Of the seventh graders as a whole, 73% liked spicy jicama strips, but only 2 out of 5 of all the middle school students liked them.

2. For each of the following questions: (1) describe how you would collect data to answer the question, and (2) describe whether it would result in a sample statistic or a population characteristic.

   a. Where should the eighth-grade class go for their class trip?

   b. What is the average number of pets per family for families that live in your town?

   c. If people tried a new diet, what percentage would have an improvement in cholesterol reading?

   d. What is the average grade point of students who got accepted to a particular state university?

   e. What is a typical number of home runs hit in a particular season for major league baseball players?

3. Identify a question that would lead to collecting data from the given set as a population, and one where the data could be a sample from a larger population.

   a. All students in your school

   b. Your state

4. Suppose that researchers sampled attendees of a certain movie and found that the mean age was 17 years old. Based on this observation, which of the following would be most likely.

   a. The mean ages of all of the people who went to see the movie was 17 years old.
   b. About a fourth of the people who went to see the movie were older than 51.
   c. The mean age of all people who went to see the movie would probably be in an interval around 17 years of age, i.e., between 15 and 19.
   d. The median age of those who attended the movie was 17 years old as well.

5. The headlines proclaimed: "Education Impacts Work-Life Earnings Five Times More Than Other Demographic Factors, Census Bureau Reports." According to a U.S. Census Bureau study, education levels had more effect on earnings over a 40-year span in the workforce than any other demographic factor.
www.census.gov/newsroom/releases/archives/education/cb11-153.html

   a. The article stated that the estimated impact on annual earnings between a professional degree and an eighth-grade education was roughly five times the impact of gender, which was $13,000. What would the difference in annual earnings be with a professional degree and with an eighth-grade education?

   b. Explain whether you think the data are from a population or a sample, and identify either the population characteristic or the sample statistic.

Lesson 14 – Selecting a Sample

Essential Questions:

As you learned in Lesson 13, sampling is a central concept in statistics. Examining every element in a population is usually impossible. So, research and articles in the media typically refer to a "sample" from a population. In this lesson, you will begin to think about how to choose a sample.

Exercises 1–2: What is Random?

1. Write down a sequence of heads/tails you think would typically occur if you tossed a coin 20 times.	
Compare your sequence to the ones written by some of your classmates. How are they alike? How are they different?	
2. Working with a partner, toss a coin 20 times, and write down the sequence of heads and tails you get.	
a. Compare your results with your classmates.	
b. How are your results from actually tossing the coin different from the sequences you and your classmates wrote down?	

c. Toni claimed she could make up a set of numbers that would be random. What would you say to her?	

Exercises 3–11: Length of Words in the Poem *Casey at the Bat*

3. Suppose you wanted to learn about the lengths of the words in the poem *Casey at the Bat*. You plan to select a sample of eight words from the poem and use these words to answer the following statistical question: On average, how long is a word in the poem? What is the population of interest here?	
4. Look at the poem, *Casey at the Bat,* by Ernest Thayer, and select eight words you think are representative of words in the poem. Record the number of letters in each word you selected. Find the mean number of letters in the words you chose.	
5. A random sample is a sample in which every possible sample of the same size has an equal chance of being chosen. Do you think the set of	

words you wrote down was random? Why or why not?

6. Working with a partner, follow your teacher's instruction for randomly choosing eight words. Begin with the title of the poem, and count a hyphenated word as one word.

a. Record the eight words you randomly selected, and find the mean number of letters in those words.

b. Compare the mean of your random sample to the mean you found in Exercise 4. Explain how you found the mean for each sample.

7. As a class, compare the means from Exercise 4 and the means from Exercise 6. Your teacher will provide a chart to compare the means. Record your mean from Exercise 4 and your mean for Exercise 6 on this chart.

Mean from the sample in Exercise 4	***Mean from the sample in Exercise 6***

8. Do you think the means from Exercise 4 or the means from Exercise 6 are more representative of the mean of all of the words in the poem? Explain your choice.	
9. The actual mean of the words in the poem *Casey at the Bat* is 4.2 letters. Based on the fact that the population mean is 4.2 letters, are the means from Exercise 4 or means from Exercise 6 a better representation of the mean of the population. Explain your answer.	
10. How did population mean of 4.2 letters compare to the mean of your random sample from Exercise 6 and to the mean you found in Exercise 4?	
11. Summarize how you would estimate the mean number of letters in the words of another poem based on what you learned in the above exercises.	

Summary

Lesson 14 - Independent Practice

1. Would any of the following provide a random sample of letters used in text of the book *Harry Potter and the Sorcerer's Stone* by J.K. Rowling? Explain your reasoning.
   a. Use the first letter of every word of a randomly chosen paragraph.

   b. Number all of the letters in the words in a paragraph of the book, cut out the numbers, and put them in a bag. Then, choose a random set of numbers from the bag to identify which letters you will use.

   c. Have a family member or friend write down a list of their favorite words, and count the number of times each of the letters occurs.

2. Indicate whether the following are random samples from the given population, and explain why or why not.
   a. Population: All students in school; sample includes every fifth student in the hall outside of class.

   b. Population: Students in your class; sample consists of students that have the letter "s" in their last name.

   c. Population: Students in your class; sample selected by putting their names in a hat and drawing the sample from the hat.

   d. Population: People in your neighborhood; sample includes those outside in the neighborhood at 6:00 p.m.

   e. Population: Everyone in a room; sample selected by having everyone toss a coin, and those that result in heads are the sample.

3.

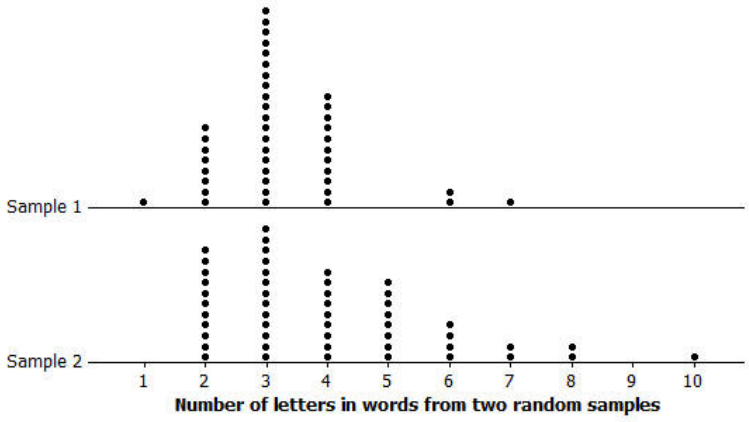

Consider the two sample distributions of the number of letters in randomly selected words shown below:

a. Describe each distribution using statistical terms as much as possible.

b. Do you think the two samples came from the same poem? Why or why not?

4. What questions about samples and populations might you want to ask if you saw the following headlines in a newspaper?
   a. "Peach Pop is the top flavor according to 8 out of 10 people."

   b. "Candidate X looks like a winner! 10 out of 12 people indicate they will vote for Candidate X."

   c. "Students overworked. Over half of 400 people surveyed think students spend too many hours on homework."

   d. "Action/adventure was selected as the favorite movie type by an overwhelming 75% of those surveyed."

Lesson 15 – Random Sampling

Essential Questions:

In this lesson, you will investigate taking random samples and how random samples from the same population vary.

Exercises 1–5: Sampling Pennies

1. Do you think different random samples from the same population will be fairly similar? Explain your reasoning.	
2. The plot shows the number of years since being minted (the penny age) for 150 pennies that JJ had collected over the past year. Describe the shape, center, and spread of the distribution.	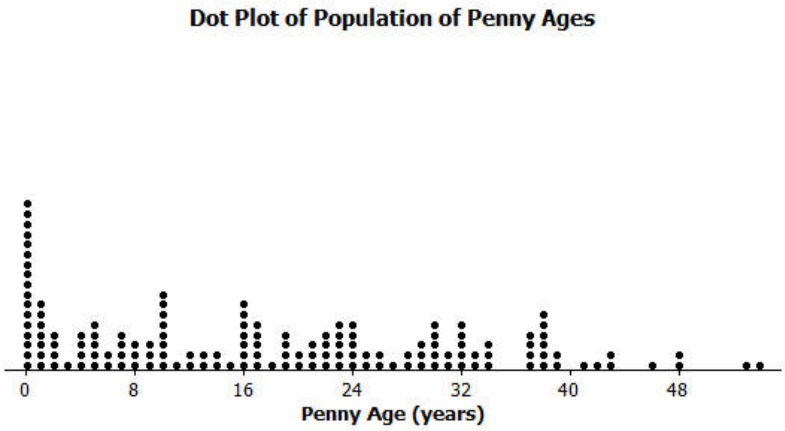
3. Place ten dots on the number line that you think might be the distribution of a sample of 10 pennies from the jar.	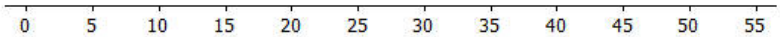

4. Select a random sample of 10 pennies, and make a dot plot of the ages. Describe the distribution of the penny ages in your sample. How does it compare to the population distribution?	

5. Compare your sample distribution to the sample distributions on the board.

a. What did you observe?	
b. How does your sample distribution compare to those on the board?	

Exercises 6–9: Grocery Prices and Rounding

6. Look over some of the grocery prices for this activity. Consider the following statistical question, "Do the store owners price the merchandise with cents that are closer to a higher dollar value or a lower dollar value?" Describe a plan that might answer that question that does not involve working with all 100 items.	

7. Do the store owners price the merchandise with cents that are closer to a higher dollar value or a lower dollar value? To investigate this question in one situation, you will look at some grocery prices in weekly flyers and advertising for local grocery stores.

a. How would you round $3.49 and $4.99 to the nearest dollar?	
b. If the advertised price was three for $4.35, how much would you expect to pay for one item?	
c. Do you think more grocery prices will round up or round down? Explain your thinking.	

8. Follow your teacher's instructions to cut out the items and their prices from the weekly flyers, and put them in a bag. Select a random sample of 25 items without replacement, and record the items and their prices in the table below.

Item	Price	Rounded	Item	Price	Rounded

9. Round each of the prices in your sample to the nearest dollar, and count the number of times you rounded up and down.

Student Name	# of times rounded up	% of prices rounded up	# of times rounded down

a. Given the results of your sample, how would you answer the question: Are grocery prices in the weekly ads at the local grocery closer to a higher dollar value or a lower dollar value?	
b. Share your results with classmates who used the same flyer or ads. Looking at the results of several different samples, how would you answer the question in part (a)?	
c. Identify the population, sample, and sample statistic used to answer the statistical question.	
d. Bettina says that over half of all the prices in the grocery store will round up. What would you say to her?	

Summary

Lesson 15 - Independent Practice

1.

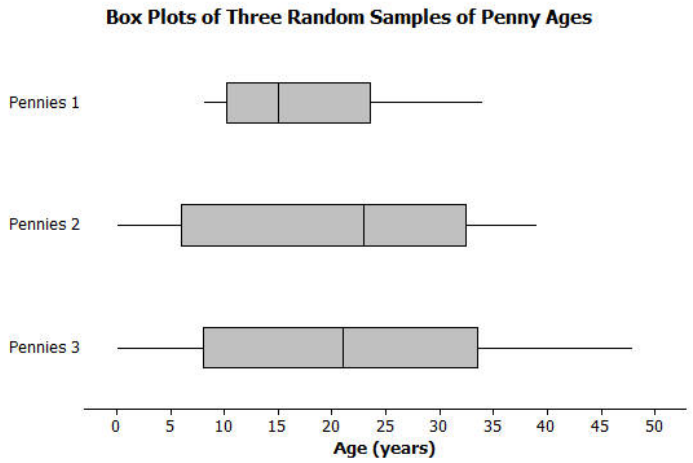

Look at the distribution of years since the pennies were minted from Example 1. Which of the following box plots seem like they might not have come from a random sample from that distribution? Explain your thinking.

2.

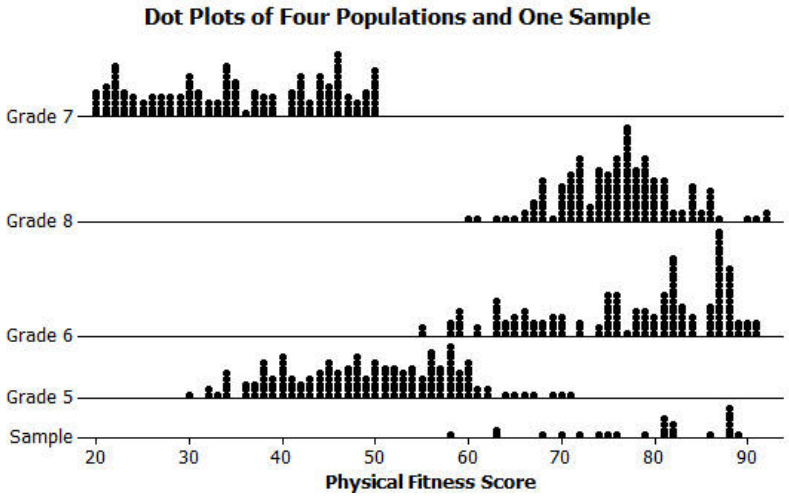

Given the following sample of scores on a physical fitness test, from which of the following populations might the sample have been chosen? Explain your reasoning.

3.

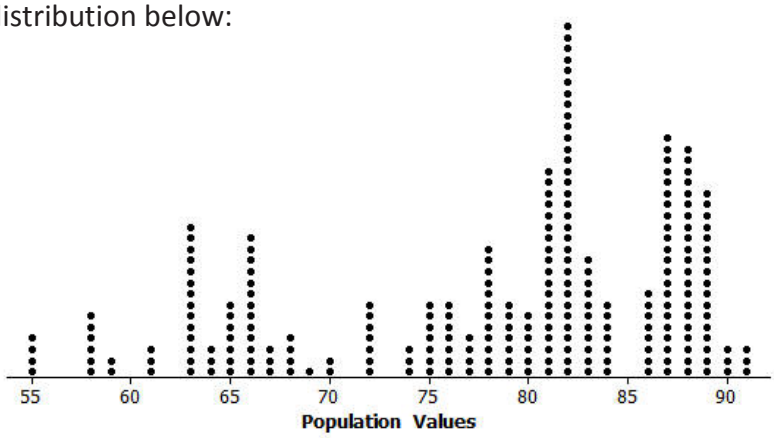

Consider the distribution below:

a. What would you expect the distribution of a random sample of size 10 from this population to look like?

b.

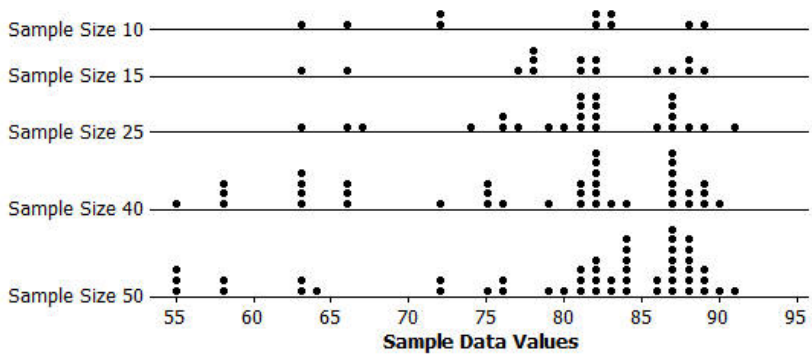

Random samples of different sizes that were selected from the population in part (a) are displayed below. How did your answer to part (a) compare to these samples of size 10?

Dot Plots of Five Samples of Different Sizes

c. Why is it reasonable to think that these samples could have come from the above population?

d. What do you observe about the sample distributions as the sample size increases?

4. Based on your random sample of prices from Exercise 6, answer the following questions:
   a. It looks like a lot of the prices end in 9. Do your sample results support that claim? Why or why not?

   b. What is the typical price of the items in your sample? Explain how you found the price and why you chose that method.

5.

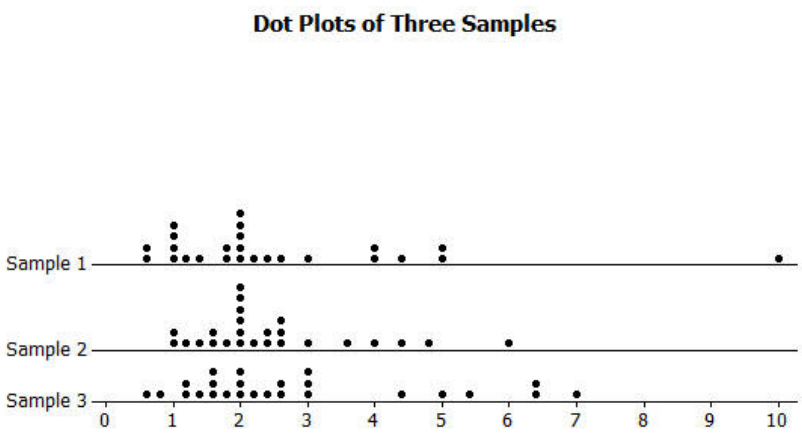

The sample distributions of prices for three different random samples of 25 items from a grocery store are shown below.
   a. How do the distributions compare?

   b. Thomas says that if he counts the items in his cart at that grocery store and multiplies by $2.00, he will have a pretty good estimate of how much he will have to pay. What do you think of his strategy?

Lesson 16 – Methods for Selecting a Random Sample

Essential Questions:

Example 1: Sampling Children's Books

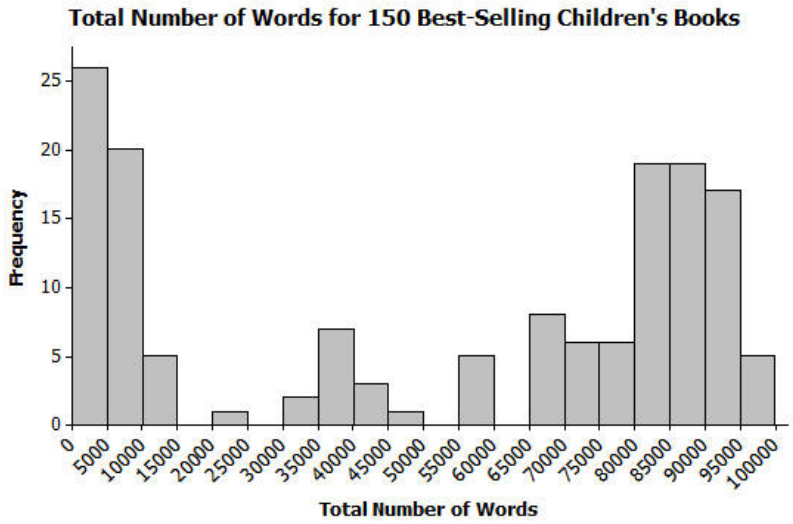

What is the longest book you have ever read? *The Hobbit* has 95,022 words, and *The Cat in the Hat* has 830 words. Popular books vary in the number of words they have—not just the number of *different* words but the total number of words. The table below shows the total number of words in some of those books. The histogram displays the total number of words in 150 best-selling children's books with fewer than 100,000 words.

Book	Words		Book	Words		Book	Words
Black Beauty	59,635		Charlie and the Chocolate Factory	30,644		The Hobbit	95,022
The Catcher in the Rye	73,404		Old Yeller	35,968		Judy Moody Was in a Mood	11,049
The Adventures of Tom Sawyer	69,066		The Cat in the Hat	830		Treasure Island	66,950
The Secret Garden	80,398		Green Eggs and Ham	702		Magic Tree House Lions at Lunchtime	5,313
The Mouse and the Motorcycle	22,416		Little Bear	1,630		Harry Potter and the Sorcerer's Stone	77,325
The Wind in the Willows	58,424		The Red Badge of Courage	47,180		Harry Potter and the Chamber of Secrets	84,799
My Father's Dragon	7,682		Anne Frank: The Diary of a Young Girl	82,762		Junie B. Jones and the Stupid Smelly Bus	6,570
Frog and Toad All Year	1,727		Midnight for Charlie Bone	65,006		White Mountains	44,763
Book of Three	46,926		The Lion, The Witch and the Wardrobe	36,363		Double Fudge	38,860

Exercises 1–2

1. From the table, choose two books with which you are familiar, and describe their locations in the data distribution shown in the histogram above.	
2. Put dots on the number line that you think would represent a random sample of size 10 from the number of words distribution.	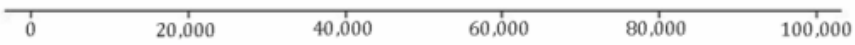

Example 2: Using Random Numbers to Select a Sample

The histogram indicates the differences in the number of words in the collection of 150 books. How many words are typical for a best-selling children's book? Answering this question would involve collecting data, and there would be variability in that data. This makes the question a statistical question.

Think about the 150 books used to create the histogram above as a population. How would you go about collecting data to determine the typical number of words for the books in this population?	
How would you choose a random sample from the collection of 150 books discussed in this lesson?	

The data for the number of words in the 150 best-selling children's books are listed below. Select a random sample of the number of words for 10 books.

Books 1–10	59,635	82,762	92,410	75,340	8,234	59,705	92,409	75,338	8,230	82,768
Books 11–20	73,404	65,006	88,250	2,100	81,450	72,404	88,252	2,099	81,451	65,011
Books 21–30	69,066	36,363	75,000	3,000	80,798	69,165	75,012	3,010	80,790	36,361
Books 31–40	80,398	95,022	71,200	3,250	81,450	80,402	71,198	3,252	81,455	95,032
Books 41–50	22,416	11,049	81,400	3,100	83,475	22,476	81,388	3,101	83,472	11,047
Books 51–60	58,424	66,950	92,400	2,750	9,000	58,481	92,405	2,748	9,002	66,954
Books 61–70	7,682	5,313	83,000	87,000	89,170	7,675	83,021	87,008	89,167	5,311
Books 71–80	1,727	77,325	89,010	862	88,365	1,702	89,015	860	88,368	77,328
Books 81–90	46,926	84,799	88,045	927	89,790	46,986	88,042	926	89,766	84,796
Books 91–100	30,644	6,570	90,000	8,410	91,010	30,692	90,009	8,408	91,015	6,574
Books 101–110	35,968	44,763	89,210	510	9,247	35,940	89,213	512	9,249	44,766
Books 111–120	830	8,700	92,040	7,891	83,150	838	92,037	7,889	83,149	8,705
Books 121–130	702	92,410	94,505	38,860	81,110	712	94,503	87,797	81,111	92,412
Books 131–140	1,630	88,250	97,000	7,549	8,245	1,632	97,002	7,547	8,243	88,254
Books 141–150	47,180	75,000	89,241	81,234	8,735	47,192	89,239	81,238	8,739	75,010

Exercises 3–6

3. Follow your teacher's instructions to generate a set of 10 random numbers. Find the total number of words corresponding to each book identified by your random numbers.

4. Choose two more different random samples of size 10 from the data, and make a dot plot of each of the three samples.	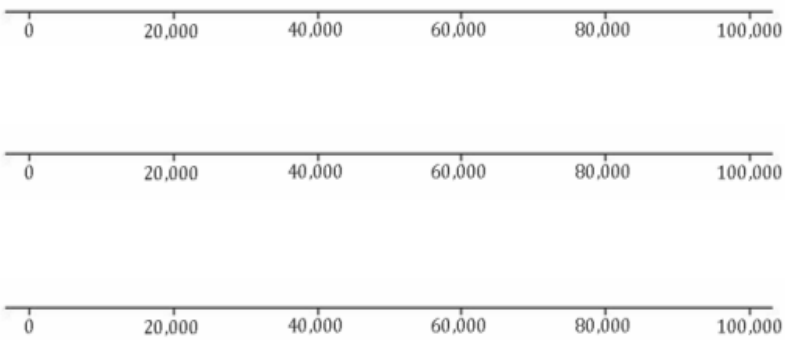
5. If your teacher randomly chooses 10 books from your summer vacation reading list, would you be likely to get many books with a lot of words? Explain your thinking using statistical terms.	
6. If you were to compare your samples to your classmates' samples, do you think your answer to Exercise 5 would change? Why or why not?	

Exercises 7–9: A Statistical Study of Balance and Grade

7. Is the following question a statistical question: Do sixth graders or seventh graders tend to have better balance? Why or why not?	
8. Berthio's class decided to measure balance by finding out how long people can stand on one foot.	
a. How would you rephrase the question above to create a statistical question using this definition of balance? Explain your reasoning.	
b. What should the class think about to be consistent in how they collect the data if they actually have people stand on one foot and measure the time?	
9. Work with your class to devise a plan to select a random sample of sixth graders and a random sample of seventh graders to measure their balance using Berthio's method.	
a. What is the population? How will samples be selected from the population? And, why is it important that they be random samples?	
b. How would you conduct the activity?	

c. What sample statistics will you calculate, and how will you display and analyze the data?	
d. What would you accept as evidence that there actually is a difference in how long sixth graders can stand on one foot compared to seventh graders?	

Summary

Lesson 16 - Independent Practice

1. The suggestions below for how to choose a random sample of students at your school were made and vetoed. Explain why you think each was vetoed.
   a. Use every fifth person you see in the hallway before class starts.

   b. Use all of the students taking math the same time as your class meets.

   c. Have students who come to school early do the activity before school starts.

   d. Have everyone in the class find two friends to be in the sample.

2. A teacher decided to collect homework from a random sample of her students, rather than grading every paper every day.
   a. Describe how she might choose a random sample of five students from her class of 35 students.

   b. Suppose every day for 75 days throughout an entire semester she chooses a random sample of five students. Do you think some students will never get selected? Why or why not?

3. Think back to earlier lessons in which you chose a random sample. Describe how you could have used a random number generator to select a random sample in each case.
   a. A random sample of the words in the poem *Casey at the Bat*

   b. A random sample of the grocery prices on a weekly flyer

4. Sofia decided to use a different plan for selecting a random sample of books from the population of 150 top-selling children's books from Example 2. She generated ten random numbers between 1 and 100,000 to stand for the possible number of pages in any of the books. Then, she found the books that had the number of pages specified in the sample. What would you say to Sofia?

5. Find an example from a newspaper, magazine, or another source that used a sample. Describe the population, the sample, the sample statistic, how you think the sample might have been chosen, and whether or not you think the sample was random.

Lesson 17 – Sampling Variability

Essential Questions:

Example 1: Estimating a Population Mean

The owners of a gym have been keeping track of how long each person spends at the gym. Eight hundred of these times (in minutes) are shown in the population tables. These 800 times will form the *population* that you will investigate in this lesson.

Population

	0	**1**	**2**	**3**	**4**	**5**	**6**	**7**	**8**	**9**
00	45	58	49	78	59	36	52	39	70	51
01	50	45	45	66	71	55	65	33	60	51
02	53	83	40	51	83	57	75	38	43	77
03	49	49	81	57	42	36	22	66	68	52
04	60	67	43	60	55	63	56	44	50	58
05	64	41	67	73	55	69	63	46	50	65
06	54	58	53	55	51	74	53	55	64	16
07	28	48	62	24	82	51	64	45	41	47
08	70	50	38	16	39	83	62	50	37	58
09	79	62	45	48	42	51	67	68	56	78
10	61	56	71	55	57	77	48	65	61	62
11	65	40	56	47	44	51	38	68	64	40
12	53	22	73	62	82	78	84	50	43	43
13	81	42	72	49	55	65	41	92	50	60
14	56	44	40	70	52	47	30	9	58	53
15	84	64	64	34	37	69	57	75	62	67
16	45	58	49	78	59	36	52	39	70	51
17	50	45	45	66	71	55	65	33	60	51
18	53	83	40	51	83	57	75	38	43	77
19	49	49	81	57	42	36	22	66	68	52
20	60	67	43	60	55	63	56	44	50	58
21	64	41	67	73	55	69	63	46	50	65
22	54	58	53	55	51	74	53	55	64	16
23	28	48	62	24	82	51	64	45	41	47
24	70	50	38	16	39	83	62	50	37	58
25	79	62	45	48	42	51	67	68	56	78
26	61	56	71	55	57	77	48	65	61	62
27	65	40	56	47	44	51	38	68	64	40
28	53	22	73	62	82	78	84	50	43	43
29	81	42	72	49	55	65	41	92	50	60
30	56	44	40	70	52	47	30	9	58	53
31	84	64	64	34	37	69	57	75	62	67
32	45	58	49	78	59	36	52	39	70	51

33	50	45	45	66	71	55	65	33	60	51
34	53	83	40	51	83	57	75	38	43	77
35	49	49	81	57	42	36	22	66	68	52
36	60	67	43	60	55	63	56	44	50	58
37	64	41	67	73	55	69	63	46	50	65
38	54	58	53	55	51	74	53	55	64	16
39	28	48	62	24	82	51	64	45	41	47
40	53	70	59	62	33	31	74	44	46	68
41	37	51	84	47	46	33	53	54	70	74
42	35	45	48	45	56	60	66	60	65	57
43	42	81	67	64	60	79	46	48	67	56
44	41	21	41	58	48	38	50	53	73	38
45	35	28	43	43	55	39	75	45	68	36
46	64	31	31	40	84	79	47	63	48	46
47	34	36	54	61	33	16	50	60	52	55
48	53	52	48	47	77	37	66	51	61	64
49	40	44	45	22	36	64	50	49	64	39
50	45	69	67	33	55	61	62	38	51	43
51	55	39	46	56	53	50	44	42	40	60
52	11	36	56	69	72	73	71	48	58	52
53	81	47	36	54	81	59	50	42	80	69
54	40	43	30	54	61	13	73	65	52	40
55	71	78	71	61	54	79	63	47	49	73
56	53	70	59	62	33	31	74	44	46	68
57	37	51	84	47	46	33	53	54	70	74
58	35	45	48	45	56	60	66	60	65	57
59	42	81	67	64	60	79	46	48	67	56
60	41	21	41	58	48	38	50	53	73	38
61	35	28	43	43	55	39	75	45	68	36
62	64	31	31	40	84	79	47	63	48	46
63	34	36	54	61	33	16	50	60	52	55
64	53	52	48	47	77	37	66	51	61	64
65	40	44	45	22	36	64	50	49	64	39
66	45	69	67	33	55	61	62	38	51	43
67	55	39	46	56	53	50	44	42	40	60
68	11	36	56	69	72	73	71	48	58	52
69	81	47	36	54	81	59	50	42	80	69
70	40	43	30	54	61	13	73	65	52	40
71	71	78	71	61	54	79	63	47	49	73
72	53	70	59	62	33	31	74	44	46	68
73	37	51	84	47	46	33	53	54	70	74
74	35	45	48	45	56	60	66	60	65	57
75	42	81	67	64	60	79	46	48	67	56
76	41	21	41	58	48	38	50	53	73	38
77	35	28	43	43	55	39	75	45	68	36
78	64	31	31	40	84	79	47	63	48	46
79	34	36	54	61	33	16	50	60	52	55

Look at the values in the population. Can you find the longest time spent in the gym in the population? Can you find the shortest?	
On average, roughly how long do you think people spend at the gym? In other words, by just looking at the numbers in the two tables, make an estimate of the population mean.	

You could find the population mean by typing all 800 numbers into a calculator or a computer, adding them up, and dividing by 800. This would be extremely time-consuming, and usually it is not possible to measure every value in a population.

Instead of doing a calculation using every value in the population, we will use a *random sample* to find the mean of the sample. The sample mean will then be used as an estimate of the population mean.

Example 2: Selecting a Sample Using a Table of Random Digits

The table of random digits provided with this lesson will be used to select items from a population to produce a random sample from the population. The list of digits is determined by a computer program that simulates a random selection of the digits 0, 1, 2, 3, 4, 5, 6, 7, 8 or 9. Imagine that each of these digits is written on a slip of paper and placed in a bag. After thoroughly mixing the bag, one slip is drawn, and its digit is recorded in this list of random digits. The slip is then returned to the bag, and another slip is selected. The digit on this slip is recorded and then returned to the bag. The process is repeated over and over. The resulting list of digits is called a random number table.

How could you use a table of random digits to take a random sample?

Step 1: Place the table of random digits in front of you. Without looking at the page, place the eraser end of your pencil somewhere on the table. Start using the table of random digits at the number closest to where your eraser touched the paper. This digit and the following two specify which observation from the population tables will be the first observation in your sample.

For example, suppose the eraser end of your pencil lands on the twelfth number in row 3 of the random digit table. This number is 5, and the two following numbers are 1 and 4. This means that the first observation in your sample is observation number 514 from the population. Find observation number 514 in the population table. Do this by going to Row 51 and moving across to the column heading "4." This observation is 53, so the first observation in your sample is 53.

If the number from the random number table is any number 800 or greater, you will ignore this number and use the next three digits in the table.

Step 2: Continue using the table of random digits from the point you reached, and select the other four observations in your sample like you did above.

For example, continuing on from the position in the example given in Step 1,

- The next number from the random digit table is 716, and observation 716 is 63
- The next number from the random digit table is 565, and observation 565 is 31.
- The next number from the random digit table is 911, and there is no observation 911. So, we ignore these three digits.
- The next number from the random digit table is 928, and there is no observation 928. So, we ignore these three digits.
- The next number from the random digit table is 303, and observation 303 is 70.

The next number from the random digit table is 677, and observation 677 is 42.

Table of Random Digits

Row																				
1	6	6	7	2	8	0	0	8	4	0	0	4	6	0	3	2	2	4	6	8
2	8	0	3	1	1	1	1	2	7	0	1	9	1	2	7	1	3	3	5	3
3	5	3	5	7	3	6	3	1	7	2	5	5	1	4	7	1	6	5	6	5
4	9	1	1	9	2	8	3	0	3	6	7	7	4	7	5	9	8	1	8	3
5	9	0	2	9	9	7	4	6	3	6	6	3	7	4	2	7	0	0	1	9
6	8	1	4	6	4	6	8	2	8	9	5	5	2	9	6	2	5	3	0	3
7	4	1	1	9	7	0	7	2	9	0	9	7	0	4	6	2	3	1	0	9
8	9	9	2	7	1	3	2	9	0	3	9	0	7	5	6	7	1	7	8	7
9	3	4	2	2	9	1	9	0	7	8	1	6	2	5	3	9	0	9	1	0
10	2	7	3	9	5	9	9	3	2	9	3	9	1	9	0	5	5	1	4	2
11	0	2	5	4	0	8	1	7	0	7	1	3	0	4	3	0	6	4	4	4
12	8	6	0	5	4	8	8	2	7	7	0	1	0	1	7	1	3	5	3	4
13	4	2	6	4	5	2	4	2	6	1	7	5	6	6	4	0	8	4	1	2
14	4	4	9	8	7	3	4	3	8	2	9	1	5	3	5	9	8	9	2	9
15	6	4	8	0	0	0	4	2	3	8	1	8	4	0	9	5	0	9	0	4
16	3	2	3	8	4	8	8	6	2	9	1	0	1	9	9	3	0	7	3	5
17	6	6	7	2	8	0	0	8	4	0	0	4	6	0	3	2	2	4	6	8
18	8	0	3	1	1	1	1	2	7	0	1	9	1	2	7	1	3	3	5	3
19	5	3	5	7	3	6	3	1	7	2	5	5	1	4	7	1	6	5	6	5
20	9	1	1	9	2	8	3	0	3	6	7	7	4	7	5	9	8	1	8	3
21	9	0	2	9	9	7	4	6	3	6	6	3	7	4	2	7	0	0	1	9
22	8	1	4	6	4	6	8	2	8	9	5	5	2	9	6	2	5	3	0	3
23	4	1	1	9	7	0	7	2	9	0	9	7	0	4	6	2	3	1	0	9
24	9	9	2	7	1	3	2	9	0	3	9	0	7	5	6	7	1	7	8	7
25	3	4	2	2	9	1	9	0	7	8	1	6	2	5	3	9	0	9	1	0
26	2	7	3	9	5	9	9	3	2	9	3	9	1	9	0	5	5	1	4	2
27	0	2	5	4	0	8	1	7	0	7	1	3	0	4	3	0	6	4	4	4
28	8	6	0	5	4	8	8	2	7	7	0	1	0	1	7	1	3	5	3	4
29	4	2	6	4	5	2	4	2	6	1	7	5	6	6	4	0	8	4	1	2
30	4	4	9	8	7	3	4	3	8	2	9	1	5	3	5	9	8	9	2	9
31	6	4	8	0	0	0	4	2	3	8	1	8	4	0	9	5	0	9	0	4
32	3	2	3	8	4	8	8	6	2	9	1	0	1	9	9	3	0	7	3	5
33	6	6	7	2	8	0	0	8	4	0	0	4	6	0	3	2	2	4	6	8
34	8	0	3	1	1	1	1	2	7	0	1	9	1	2	7	1	3	3	5	3
35	5	3	5	7	3	6	3	1	7	2	5	5	1	4	7	1	6	5	6	5
36	9	1	1	9	2	8	3	0	3	6	7	7	4	7	5	9	8	1	8	3
37	9	0	2	9	9	7	4	6	3	6	6	3	7	4	2	7	0	0	1	9
38	8	1	4	6	4	6	8	2	8	9	5	5	2	9	6	2	5	3	0	3
39	4	1	1	9	7	0	7	2	9	0	9	7	0	4	6	2	3	1	0	9
40	9	9	2	7	1	3	2	9	0	3	9	0	7	5	6	7	1	7	8	7

Exercises 1-4

Initially, you will select just five values from the population to form your sample. This is a very small sample size, but it is a good place to start to understand the ideas of the lesson.

1. Use the table of random numbers to select five values from the population of times. What are the five observations in your sample?	
2. For the sample that you selected, calculate the sample mean.	
3. You selected a random sample and calculated the sample mean in order to estimate the population mean. Do you think that the mean of these five observations is exactly correct for the population mean? Could the population mean be greater than the number you calculated? Could the population mean be less than the number you calculated?	
4. In practice, you only take one sample in order to estimate a population characteristic. But, for the purposes of this lesson, suppose you were to take another random sample from the same population of times at the gym. Could the new sample mean be closer to the population mean than the mean of these five observations? Could it be farther from the population mean?	

Exercises 5–7

As a class, you will now investigate sampling variability by taking several samples from the same population. Each sample will have a different sample mean. This variation provides an example of sampling variability.

5. Place the table of random digits in front of you, and without looking at the page, place the eraser end of your pencil somewhere on the table of random numbers. Start using the table of random digits at the number closest to where your eraser touches the paper. This digit and the following two specify which observation from the population tables will be the first observation in your sample. Write this three-digit number and the corresponding data value from the population in the space below.	
6. Continue moving to the right in the table of random digits from the place you ended in Exercise 5. Use three digits at a time. Each set of three digits specifies which observation in the population is the next number in your sample. Continue until you have four more observations, and write these four values in the space below.	
7. Calculate the mean of the five values that form your sample. Round your answer to the nearest tenth. Show your work and your sample mean in the space below.	

Exercises 8–11

You will now use the sample means from Exercise 7 from the entire class to make a dot plot.

8. Write the sample means for everyone in the class.	
9. Use all the sample means to make a dot plot using the axis given below. (Remember, if you have repeated or close values, stack the dots one above the other.)	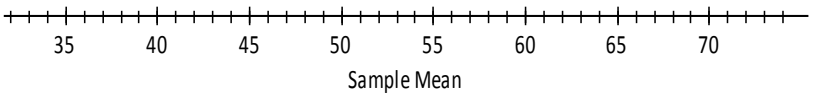
10. What do you see in the dot plot that demonstrates sampling variability?	

Remember that in practice you only take one sample. (In this lesson, many samples were taken in order to demonstrate the concept of sampling variability.) Suppose that a statistician plans to take a random sample of size 5 from the population of times spent at the gym and that he will use the sample mean as an estimate of the population mean.

11. Approximately how far can the statistician expect the sample mean to be from the population mean?	

Summary

Lesson 17 - Independent Practice

1. Yousef intends to buy a car. He wishes to estimate the mean fuel efficiency (in miles per gallon) of all cars available at this time. Yousef selects a random sample of 10 cars and looks up their fuel efficiencies on the Internet. The results are shown below.

   22 25 29 23 31 29 28 22 23 27

   a. Yousef will estimate the mean fuel efficiency of all cars by calculating the mean for his sample. Calculate the sample mean, and record your answer below. (Be sure to show your work.)

   b. In practice, you only take one sample to estimate a population characteristic. However, if Yousef were to take another random sample of 10 cars from the same population, would he likely get the same value for the sample mean?

   c. What if Yousef were to take *many* random samples of 10 cars? Would all of the sample means be the same?

   d. Using this example, explain what sampling variability means.

2. Think about the mean number of siblings (brothers and sisters) for all students at your school.

   a. What do you think is the approximate value of the mean number of siblings for the population of all students at your school?

   b. How could you find a better estimate of this population mean?

   c. Suppose that you have now selected a random sample of students from your school. You have asked all of the students in your sample how many siblings they have. How will you calculate the sample mean?

   d. If you had taken a different sample, would the sample mean have taken the same value?

   e. There are many different samples of students that you could have selected. These samples produce many different possible sample means. What is the phrase used for this concept?

   f. Does the phrase you gave in part (e) apply only to sample means?

Lesson 18 – Sampling Variability and the Effect of Sample Size

Essential Questions:

Example 1: Sampling Variability

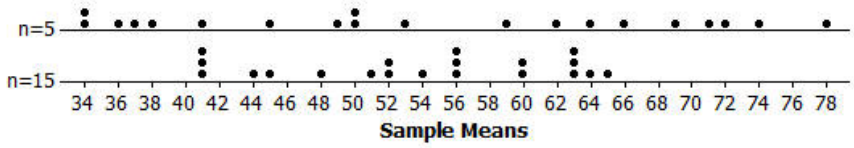

The previous lesson investigated the statistical question, "What is the typical time spent at the gym?" by selecting random samples from the population of 800 gym members. Two different dot plots of sample means calculated from random samples from the population are displayed below. The first dot plot represents the means of 20 samples with each sample having 5 data points. The second dot plot represents the means of 20 samples with each sample having 15 data points.

Based on the first dot plot, Jill answered the statistical question by indicating the mean time people spent at the gym was between 34 and 78 minutes. She decided that a time approximately in the middle of that interval would be her estimate of the mean time the 800 people spent at the gym. She estimated 52 minutes. Scott answered the question using the second dot plot. He indicated that the mean time people spent at the gym was between 41 and 65 minutes. He also selected a time of 52 minutes to answer the question.

Describe the differences in the two dot plots.	
Which dot plot do you feel more confident in using to answer the statistical question? Explain your answer.	
In general, do you want sampling variability to be large or small? Explain.	

Exercises 1–3

In the previous lesson, you saw a population of 800 times spent at the gym. You will now select a random sample of size 15 from that population. You will then calculate the sample mean.

1. Start by selecting a three-digit number from the table of random digits. Place the random digit table in front of you. Without looking at the page, place the eraser end of your pencil somewhere on the table of random digits. Start using the table of random digits at the digit closest to your eraser. This digit and the following two specify which observation from the population will be the first observation in your sample. Write the value of this observation in the space below. (Discard any three-digit number that is 800 or larger, and use the next three digits from the random digit table.)	
2. Continue moving to the right in the table of random digits from the point that you reached in Exercise 1. Each three-digit number specifies a value to be selected from the population. Continue in this way until you have selected 14 more values from the population. This will make 15 values altogether. Write the values of all 15 observations in the space below.	
3. Calculate the mean of your 15 sample values. Write the value of your sample mean below. Round your answer to the nearest tenth. (Be sure to show your work.)	

Exercises 4–6

You will now use the sample means from Exercise 3 for the entire class to make a dot plot.

4. Write the sample means for everyone in the class in the space below.	

5. Use all the sample means to make a dot plot using the axis given below. (Remember, if you have repeated values or values close to each other, stack the dots one above the other.)	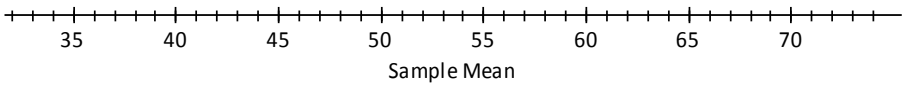
6. In the previous lesson, you drew a dot plot of sample means for samples of size 5. How does the dot plot above (of sample means for samples of size 15) compare to the dot plot of sample means for samples of size 5? For which sample size (5 or 15) does the sample mean have the greater sampling variability?	
This exercise illustrates the notion that the greater the sample size…	

Exercises 7–8

7. Remember that in practice you only take one sample. Suppose that a statistician plans to take a random sample of size 15 from the population of times spent at the gym and will use the sample mean as an estimate of the population mean. Based on the dot plot of sample means that your class collected from the population, approximately how far can the statistician expect the sample mean to be from the population mean? (The actual population mean is 53.9 minutes.)	
8. How would your answer in Exercise 7 compare to the equivalent mean of the distances for a sample of size 5?	

Exercises 9–11

Suppose everyone in your class selected a random sample of size 25 from the population of times spent at the gym.

9. What do you think the dot plot of the class's sample means would look like? Make a sketch using the axis.	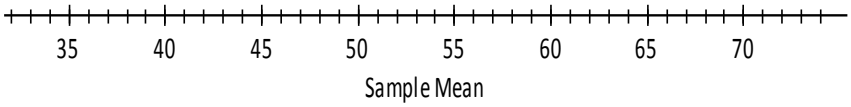
10. Suppose that a statistician plans to estimate the population mean using a sample of size 25. According to your sketch, approximately how far can the statistician expect the sample mean to be from the population mean?	
11. Suppose you have a choice of using a sample of size 5, 15, or 25. Which of the three makes the sampling variability of the sample mean the smallest? Why would you choose the sample size that makes the sampling variability of the sample mean as small as possible?	

Summary

Lesson 18 - Independent Practice

1. The owner of a new coffee shop is keeping track of how much each customer spends (in dollars). One hundred of these amounts are shown in the table below. These amounts will form the *population* for this question.

	0	**1**	**2**	**3**	**4**	**5**	**6**	**7**	**8**	**9**
0	6.18	4.67	4.01	4.06	3.28	4.47	4.86	4.91	3.96	6.18
1	4.98	5.42	5.65	2.97	2.92	7.09	2.78	4.20	5.02	4.98
2	3.12	1.89	4.19	5.12	4.38	5.34	4.22	4.27	5.25	3.12
3	3.90	4.47	4.07	4.80	6.28	5.79	6.07	7.64	6.33	3.90
4	5.55	4.99	3.77	3.63	5.21	3.85	7.43	4.72	6.53	5.55
5	4.55	5.38	5.83	4.10	4.42	5.63	5.57	5.32	5.32	4.55
6	4.56	7.67	6.39	4.05	4.51	5.16	5.29	6.34	3.68	4.56
7	5.86	4.75	4.94	3.92	4.84	4.95	4.50	4.56	7.05	5.86
8	5.00	5.47	5.00	5.70	5.71	6.19	4.41	4.29	4.34	5.00
9	5.12	5.58	6.16	6.39	5.93	3.72	5.92	4.82	6.19	5.12

a. Place the table of random digits in front of you. Select a starting point without looking at the page. Then, taking two digits at a time, select a random sample of size 10 from the population above. Write the 10 values in the space below. (For example, suppose you start at the third digit of row four of the random digit table. Taking two digits gives you 19. In the population above, go to the row labeled 1, and move across to the column labeled 9. This observation is 4.98, and that will be the first observation in your sample. Then, continue in the random digit table from the point you reached.)

   Calculate the mean for your sample, showing your work. Round your answer to the nearest thousandth.

b. Using the same approach as in part (a), select a random sample of size 20 from the population.

   Calculate the mean for your sample of size 20. Round your answer to the nearest thousandth.

c. Which of your sample means is likely to be the better estimate of the population mean? Explain your answer in terms of sampling variability.

2. Two dot plots are shown below. One of the dot plots shows the values of some sample means from random samples of size 10 from the population given in Problem 1. The other dot plot shows the values of some sample means from random samples of size 20 from the population given in Problem 1.

Dot Plot A

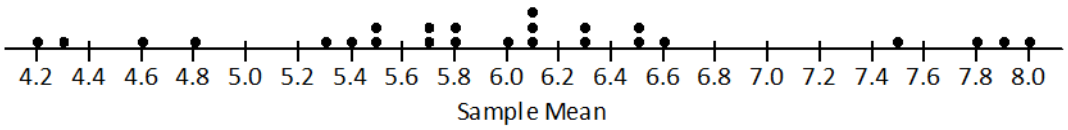

Dot Plot B

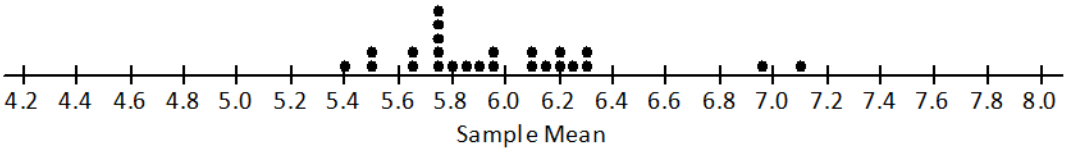

Which dot plot is for sample means from samples of size 10, and which dot plot is for sample means from samples of size 20? Explain your reasoning.

The sample means from samples of size 10 are shown in Dot Plot _____.

The sample means from samples of size 20 are shown in Dot Plot _____.

3. You are going to use a random sample to estimate the mean travel time for getting to school for all the students in your grade. You will select a random sample of students from your grade. Explain why you would like the sampling variability of the sample mean to be *small*.

Lesson 19 – Understanding Variability When Estimating a Population Proportion

Essential Questions:

In a previous lesson, you selected several random samples from a population. You recorded values of a numerical variable. You then calculated the mean for each sample, saw that there was variability in the sample means, and created a distribution of sample means to better see the sampling variability. You then considered larger samples and saw that the variability in the distribution decreased when the sample size increases. In this lesson, you will use a similar process to investigate variability in sample proportions.

Example 1: Sample Proportion

Your teacher will give your group a bag that contains colored cubes, some of which are red. With your classmates, you are going to build a distribution of sample proportions.

a. Each person in your group should randomly select a sample of 10 cubes from the bag. Record the data for your sample in the table below.

Cube	Outcome (Color)
1	
2	
3	
4	
5	
6	
7	
8	
9	
10	

b. What is the proportion of red cubes in your sample of 10?

This value is called the…

The sample proportion is found by…

c. Write your sample proportion on a post-it note, and place it on the number line that your teacher has drawn on the board. Place your note above the value on the number line that corresponds to your sample proportion.	
The graph of all the students' sample proportions is called a…	
d. Describe the shape of the distribution.	
e. Describe the variability in the sample proportions.	
f. What do you think is the population proportion?	
g. How confident are you of your estimate?	

Example 2: Sampling Variability

What do you think would happen to the sampling distribution if everyone in class took a random sample of 30 cubes from the bag? To help answer this question, you will repeat the random sampling you did in Exercise 1, except now you will draw a random sample of 30 cubes instead of 10.

a. Take a random sample of 30 cubes from the bag. Carefully record the outcome of each draw.

Cube	Outcome (Color)	Cube	Outcome (Color)
1		16	
2		17	
3		18	
4		19	
5		20	
6		21	
7		22	
8		23	
9		24	
10		25	
11		26	
12		27	
13		28	
14		29	
15		30	

b. What is the proportion of red cubes in your sample of 30?

c. Write your sample proportion on a post-it note, and place the note on the number line that your teacher has drawn on the board. Place your note above the value on the number line that corresponds to your sample proportion.

d. Describe the shape of the distribution.

Exercises 1–5

1. Describe the variability in the sample proportions.	
2. Based on the distribution, answer the following: a. What do you think is the population proportion?	
b. How confident are you of your estimate?	
c. If you were taking a random sample of 30 cubes and determined the proportion that was red, do you think your sample proportion will be within 0.05 of the population proportion? Explain.	
3. Compare the sampling distribution based on samples of size 10 to the sampling distribution based on samples of size 30.	
4. As the sample size increased from 10 to 30, describe what happened to the sampling variability of the sample proportions.	
5. What do you think would happen to the sampling variability of the sample proportions if the sample size for each sample was 50 instead of 30? Explain.	

Summary

Lesson 19 - Independent Practice

1. A class of seventh graders wanted to find the proportion of M&M's that are red. Each seventh grader took a random sample of 20 M&M's from a very large container of M&M's. Following is the proportion of red M&M's each student found.

0.15	0	0.1	0.1	0.05	0.1	0.2	0.05	0.1
0.1	0.15	0.2	0	0.1	0.15	0.15	0.1	0.2
0.3	0.1	0.1	0.2	0.1	0.15	0.1	0.05	0.3

a. Construct a dot plot of the sample proportions.

b. Describe the shape of the distribution.

c. Describe the variability of the distribution.

d. Suppose the seventh-grade students had taken random samples of size 50. Describe how the sampling distribution would change from the one you constructed in part (a).

2. A group of seventh graders wanted to estimate the proportion of middle school students who suffer from allergies. The members of one group of seventh graders each took a random sample of 10 middle school students, and the members of another group of seventh graders each took a random sample of 40 middle school students. Below are two sampling distributions of the sample proportions of middle school students who said that they suffer from allergies. Which dot plot is based on random samples of size 40? How can you tell?

Dot Plot A:

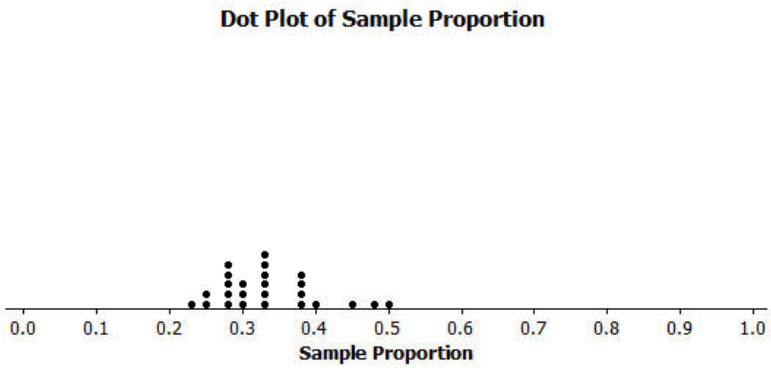

Dot Plot B:

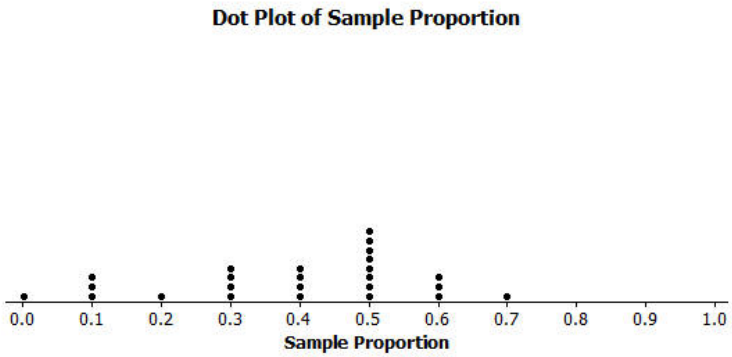

3. The nurse in your school district would like to study the proportion of middle school students who usually get at least eight hours of sleep on school nights. Suppose each student in your class plans on taking a random sample of 20 middle school students from your district, and each calculates a sample proportion of students who said that they usually get at least eight hours of sleep on school nights.

   a. Do you expect everyone in your class to get the same value for their sample proportion? Explain.

   b. Suppose each student in class increased the sample size from 20 to 40. Describe how you could reduce the sampling variability.

Lesson 20 – Estimating a Population Proportion

Essential Questions:

Example 1: Mean of Sample Proportions

A class of 30 seventh graders wanted to estimate the proportion of middle school students who were vegetarians. Each seventh grader took a random sample of 20 middle school students. Students were asked the question, "Are you a vegetarian?" One sample of 20 students had three students who said that they were vegetarians. For this sample, the sample proportion is $\frac{3}{20}$, or 0.15. Following are the proportions of vegetarians the seventh graders found in 30 samples. Each sample was of size 20 students. The proportions are rounded to the nearest hundredth.

0.15	0.10	0.15	0.00	0.10	0.15	0.10	0.10	0.05	0.20
0.25	0.15	0.25	0.25	0.30	0.20	0.10	0.20	0.05	0.10
0.10	0.30	0.15	0.05	0.25	0.15	0.20	0.10	0.20	0.15

How many samples are needed to calculate the sample proportion?	
How is the distribution of the sample proportions formed?	
What is the population proportion?	

Exercises 1–9

1. The first student reported a sample proportion of 0.15. Interpret this value in terms of the summary of the problem in the example.	
2. Another student reported a sample proportion of 0. Did this student do something wrong when selecting the sample of middle school students?	
3. Assume you were part of this seventh-grade class and you got a sample proportion of 0.20 from a random sample of middle school students. Based on this sample proportion, what is your estimate for the proportion of all middle school students who are vegetarians?	
4. Construct a dot plot of the 30 sample proportions.	
5. Describe the shape of the distribution.	

6. Using the 30 class results listed above, what is your estimate for the proportion of all middle school students who are vegetarians? Explain how you made this estimate.	
7. Calculate the mean of the 30 sample proportions. How close is this value to the estimate you made in Exercise 6?	
8. The proportion of all middle school students who are vegetarians is 0.15. This is the actual proportion for the entire population of middle school students used to select the samples. How the mean of the 30 sample proportions compares with the actual population proportion depends on the students' samples.	
9. Do the sample proportions in the dot plot tend to cluster around the value of the population proportion? Are any of the sample proportions far away from 0.15? List the proportions that are far away from 0.15.	

Example 2: Estimating Population Proportion

Two hundred middle school students at Roosevelt Middle School responded to several survey questions. A printed copy of the responses the students gave to various questions will be provided by your teacher.

The data are organized in columns and are summarized by the following table:

Column Heading	**Description**
ID	Numbers from 1 to 200
Travel to School	Method used to get to school: Walk, car, rail, bus, bike, skateboard, boat, other
Favorite Season	Summer, fall, winter, spring
Allergies	Yes or no
Favorite School Subject	Art, English, languages, social studies, history, geography, music, science, computers, math, PE, other
Favorite Music	Classical, country, heavy metal, jazz, pop, punk rock, rap, reggae, R&B, rock and roll, techno, gospel, other
What superpower would you like?	Invisibility, super strength, telepathy, fly, freeze time

The last column in the data file is based on the question: Which of the following superpowers would you most like to have? The choices were invisibility, super strength, telepathy, the ability to fly, or the ability to freeze time.

The class wants to determine the proportion of Roosevelt Middle School students who answered freeze time to the last question. You will use a sample of the Roosevelt Middle School population to estimate the proportion of the students who answered freeze time to the last question.

A random sample of 20 student responses is needed. You are provided the random number table you used in a previous lesson. A printed list of the 200 Roosevelt Middle School students is also provided. In small groups, complete the following exercise:

a. Select a random sample of 20 student responses from the data file. Explain how you selected the random sample.	

b. In the table below, list the 20 responses for your sample.

	Response
1	
2	
3	
4	
5	
6	
7	
8	
9	
10	
11	
12	
13	
14	
15	
16	
17	
18	
19	
20	

c. Estimate the population proportion of students who responded “freeze time” by calculating the sample proportion of the 20 sampled students who responded “freeze time” to the question.

d. Combine your sample proportion with other students’ sample proportions, and create a dot plot of the distribution of the sample proportions of students who responded “freeze time” to the question.

e. By looking at the dot plot, what is the value of the proportion of the 200 Roosevelt Middle School students who responded "freeze time" to the question?	
f. Usually you will estimate the proportion of Roosevelt Middle School students using just a single sample proportion. How different was your sample proportion from your estimate based on the dot plot of many samples?	
g. Circle your sample proportion on the dot plot. How does your sample proportion compare with the mean of all the sample proportions?	
h. Calculate the mean of all of the sample proportions. Locate the mean of the sample proportions in your dot plot; mark this position with an X. How does the mean of the sample proportions compare with your sample proportion?	

Summary

Lesson 20 - Independent Practice

1. A class of 30 seventh graders wanted to estimate the proportion of middle school students who played a musical instrument. Each seventh grader took a random sample of 25 middle school students and asked each student whether or not they played a musical instrument. Following are the sample proportions the seventh graders found in 30 samples.

0.80	0.64	0.72	0.60	0.60	0.72	0.76	0.68	0.72	0.68
0.72	0.68	0.68	0.76	0.84	0.60	0.80	0.72	0.76	0.80
0.76	0.60	0.80	0.84	0.68	0.68	0.70	0.68	0.64	0.72

a. The first student reported a sample proportion of 0.80. What does this value mean in terms of this scenario?

b. Construct a dot plot of the 30 sample proportions.

c. Describe the shape of the distribution.

d. Describe the variability of the distribution.

e. Using the 30 class sample proportions listed above, what is your estimate for the proportion of all middle school students who played a musical instrument?

2. Select another variable or column from the data file that is of interest. Take a random sample of 30 students from the list, and record the response to your variable of interest of each of the 30 students.
   a. Based on your random sample, what is your estimate for the proportion of all middle school students?

   b. If you selected a second random sample of 30, would you get the same sample proportion for the second random sample that you got for the first random sample? Explain why or why not.

Lesson 21 – Why Worry About Sampling Variability?

Essential Questions:

There are three bags, Bag A, Bag B, and Bag C, with 100 numbers in each bag. You and your classmates will investigate the population mean (the mean of all 100 numbers) in each bag. Each set of numbers has the same range. However, the population means of each set may or may not be the same. We will see who can uncover the mystery of the bags!

Exercises 1-13

1. To begin your investigation, start by selecting a random sample of ten numbers from Bag A. Remember to mix the numbers in the bag first. Then, select one number from the bag. Do not put it back into the bag. Write the number in the chart below. Continue selecting one number at a time until you have selected ten numbers. Mix up the numbers in the bag between each selection.

Selection	1	2	3	4	5	6	7	8	9	10
Bag A										

a. Create a dot plot of your sample of ten numbers. Use a dot to represent each number in the sample.	
b. Do you think the mean of all the numbers in Bag A might be 10? Why or why not?	

c. Based on the dot plot, what would you estimate the mean of the numbers in Bag A to be? How did you make your estimate?	
d. Do you think your sample mean will be close to the population mean? Why or why not?	
e. Is your sample mean the same as your neighbors' sample means? Why or why not?	
2. Repeat the process by selecting a random sample of ten numbers from Bag B.	

Selection	1	2	3	4	5	6	7	8	9	10
Bag B										

a. Create a dot plot of your sample of ten numbers. Use a dot to represent each of the numbers in the sample.	
b. Based on your dot plot, do you think the mean of the numbers in Bag B is the same or different from the mean of the numbers in Bag A? Explain your thinking.	

3. Repeat the process once more by selecting a random sample of ten numbers from Bag C.

Selection	1	2	3	4	5	6	7	8	9	10
Bag C										

a. Create a dot plot of your sample of ten numbers. Use a dot to represent each of the numbers in the sample.

b. Based on your dot plot, do you think the mean of the numbers in Bag C is the same or different from the mean of the numbers in Bag A? Explain your thinking.

4. Are your dot plots of the three bags the same as the dot plots of other students in your class? Why or why not?

5. Calculate the mean of the numbers for each of the samples from Bag A, Bag B, and Bag C.

	Mean of the sample of numbers
Bag A	
Bag B	
Bag C	

a. Are the sample means you calculated the same as the sample means of other members of your class? Why or why not?	
b. How do your sample means for Bag A and for Bag B compare?	
c. Calculate the difference of sample mean for Bag A minus sample mean for Bag B ($\text{Mean}_{\text{A}} - \text{Mean}_{\text{B}}$). Based on this difference, can you be sure which bag has the larger population mean? Why or why not?	

Exercises 6-10

6. Based on the class dot plots of the sample means, do you think the mean of the numbers in Bag A and the mean of the numbers in Bag B are different? Do you think the mean of the numbers in Bag A and the mean of the numbers in Bag C are different? Explain your answers.	
7. Based on the difference between the sample mean of Bag A and the sample mean of Bag B ($\text{Mean}_{\text{A}} - \text{Mean}_{\text{B}}$) that you calculated in Exercise 5, do you think that the two populations (Bags A and B) have different means, or do you think that the two population means might be the same?	
8. Based on this difference, can you be sure which bag has the larger population mean? Why or why not?	
9. Is your difference in sample means the same as your neighbors' differences? Why or why not?	
10. Plot your difference of the means ($\text{Mean}_{\text{A}} - \text{Mean}_{\text{B}}$) on a class dot plot. Describe the distribution of differences plotted on the graph. Remember to discuss center and spread.	

Exercises 11-13

11. Why are the differences in the sample means of Bag A and Bag B not always 0?	
12. Does the class dot plot contain differences that were relatively far away from 0? If yes, why do you think this happened?	
13. Suppose you will take a sample from a new bag. How big would the difference in the sample mean for Bag A and the sample mean for the new bag ($\text{Mean}_{\text{A}} - \text{Mean}_{\text{new}}$) have to be before you would be convinced that the population mean for the new bag is different from the population mean of Bag A? Use the class dot plot of the differences in sample means for Bags A and B (which have equal population means) to help you answer this question.	

Exercises 14-16

14. Calculate the sample mean of Bag A minus the sample mean of Bag C ($\text{Mean}_\text{A} - \text{Mean}_\text{C}$).	
15. Plot your difference ($\text{Mean}_\text{A} - \text{Mean}_\text{C}$) on a class dot plot.	
16. How do the centers of the class dot plots for $\text{Mean}_\text{A} - \text{Mean}_\text{B}$ and $\text{Mean}_\text{A} - \text{Mean}_\text{C}$ compare?	

Exercise 17

17. Each bag has a population mean that is either 10.5 or 14.5. State what you think the population mean is for each bag. Explain your choice for each bag.	

Summary

Lesson 21 - Independent Practice

Below are three dot plots. Each dot plot represents the differences in sample means for random samples selected from two populations (Bag A and Bag B). For each distribution, the differences were found by subtracting the sample means of Bag B from the sample means of Bag A (sample mean A — sample mean B).

1.

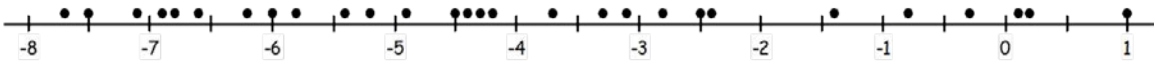

Does the graph below indicate that the population mean of Bag A is larger than the population mean of Bag B? Why or why not?

Sample Mean A — Sample Mean B

2. Use the graph above to estimate the difference in the population means (Mean A – Mean B).

3.

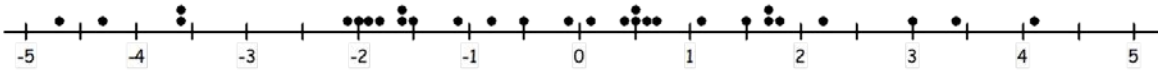

Does the graph below indicate that the population mean of Bag A is larger than the population mean of Bag B? Why or why not?

Sample Mean A — Sample Mean B

4.

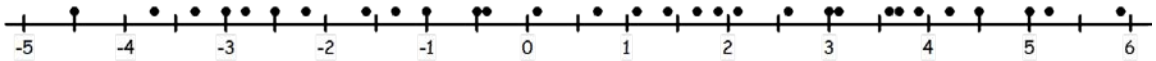

Does the graph below indicate that the population mean of Bag A is larger than the population mean of Bag B? Why or why not?

Sample Mean A — Sample Mean B

5. In the above graph, how many differences are greater than 0? How many differences are less than 0? What might this tell you?

6. In Problem 4, the population mean for Bag A is really larger than the population mean for Bag B. Why is it possible to still get so many negative differences in the graph?

Lesson 22 – Using Sample Data to Compare the Means of Two or More Populations

Essential Questions:

Examples 1–3

Tamika's mathematics project is to see whether boys or girls are faster in solving a KenKen-type puzzle. She creates a puzzle and records the following times that it took to solve the puzzle (in seconds) for a random sample of 10 boys from her school and a random sample of 11 girls from her school:

													Mean	MAD
Boys	39	38	27	36	40	27	43	36	34	33			35.3	4.04
Girls	41	41	33	42	47	38	41	36	36	32	46		39.4	3.96

1. On the same scale, draw dot plots for the boys' data and for the girls' data. Comment on the amount of overlap between the two dot plots. How are the dot plots the same, and how are they different?	
2. Compare the variability in the two data sets using the MAD (mean absolute deviation). Is the variability in each sample about the same? Interpret the MAD in the context of the problem.	

3. In the previous lesson, you learned that a difference between two sample means is considered to be meaningful if the difference is more than what you would expect to see just based on sampling variability. The difference in the sample means of the boys' times and the girls' times is 4.1 seconds (39.4 seconds – 35.3 seconds). This difference is approximately 1 MAD.

a. If 4 sec. is used to approximate the values of 1 MAD for both boys and for girls, what is the interval of times that are within 1 MAD of the sample mean for boys?	
b. Of the 10 sample means for boys, how many of them are within that interval?	
c. Of the 11 sample means for girls, how many of them are within the interval you calculated in part (a)?	
d. Based on the dot plots, do you think that the difference between the two sample means is a meaningful difference? That is, are you convinced that the mean time for all girls at the school (not just this sample of girls) is different from the mean time for all boys at the school? Explain your choice based on the dot plots.	

Examples 4–7

How good are you at estimating a minute? Work in pairs. Flip a coin to determine which person in the pair will go first. One of you puts your head down and raises your hand. When your partner says "start," keep your head down and your hand raised. When you think a minute is up, put your hand down. Your partner will record how much time has passed. Note that the room needs to be quiet. Switch roles except this time you talk with your partner during the period when the person with his head down is indicating when he thinks a minute is up. Note that the room will not be quiet.

Group	Estimate for a minute													
Quiet														
Talking														

Use your class data to complete the following.

4. Calculate the mean minute time for each group. Then, find the difference between the "quiet" mean and the "talking" mean.	
5. On the same scale, draw dot plots of the two data distributions, and discuss the similarities and differences in the two distributions.	
6. Calculate the mean absolute deviation (MAD) for each data set. Based on the MADs, compare the variability in each sample. Is the variability about the same? Interpret the MADs	

in the context of the problem.	
7. Based on your calculations, is the difference in mean time estimates meaningful? Part of your reasoning should involve the number of MADs that separate the two sample means. Note that if the MADs differ, use the larger one in determining how many MADs separate the two means.	

Summary

Lesson 22 - Independent Practice

1. A school is trying to decide which reading program to purchase.
   a. How many MADs separate the mean reading comprehension score for a standard program ($\text{mean} = 67.8$, $\text{MAD} = 4.6$, $n = 24$) and an activity-based program ($\text{mean} = 70.3$, $\text{MAD} = 4.5$, $n = 27$)?

   b. What recommendation would you make based on this result?

2. Does a football filled with helium go farther than one filled with air? Two identical footballs were used: one filled with helium and one filled with air to the same pressure. Matt was chosen from your team to do the kicking. You did not tell Matt which ball he was kicking. The data (yards) follow.

Air	25	23	28	29	27	32	24	26	22	27	31	24	33	26	24	28	30
Helium	24	19	25	25	22	24	28	31	22	26	24	23	22	21	21	23	25

	Mean	MAD
Air		
Helium		

a. Calculate the difference between the sample mean distance for the football filled with air and for the one filled with helium.

b. On the same scale, draw dot plots of the two distributions, and discuss the variability in each distribution.

c. Calculate the MAD for each distribution. Based on the MADs, compare the variability in each distribution. Is the variability about the same? Interpret the MADs in the context of the problem.

d. Based on your calculations, is the difference in mean distance meaningful? Part of your reasoning should involve the number of MADs that separate the sample means. Note that if the MADs differ, use the larger one in determining how many MADs separate the two means.

3. Suppose that your classmates were debating about whether going to college is really worth it. Based on the following data of annual salaries (rounded to the nearest thousands of dollars) for college graduates and high school graduates with no college experience, does it appear that going to college is indeed worth the effort? The data are from people in their second year of employment.

College Grad	41	67	53	48	45	60	59	55	52	52	50	59	44	49	52
High School Grad	23	33	36	29	25	43	42	38	27	25	33	41	29	33	35

a. Calculate the difference between the sample mean salary for college graduates and for high school graduates.

b. On the same scale, draw dot plots of the two distributions, and discuss the variability in each distribution.

c. Calculate the MAD for each distribution. Based on the MADs, compare the variability in each distribution. Is the variability about the same? Interpret the MADs in the context of the problem.

d. Based on your calculations, is going to college worth the effort? Part of your reasoning should involve the number of MADs that separate the sample means.

Lesson 23 – Using Sample Data to Compare the Means of Two or More Populations

Essential Questions:

Example 1: Texting

With texting becoming so popular, Linda wanted to determine if middle school students memorize *real* words more or less easily than *fake* words. For example, real words are *food*, *car*, *study*, *swim*; whereas fake words are *stk*, *fonw*, *cqur*, *ttnsp*. She randomly selected 28 students from all middle school students in her district and gave half of them a list of 20 real words and the other half a list of 20 fake words.

a. How do you think Linda might have randomly selected 28 students from all middle school students in her district?	
b. Why do you think Linda selected the students for her study randomly? Explain.	
c. She gave the selected students one minute to memorize their lists after which they were to turn the lists over and, after two minutes, write down all the words that they could remember. Afterward, they calculated the number of correct words that they were able to write down. Do you think a penalty should be given for an incorrect word written down? Explain your reasoning.	

Exercises 1–4

Suppose the data (number of correct words recalled) she collected were as follows

For students given the real words list: $8, 11, 12, 8, 4, 7, 9, 12, 12, 9, 14, 11, 5, 10$.

For students given the fake words list: $3, 5, 4, 4, 4, 7, 11, 9, 7, 7, 1, 3, 3, 7$.

1. On the same scale, draw dot plots for the two data sets.

2. From looking at the dot plots, write a few sentences comparing the distribution of the number of correctly recalled real words with the distribution of number of correctly recalled fake words. In particular, comment on which type of word, if either, that students recall better. Explain.

3. Linda made the following calculations for the two data sets:

	Mean	MAD
Real words recalled	9.43	2.29
Fake words recalled	5.36	2.27

How many MADs separate the mean number of real words recalled and the mean number of fake words recalled for the students in the study?

4. In the last lesson, our work suggested that if the number of MADs that separate the two sample means is 2 or more, then it is reasonable to conclude that not only do the means differ in the samples, but that the means differ in the populations as well. If the number of MADs is less than 2, then you can conclude that the difference in the sample means might just be sampling variability and that there may not be a meaningful difference in the population means. Using these criteria, what can Linda conclude about the difference in population means based on the sample data that she collected? Be sure to express your conclusion in the context of this problem.	

Example 2

Ken, an eighth-grade student, was interested in doing a statistics study involving sixth-grade and eleventh-grade students in his school district. He conducted a survey on four numerical variables and two categorical variables (grade level and gender). His Excel population database for the 265 sixth graders and 175 eleventh graders in his district has the following description:

Column	Name	Description
1	ID	ID numbers are from 1 through 440 1–128 Sixth-grade females 129–265 Sixth-grade males 266–363 Eleventh-grade females 364–440 Eleventh-grade males
2	Texting	Number of minutes per day text (whole number)
3	ReacTime	Time in seconds to respond to a computer screen stimulus (two decimal places)
4	Homework	Total number of hours per week spent on doing homework (one decimal place)
5	Sleep	Number of hours per night sleep (one decimal place)

a. Ken decides to base his study on a random sample of 20 sixth graders and a random sample of 20 eleventh graders. The sixth graders have IDs 1-265, and the eleventh graders are numbered 266-440. Advise him on how to randomly sample 20 sixth graders and 20 eleventh graders from his data file.

Suppose that from a random number generator:

The random ID numbers for his 20 sixth graders:

231 15 19 206 86 183 233 253 142 36 195 139 75 210 56 40 66 114 127 9

The random ID numbers for his 20 eleventh graders:

391 319 343 426 307 360 289 328 390 350 279 283 302 287 269 332 414 267 428

b. For each set, find the homework hours data from the population database that corresponds to these randomly selected ID numbers.	
c. On the same scale, draw dot plots for the two sample data sets.	
d. From looking at the dot plots, list some observations comparing the number of hours per week that sixth graders spend on doing homework and the number of hours per week that eleventh graders spend on doing homework.	
e. Calculate the mean and MAD for each of the data sets. How many MADs separate the two sample means? (Use the larger MAD to make this calculation if the sample MADs are not the same.)	

	Mean (hr.)	MAD (hr.)
Sixth Grade		
Eleventh Grade		

f. Ken recalled Linda suggesting that if the number of MADs is greater than or equal to 2, then it would be reasonable to think that the population of all sixth-grade students in his district and the population of all eleventh-grade students in his district have different means. What should Ken conclude based on his homework study?	

Summary

Lesson 23 - Independent Practice

1. Based on Ken's population database, compare the amount of sleep that sixth-grade females get on average to the amount of sleep that eleventh-grade females get on average.

   Find the data for 15 sixth-grade females based on the following random ID numbers:
   65 1 67 101 106 87 85 95 120 4 64 74 102 31 128

   Find the data for 15 eleventh-grade females based on the following random ID numbers:
   348 313 297 351 294 343 275 354 311 328 274 305 288 267 301

2. On the same scale, draw dot plots for the two sample data sets.

3. Looking at the dot plots, list some observations comparing the number of hours per week that sixth graders spend on doing homework and the number of hours per week that eleventh graders spend on doing homework.

4. Calculate the mean and MAD for each of the data sets. How many MADs separate the two sample means? (Use the larger MAD to make this calculation if the sample MADs are not the same.)

	Mean (hr.)	MAD (hr.)
Sixth-grade females		
Eleventh-grade females		

5. Recall that if the number of MADs in the difference of two sample means is greater than or equal to 2, then it would be reasonable to think that the population means are different. Using this guideline, what can you say about the average number of hours of sleep per night for all sixth-grade females in the population compared to all eleventh-grade females in the population?